HARI VIDYA BHAWAN
CLASS – NURSERY AND K.G
SUBJECT – ACTIVITY WORKSHEET

Date:- 30-01-2021 / Day - Saturday

GENERAL INSTRUCTIONS:-

- **Do this activity with colourful Origami paper.**
- **Take your activity in your hand, then click a picture and send it in your class whatsapp group.**
- **This activity you will paste in your EVS copy.**

NOTE:-

Choose any one activity of your choice.

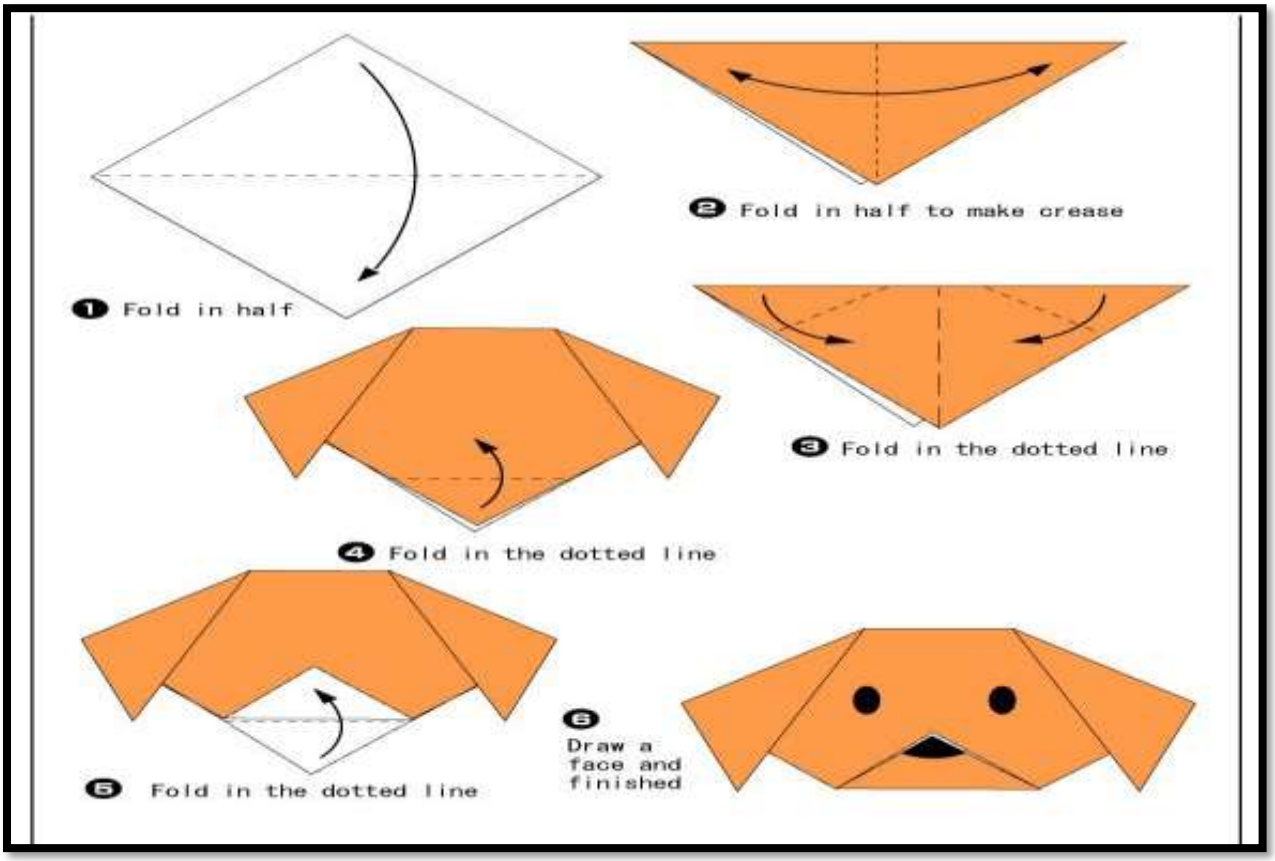

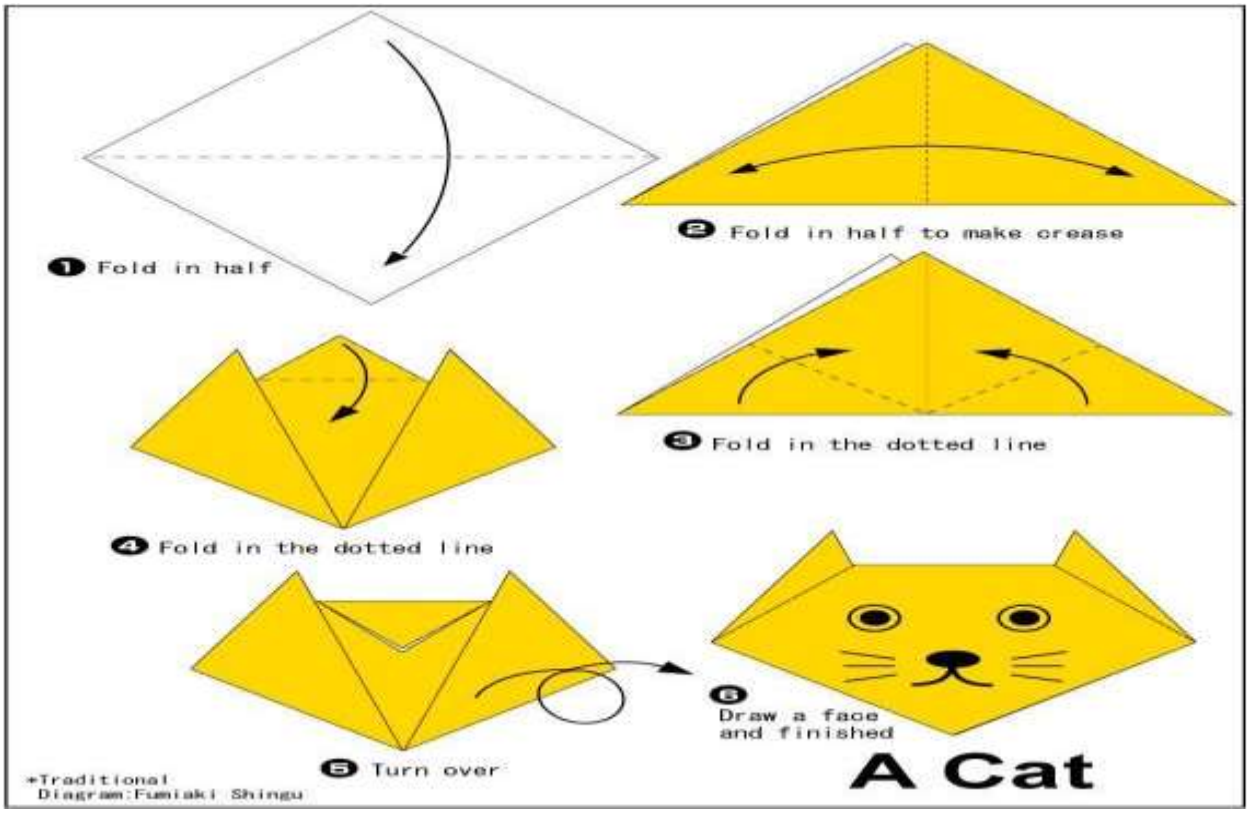
❶ Fold in half
❷ Fold in half to make crease
❸ Fold in the dotted line
❹ Fold in the dotted line
❺ Turn over
❻ Draw a face and finished
A Cat
*Traditional
Diagram:Fumiaki Shingu

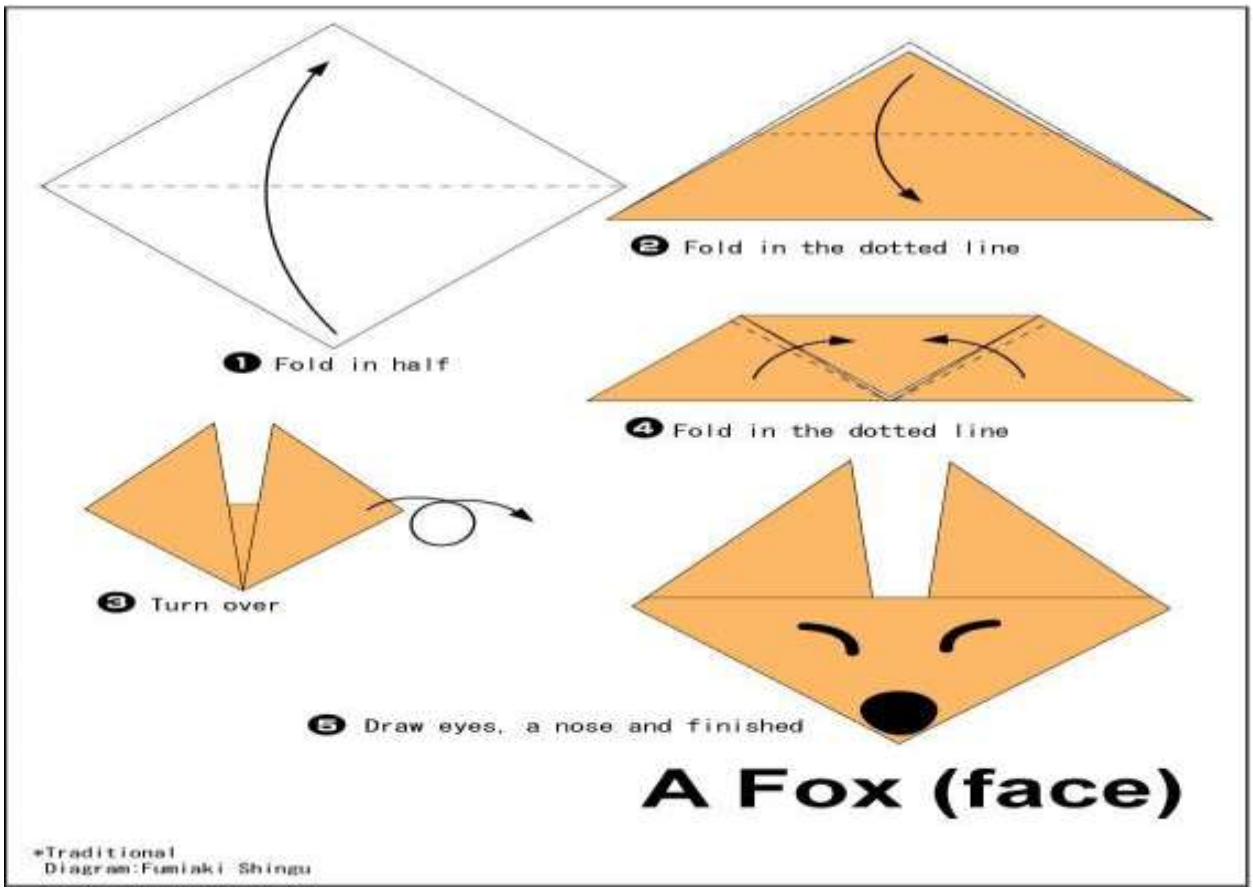
❶ Fold in half
❷ Fold in the dotted line
❸ Turn over
❹ Fold in the dotted line
❺ Draw eyes, a nose and finished
A Fox (face)
*Traditional
Diagram:Fumiaki Shingu

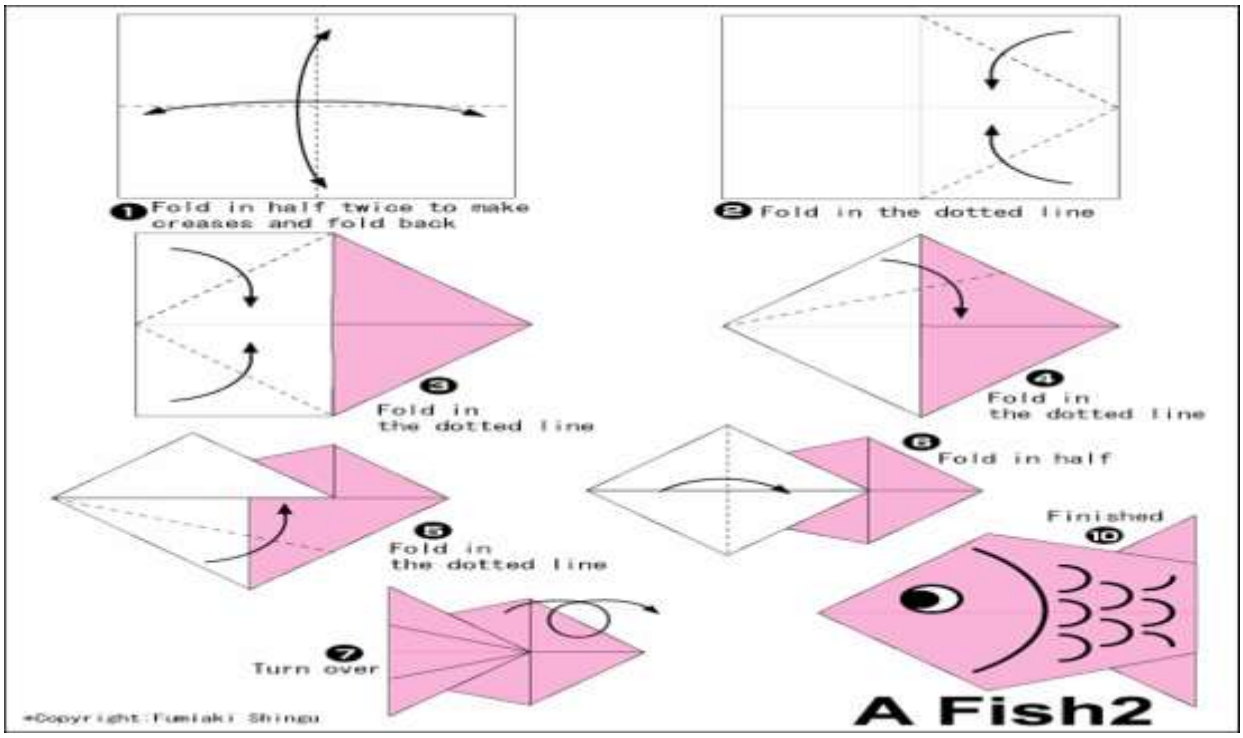

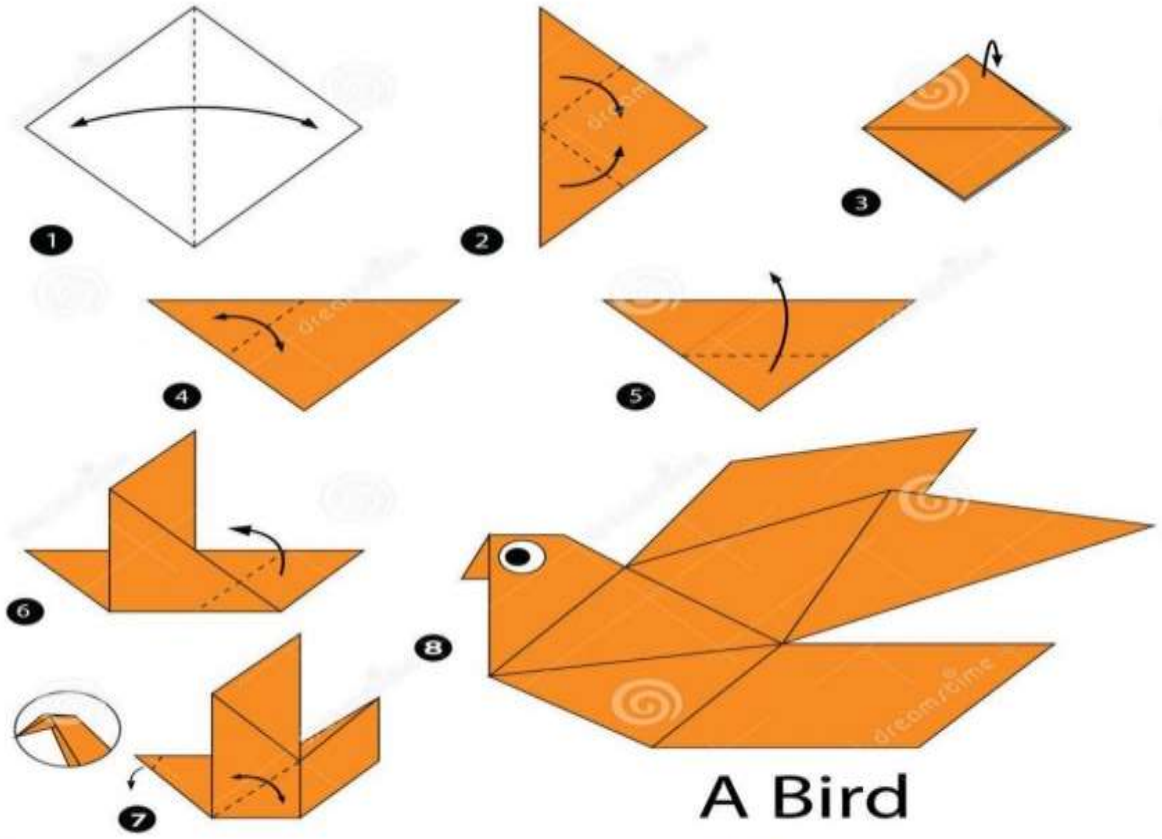

Download from
Dreamstime.com
This watermarked comp image is for previewing purposes only.
ID 70052895
Sorrasak Thammavongsa | Dreamstime.com

HARI VIDYA BHAWAN
CLASS – NURSERY AND K.G
SUBJECT – ACTIVITY WORKSHEET

Date:- 30-01-2021 / Day - Saturday

GENERAL INSTRUCTIONS:-

- **Do this activity with colourful Origami paper.**
- **Take your activity in your hand, then click a picture and send it in your class whatsapp group.**
- **This activity you will paste in your EVS copy.**

NOTE:-

Choose any one activity of your choice.

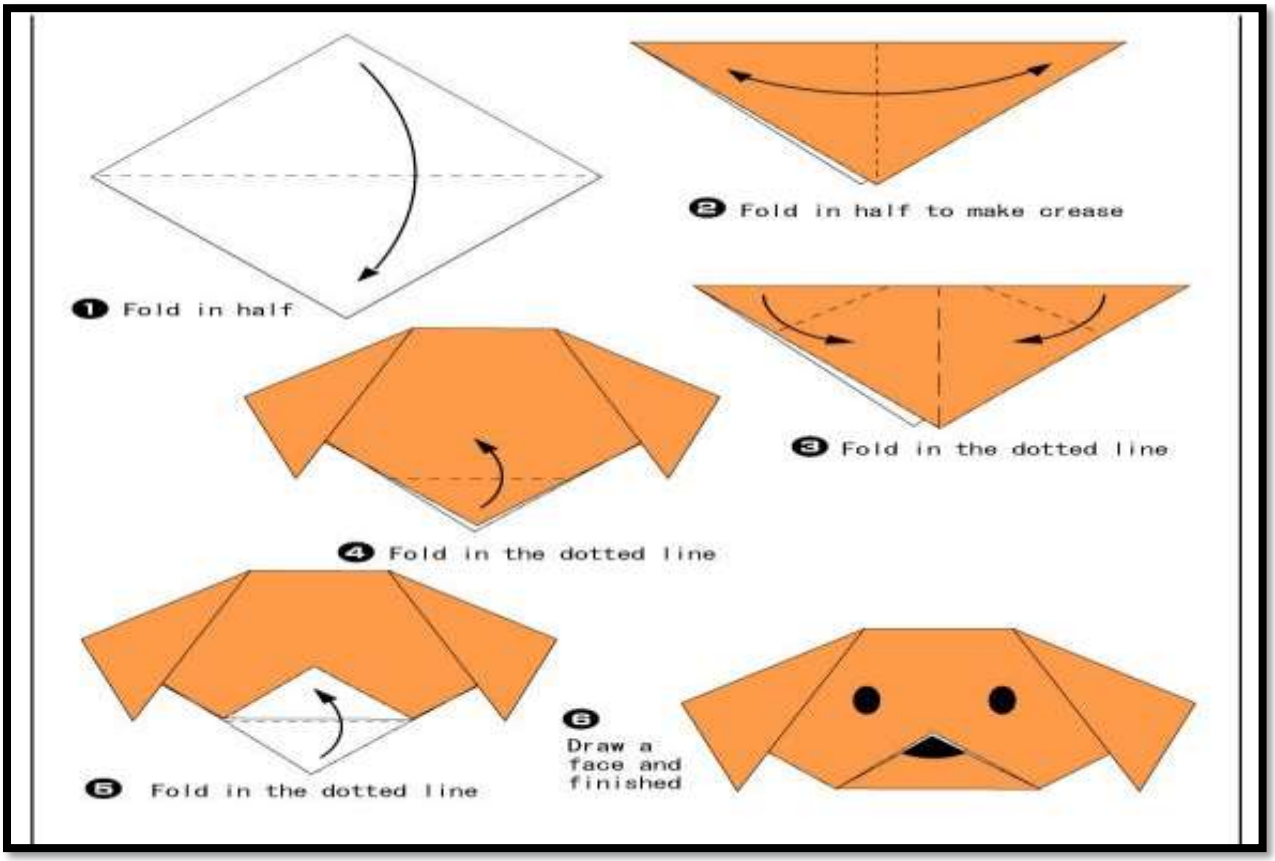

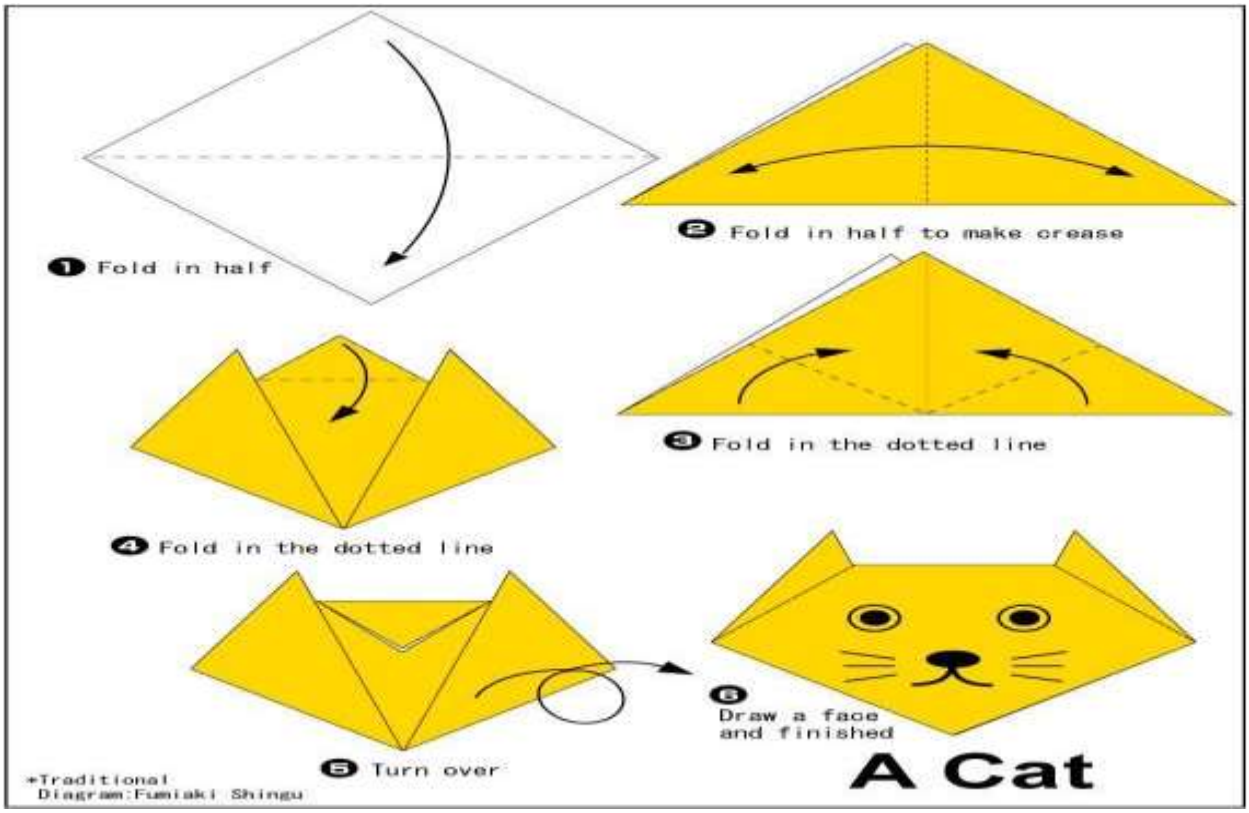
❶ Fold in half
❷ Fold in half to make crease
❸ Fold in the dotted line
❹ Fold in the dotted line
❺ Turn over
❻ Draw a face and finished
A Cat
*Traditional
Diagram:Fumiaki Shingu

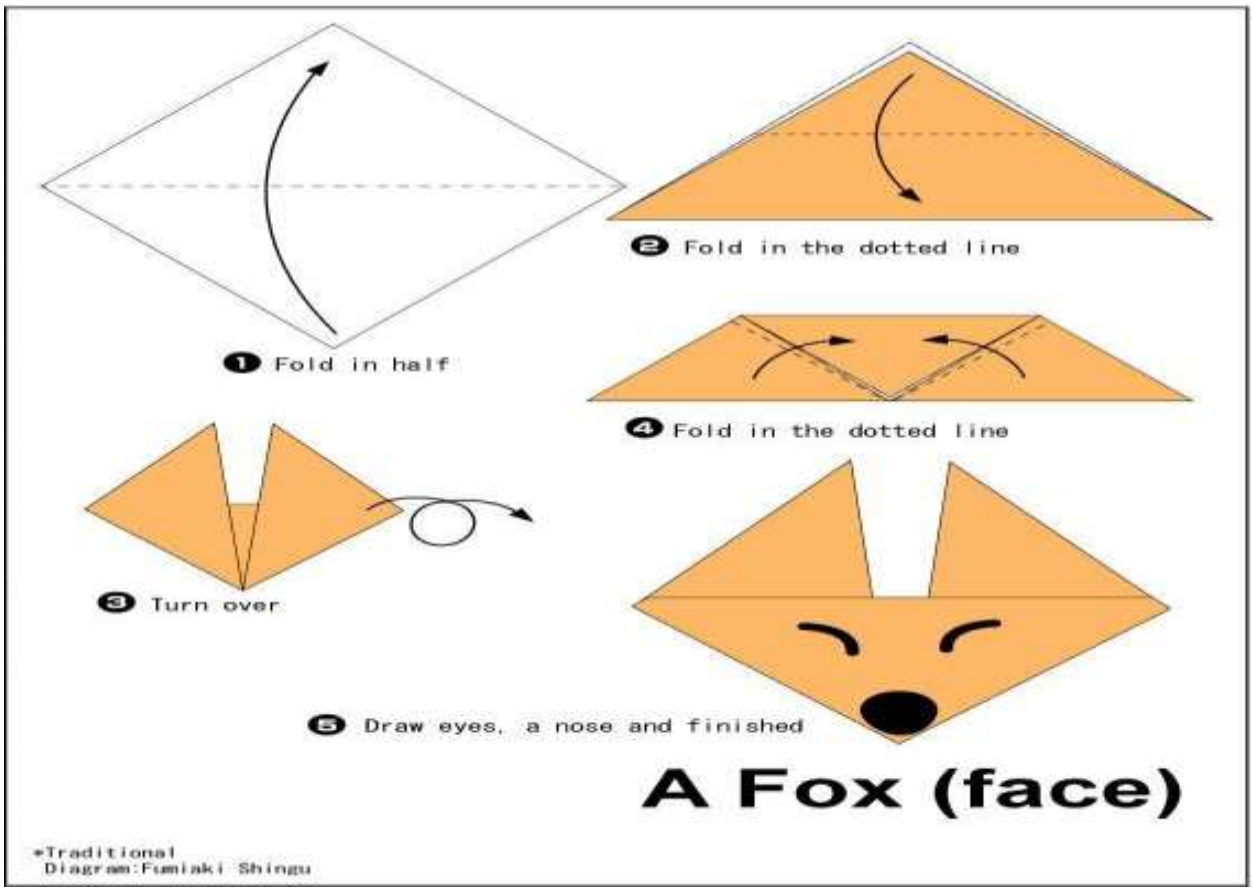
❶ Fold in half
❷ Fold in the dotted line
❸ Turn over
❹ Fold in the dotted line
❺ Draw eyes, a nose and finished
A Fox (face)
*Traditional
Diagram:Fumiaki Shingu

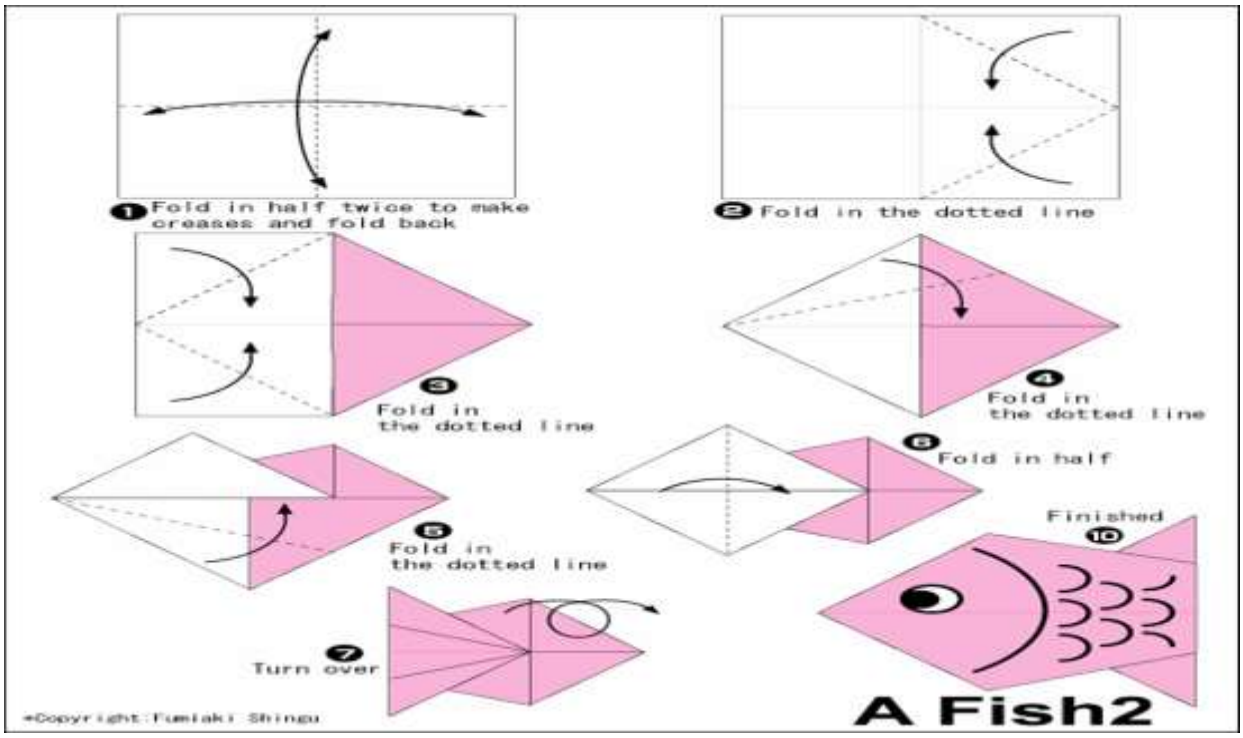

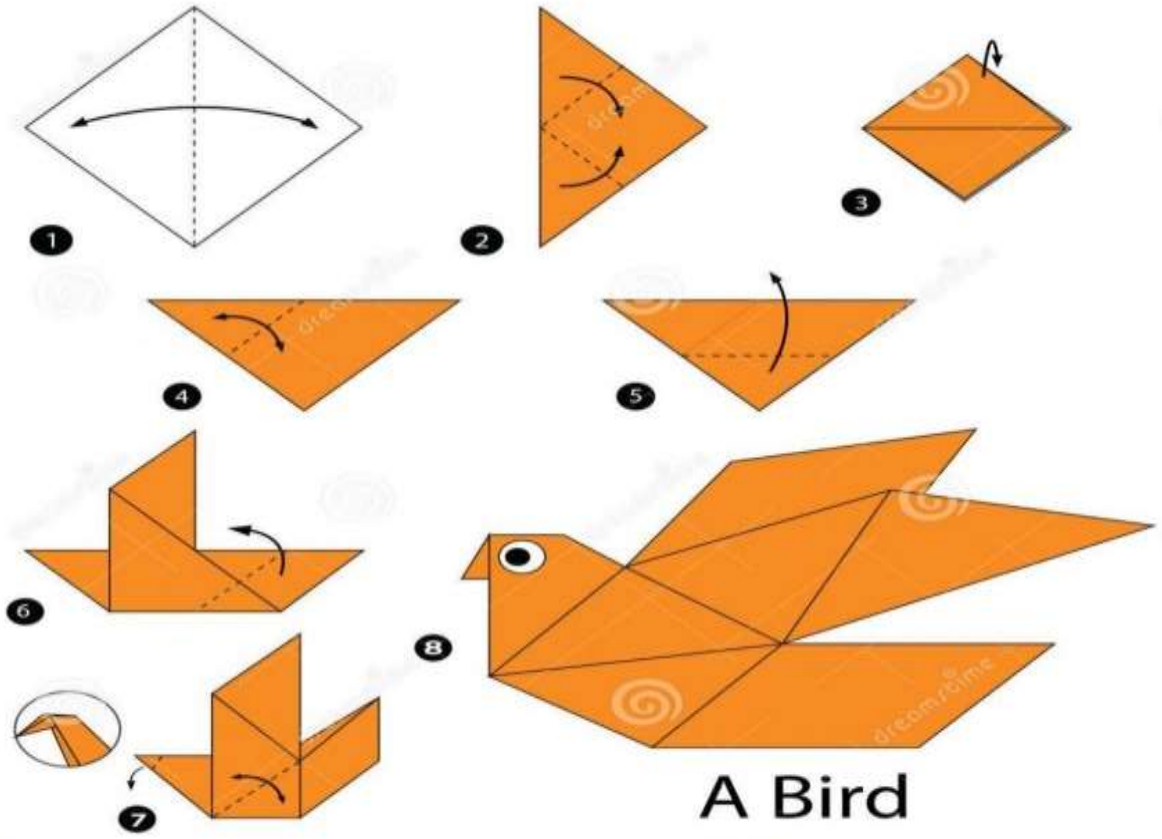

Download from
Dreamstime.com
This watermarked comp image is for previewing purposes only.
ID 70052895
Sorrasak Thammavongsa | Dreamstime.com

HARI VIDYA BHAWAN

CLASS :- 1

SUBJECT :- ENGLISH

REVISION WORKSHEET

Date :- 30.1.21 / Day :- Saturday

INSTRUCTIONS :- Do this work in your English notebook.

Q 1

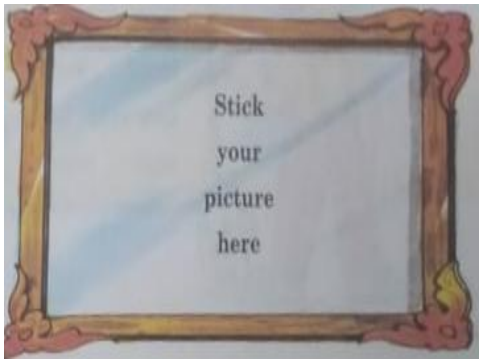

:- Write about yourself.

1. My name is _____.
2. I am ____ years old.
3. I study in _____ class.
4. I live in _____ .
5. I love to eat _____.
6. My favourite colour is _____ .
7. I like to watch _____ .
8. My best friend's name is _____ .

Q 2 :- Underline the adjectives in the sentences.

1. Diya is a nice girl.
2. My cat has short tail.
3. Rita is beautiful.
4. He is an honest boy.
5. A rabbit has long ears.

Q 3 :- Underline the verbs in the following sentences.

1. Priya is ill.
2. The day is hot.
3. We have people for dinner.
4. The king was kind.
5. The children will be happy.

Q 4 :- Fill in the blanks with has and have .

1. Monkey have long tails.
2. She has seven sons.
3. Elephant has four legs and a big trunk.
4. Ravi has a book in his hand.
5. Do you have a balloon ?
6. Riya has six crayons.
7. I have many friends.
8. We have a new English teacher.

HARI VIDYA BHAWAN

CLASS- II

SUBJECT – ENGLISH

REVISION TEST

DATE – 30- 1 – 2021

Note- DO THIS WORKSHEET IN YOUR COPY

Q-**1. Choose correct pronoun and fill in the blanks-**

They	**He**	**She**	**It**	**Them**	**Him**	**her**

a) **Mr. George is a policeman _____ catches thieves.**
b) **Ms Alex is a teacher _____ teaches in a school.**
c) **Boys and girls go to school _____ learn to read and write.**
d) **The animal is a wild animal _____ lives in a jungle.**
e) **Foxes are wild animals _____ lives in the jungle too.**
f) **Mr. Sharma is kind to children. The children love _____.**
g) **I have a piece of meat. I will give _____ to the dog.**
h) **My father loves me and I loves _____ too.**
i) **My mother is very nice. I love _____ a lot.**
j) **I have many books. I keep _____ in my bag.**

Q-2.

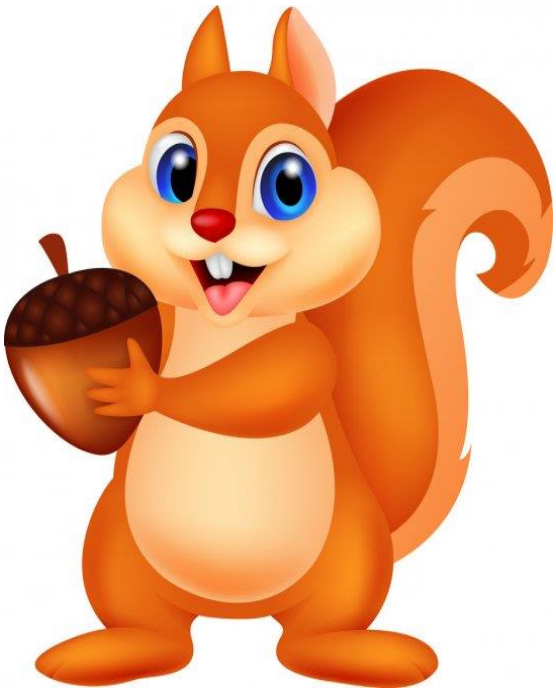

Complete the story with the types of words described.

Standing on a _____ (adjective) branch, a _____ (animal) was looking at the _____ (food) left on the table. The _____ (same animal) checked to make sure no one was watching and jumped to the ground. That is when

_____ (noun) appeared and started chasing the _____ (adjective)

_____ (same animal).

Without waiting the _____ (same animal) _____ (verb) the _____ (same noun).

Finally along the _____ (same animal) could eat the _____ (same food) in peace.

HARI VIDYA BHAWAN

CLASS- II

SUBJECT – MATHS

REVISION TEST

DATE – 30- 1 – 2021

Note- DO THIS WORKSHEET IN YOUR COPY

Q-1. Multiplications -

a) 2 4
× 6

b) 3 3
× 8

c) 7 2
- 7

d) 8 2
× 9

e) 2 9
× 6

f) 9 8
- 1

Q-2. Division –

a) 48 ÷ 2 = ____
b) 99 ÷ 3 = ____
c) 12 ÷ 6 = ____
d) 49 ÷ 7 = ____

Q-3. Adding two digit numbers-

a) ___ + 4 = 46
b) ___ + 8 = 29

c) 82 + ___ = 84

d) 29 + ___ = 29

e) 32 + 3 = ___

f) 40 + 6 = ___

Q-4.

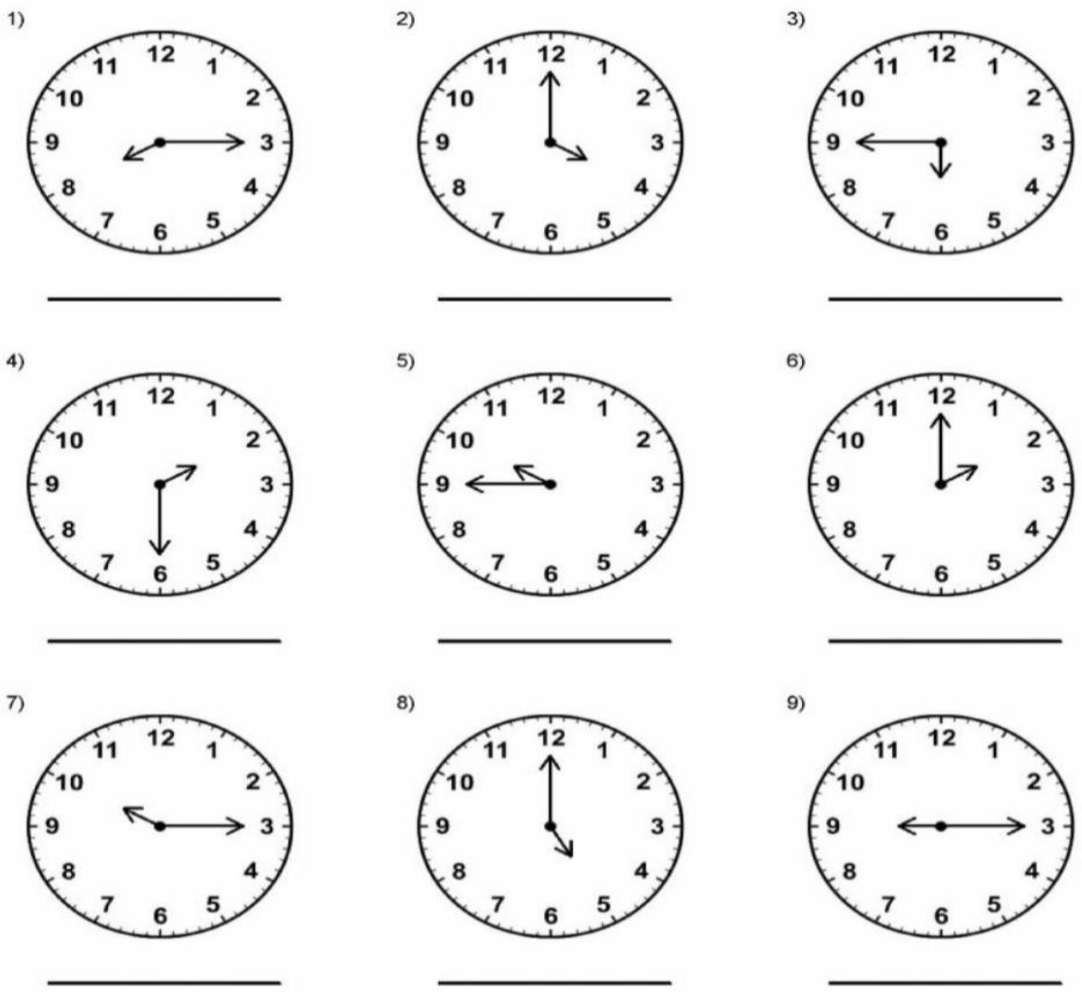

Draw and write the correct timing of watches-

HARI VIDYA BHAWAN

REVISION WORKSHEET

CLASS-3

SUBJECT-ENGLISH

DATE: 30/01/2021

Note: - Do this worksheet in your class notebook.

Q1) Write an application to your principal for sick leave.

To

The Principal,

Hari Vidya Bhawan School

K-II-600, Sangam-Vihar,

New-Delhi-110062

<u>Subject- Application for sick leave.</u>

Respected Sir/Ma'am,

I would like to inform you that I am a student of class-III.

I have been suffering from fever since yesterday. My doctor has advised me rest for two days. So, I cannot attend the school. Kindly grant me leave for two days.

I shall be very grateful to you.

Thanking you.

Your Obediently

Name: _____

Class- III

Read the comprehensions and answer the following questions.

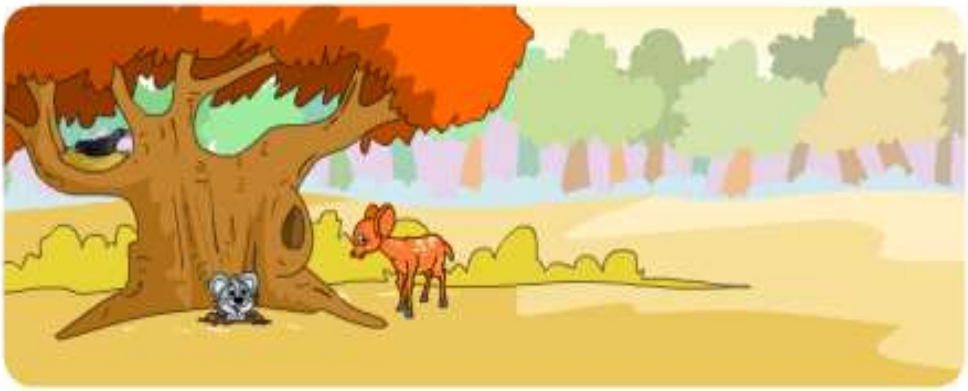

Deep in the woods lived three friends: a mouse, a crow and a deer. The mouse lived in a hole, in an old oak tree. The crow lived in a nest, in the tree. The deer lived under the tree. The three friends played together and had lots of fun. Yipee! Hurray!

Answer the questions given below.

Q. What animals were friends, in this story?

A. _ _ _

ANSWERS: -

1) a mouse, a crow and a deer

2) In an oak tree

3) The crow lived in a nest, in the tree.

4) The deer lived under the tree.

HARI VIDYA BHAWAN

TEST-PAPER

CLASS-3

SUBJECT-MATHS

DATE: 30/01/2021

Note: - Do this test-paper in your class notebook.

Addition & Subtraction II

65 + 23 =	94 + 12 =	58 + 29 =	33 + 40 =
69 − 17 =	84 − 55 =	47 − 11 =	75 − 39 =
16 + 54 =	23 + 29 =	68 + 43 =	33 + 15 =
52 − 24 =	90 − 45 =	39 − 14 =	77 − 28 =

2 Digit Multiplication Practice

12 x 24	23 x 13	20 x 11
45 x 27	73 x 45	52 x 42
41 x 36	85 x 72	19 x 13

HARI VIDYA BHAWAN

Subject – English

(Practice Worksheet)

Class - IV

Date : 30.01.2021

General Instruction:

- **Do this work in your English notebook.**
- **Be honest while doing this work.**

Q1. Rearrange the words below in the right order to make meaningful sentences.

a. on the walk don't right side
b. in your pocket money keep
c. slowly tortoise very moves the
d. in rain peacock the dances the

Q2. Select the appropriate word from the brackets after each sentence to fill in the blanks.

1. Radhika speaks _____ (loudly, hardly)
2. You must work _____ (seriously, already)
3. He looked _____ after changing his clothes. (pretty, better)
4. There are _____players in the field. (no, any)

Q3. Write a sick leave application to your class teacher.

Note :

- **Do this work in neat and clean handwriting.**

HARI VIDYA BHAWAN

MATHEMATICS (Test paper-2)
Class – 4th

Date: 30.01.2021
Marks: 20

Instructions:

- **You can do this test in any notebook.**
- **Be honest when you do your test.**

Q1. Write the table of 17 and 18.

Q2. Solve these.

(a) 345 ÷ 15
(b) 409 ÷ 39
(c) 4582 ÷ 42
(d) 3452 x 49
(e) 5093 x 83

Q3. Convert the following time in 24 hours.

(a) 4.45pm
(b) 6.15am
(c) 5.15am
(d) 12.10pm
(e) 3.20pm

Q4. Write the following numbers in expanded form.

(a) 34,573
(b) 2,40,609
(c) 45,679
(d) 5,60,003
(e) 8,09,321

HARI VIDYA BHAWAN

Subject – English

(Practice Worksheet)

Class - V

Date : 30.01.2021

General Instruction:

- **Do this work in your English notebook.**
- **Be honest while doing this work.**

Q1. Rearrange the words below in the right order to make meaningful sentences.

a. on the walk don't right side
b. in your pocket money keep
c. slowly tortoise very moves the
d. in rain peacock the dances the

Q2. Select the appropriate word from the brackets after each sentence to fill in the blanks.

1. Radhika speaks _____ (loudly, hardly)
2. You must work _____ (seriously, already)
3. He looked _____ after changing his clothes. (pretty, better)
4. There are _____players in the field. (no, any)

Q3. Write a sick leave application to your class teacher.

Note :

- **Do this work in neat and clean handwriting.**

HARI VIDYA BHAWAN

MATHEMATICS (Test paper-2)
Class – 5th

Date: 30.01.2021
Marks: 20

Instructions:

- **You can do this test in any notebook.**
- **Be honest when you do your test.**

Q1. Write the table of 18 and 19.

Q2. Write the following numbers in words.

(a) 5,46,739
(b) 98,70,140
(c) 6,00,407
(d) 3,68,002
(e) 2,58,701

Q3. Write the formulae of these.

(a) Perimeter of square
(b) Perimeter of rectangle.
(c) Area of square.
(d) Area of rectangle.
(e) Volume of cube.
(f) Volume of cuboid.

Q4. Write these numbers in expanded form.

(a) 3,67,834
(b) 6,90,700
(c) 45,682
(d) 10,00,005