HARI VIDYA BHAWAN

WORKSHEET- 7 (26.03.2020)

CLASS- NURSERY

SUBJECT- MATHS

Q1.

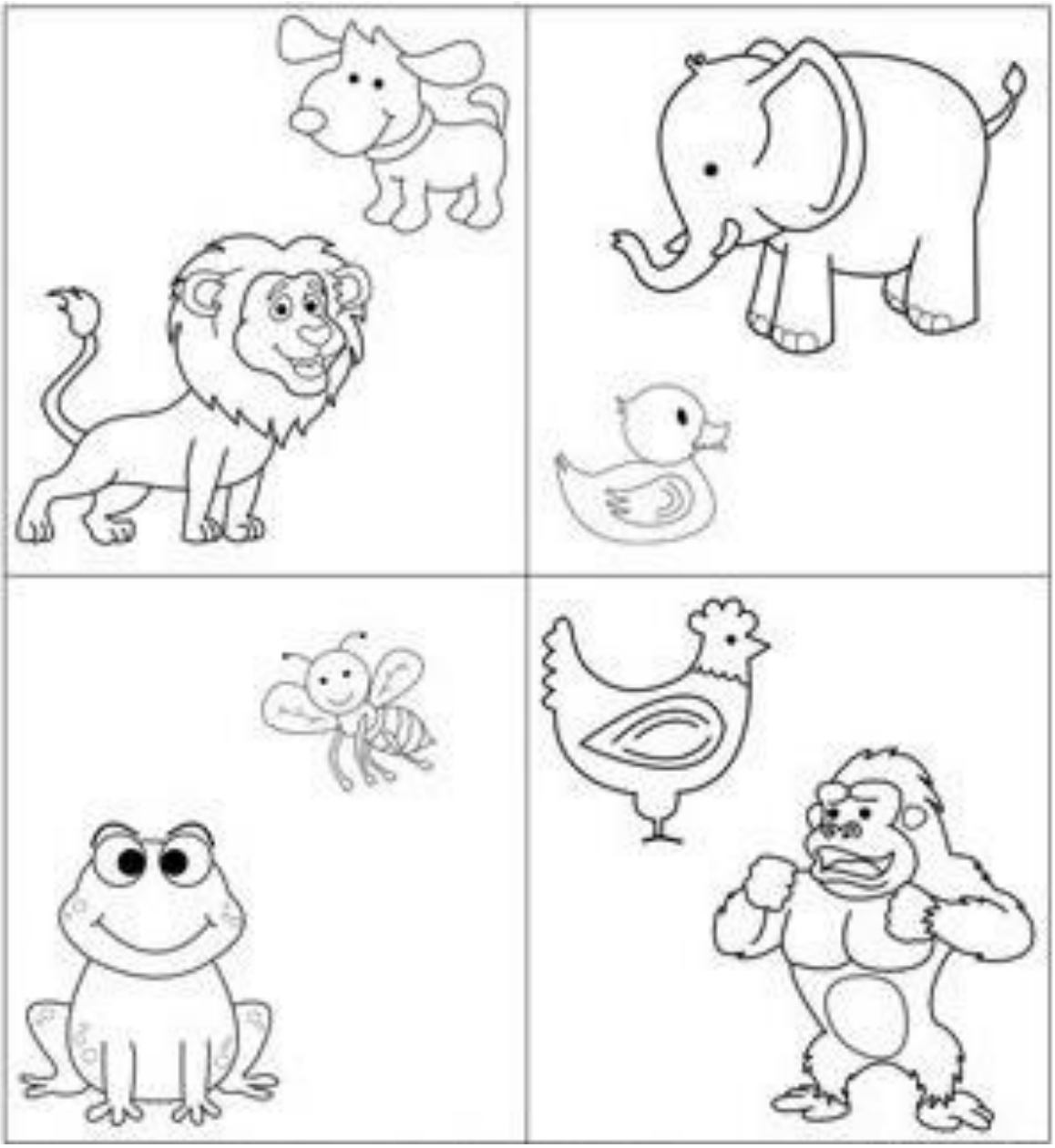

Find the big Thing and Colour it.

Q2.

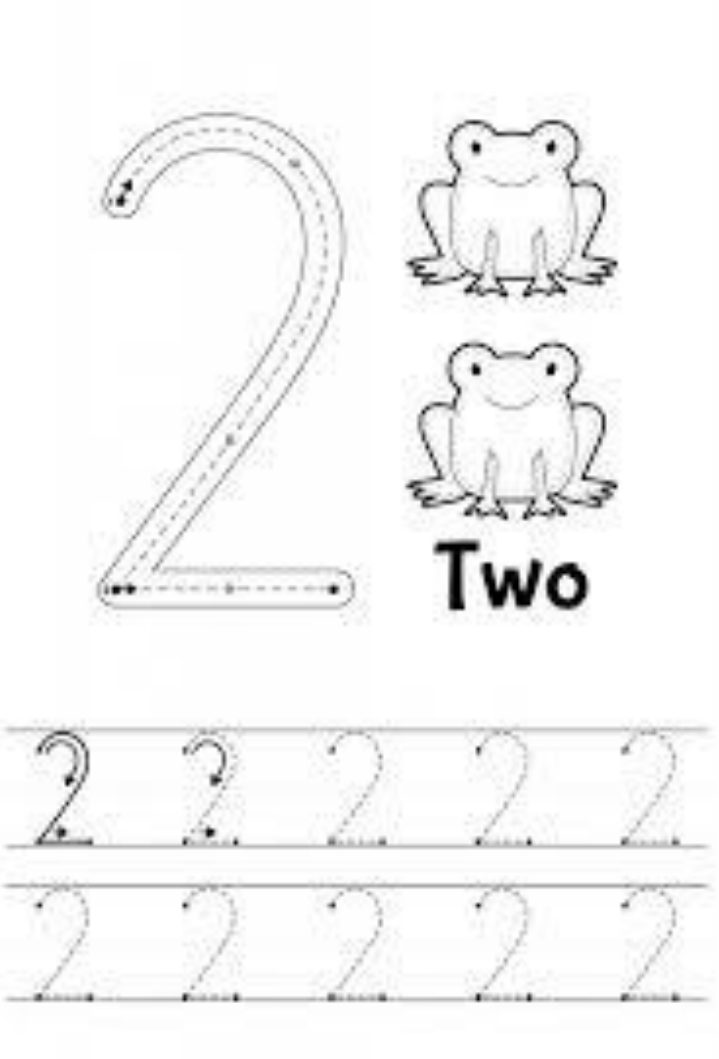

Trace Number 2.

Q3.

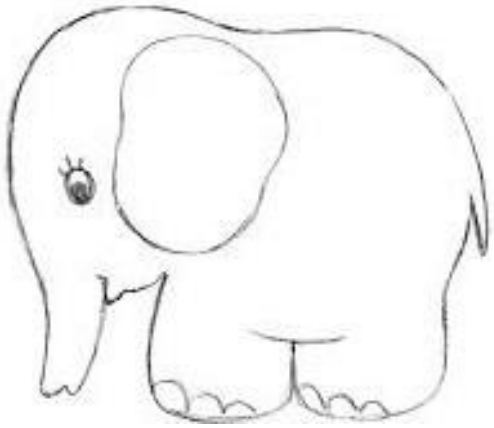

Colour The Elephant.

HARI VIDYA BHAWAN

CLASS-KG

SUBJECT-ENG WORKSHEET

DATE:26/03/20

Q1)

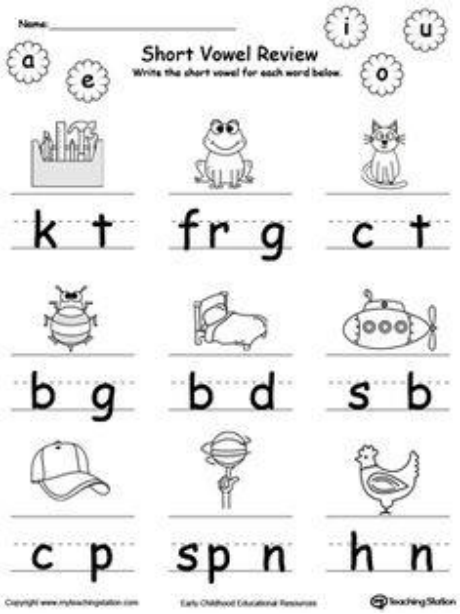

FILL THE VOWELS:

Q2) FILL THE CORRECT LETTER:

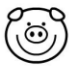 = ____ i g

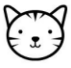 = ____ a t

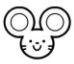 = ____ o u s e

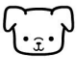 = ____ o g

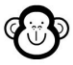 = ____ o n k e y

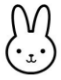 = ____ a b b i t

Q3) WRITE CAPITAL ATOZ AND SMALL atoz.

HARI VIDYA BHAWAN

CLASS—K.G

SUBJECT—MATHS WORKSHEET

DATE:26/03/20

Q1) ORAL COUNTING 1 TO 100.

Q2)

Numbers practice worksheet

Number practice worksheet : 61 to 70

61							
62							
63							
64							
65							
66							
67							
68							
69							
70							

HARI VIDYA BHAWAN

WORKSHEET-05

CLASS- I ENGLISH

Q-1. Write the feminine of these masculine words:-

MASCULINE	FEMININE
1. Boy	----------
2. Father	----------
3. Men	----------
4. Brother	----------
5. Grandfather	----------
6. Hero	----------
7. King	----------
8. Son	----------
9. Prince	----------

10. Uncle

Q-2. Underline the masculine words in these sentences. Then rewrite the sentence by changing the masculine words to feminine words. One has been done for your:-

a. Rahul's <u>father</u> is a doctor.

Rahul's mother is a doctor.

b. My uncle is an artist.

c. The boy helped the old man.

d.There are two peacocks in the zoo.

e. The lion was sleeping next to the tree.

f. I rode a horse at the fair.

HARI VIDYA BHAWAN

WORKSHEET-04

CLASS-I MATHS

Q-1. Add and write the answres in the blanks:-

a. 4 + 0 = ----------

b. 3 + 1 = ----------

c. 1 + 1 = ----------

d. 7 + 0 = ----------

e. 8 + 1 = ----------

f. 1 + 0 = ----------

Q-2. Fill in the blanks:-

a. One more than 6 is ----------.

b. One more than 8 is ----------

c. One more than 8 is ----------

d. One more than 0 is ----------

e. One more than 7 is ----------

HARI VIDYA BHAWAN

WORKSHEET -NO -4

SUBJECT-ENGLISH

. CLASS-II

DATE:-26-03-2020

Q1) Write Five lines on 'My Pet Dog'.

Q2) Write few lines on 'Nature'.

(i) ----------

(ii) ----------

(iii) ----------

(iv) ----------

(v) ----------

Q3)Fill in the blanks with I or me.

(a) -------- have no pen

(b) Give ---------- your pencil.

(c) can ---------- see the pictures?

(d) My dad told --------- about the accident.

(e) My sister bought a book for ----------.

HARI VIDYA BHAWAN
WORKSHEET-2
SUB- MATHS
Date: 26/03/2020

Q.1 Add the given numbers and write the answers.

1) 24+63
2) 56+42
3) 25+55
4) 48+66
5) 89+25

Q.2 write the ordinal numbers from 1 to 20.

Q.3 write the number names from 1 to 50.

Q.4 write the table of 2.

HARI VIDYA BHAWAN

ENGLISH WORKSHEET -4 with anwers

CLASS-III DATE- 26 MARCH,2020

Q1. Match the singular words to their plural forms :

SINGULAR	PLURAL
a) Cow	Purses (e)
b) Book	Bottles(c)
c) Bottle	Books(b)
d) Table	Cows(a)
e) Purse	Tables (d)

Q2. Fill in the blanks using (-able) or (-en) :

a) I want to _____ (straight) my hair.

Ans. Straighten

b) Dogs are very _____ (love) animal

Ans.Lovable

c) Add some sugar to _____(sweet) the juice.

Ans.Sweeten

d) The movie was _____ (enjoy).

Ans.Enjoyable

e) All the sums were _____ (do).

Ans.Doable

Q3. Unjumbled the words:

a) HAIRC- CHAIR

b) NAF-FAN

c) ROOD-DOOR

d) PNELIC-PENCIL

e) GNESHIL-ENGLISH

Q4. Write five lines on your "MY SCHOOL":

HARI VIDYA BHAWAN
SUBJECT- MATHEMATICS – WORKSHEET - 4
CLASS- III

Date : 26-3-2020

Q1.

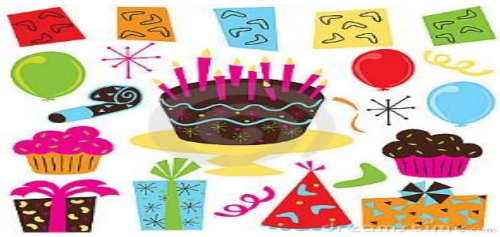

Identify the shapes of the different objects in the picture and complete the table:

S.No	Object name	Shape of the object

Q2.

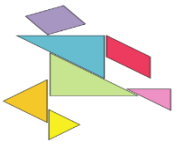

Observe the tangram :

(a) How many squares are there in a tangram set ?

(b) How many triangles are there in a tangram set ?

Q3. Write all the numbers that come between the following numbers:

(a) 566 and 603 (b) 1,781 and 1,812

Q4. Fun time

MAKE YOUR OWN WALL HANGING:

- Take four waste paper cut outs. (eg.square,triangle)
- Decorate it by waste material. (eg. Pluses, bangles, etc.)

Hari Vidya Bhawan

Subject- English (worksheet - 4)

Class- IV

Date: 26.03.2020

Q1. Complete the conversation using will or won't.

(a) ____ you come for the match tomorrow.
(b) There are dark clouds.It _____ rain soon.
(c) I have eaten four cupcakes. I hope I ____ be sick.
(d) Who ____ pick you up after the game?

Q2. Write meaning of the following words.

(a) Eager-
(b) Forget-
(c) Cloaks-
(d) Proud-

Q3. Fill the blanks with conjunctions.

(a) "Clean up your room now_____ you will not be going out to play", said mother.(or/ so)
(b) I completely forgot to study for the test ____ I got very good marks. I was lucky!(and/but)
(c) I want to shop for a new dress,shoes, necklace _____ bracelet.(and/or)
(d) She went to bed____ she brushed her teeth.(Before/after)

Q4. Write five preventive measures to fight with Coronavirus.

HARI VIDYA BHAWAN
CLASS-4th
MATHS WORKSHEET 4
Date: 26-03-2020

Q1) Write the next three number in the pattern:-

a) 107, 109, 113, 119,_____,_____,_____

b) 1, 3, 9, 27, _____,_____,_____

c) 1, 4, 9, 16, _____,_____,_____

Q2) Complete the pattern:

a) A1, B2, C3, D4, _____,_____,_____

b) Aa11, Bb22, Cc33, Dd44,_____,_____,_____

Q3) Observe the picture and draw the next pattern:-

a) 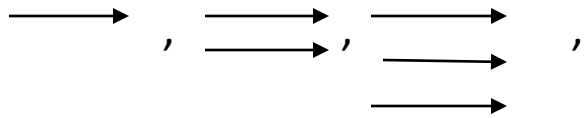

Q4) Observe the patterns of side and arrange in sequence.

a) 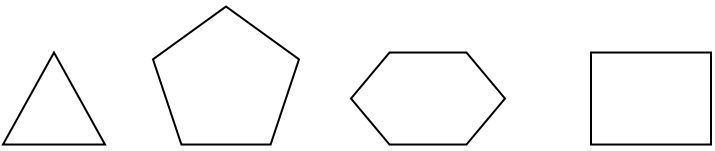

Hari Vidya Bhawan

Subject- English (worksheet - 4)

Class- V

Date: 26-03-2020

Q1. Write meaning of the following words.

(a) Huge-
(b) Wise-
(c) Pretend-
(d) Remarkable-

Q2. Rewrite the sentences using because,as,since or so.

(a) Rehan was very happy.He won the scholarship.
(b) Ansh was already in town. He decided to visit the tourist sports.
(c) It was snowing. Rita did not go out to meet her friends.
(d) Anju slept. She was late to the school.

Q3. Pick the word that best completes the sentences.

(a) The black dog_____
- With the bones
- Barked at the cat

(b) Sahil and shivam_____
- and their friends
- Played baseball today

(c)A red flower _____
- With green leaves
- Free in the garden

(d) My coat and gloves_____
- and my hat
- that keep me warm

Q4. Write five preventive measures to fight with Coronavirus.

HARI VIDYA BHAWAN
SUBJECT- MATHEMATICS – WORKSHEET - 4
CLASS- V

Date : 26-3-2020

Q1. Write the following numbers in words:

(a) 6,25,310 (b) 70,99,120
(c) 45,78,321 (d) 65,03,709
(e) 43,78,900

Q2. Arrange the following in descending order:

(a) 98,67,223
(b) 54,44,066
(c) 45,66,099
(d) 23,90,876
(e) 67,09,423

Q3. Solve these problems:

(1) 678 x 45 (2) 701 x 607 (3) 9035 ÷ 25

Q4. Add the numbers :

- 3,45,678 + 2,78,945 (b) 8,78,345 + 87,903

Q5. Fun time

Make an Indian and International numeration place value chart on A4 sheet: