HARI VIDYA BHAWAN

WORKSHEET – 5 (24.03.2020)

CLASS – NURSERY

SUBJECT- ENGLISH

Q1.

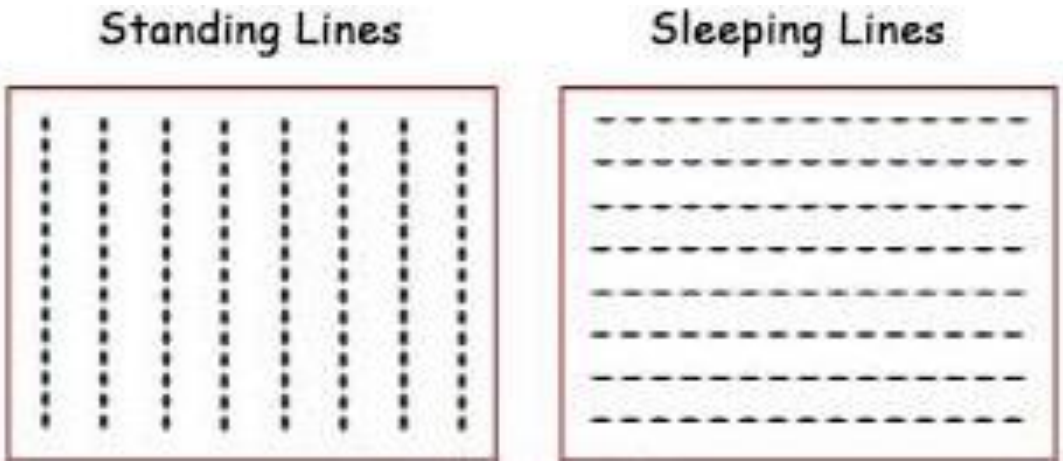

Trace The Lines?

Q2.

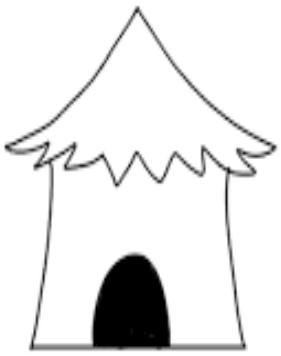

Colour the hut.

HARI VIDYA BHAWAN

WORKSHEET 5 (24.03.2020)

CLASS- NURSERY

SUBJECT – MATHS

Q1.

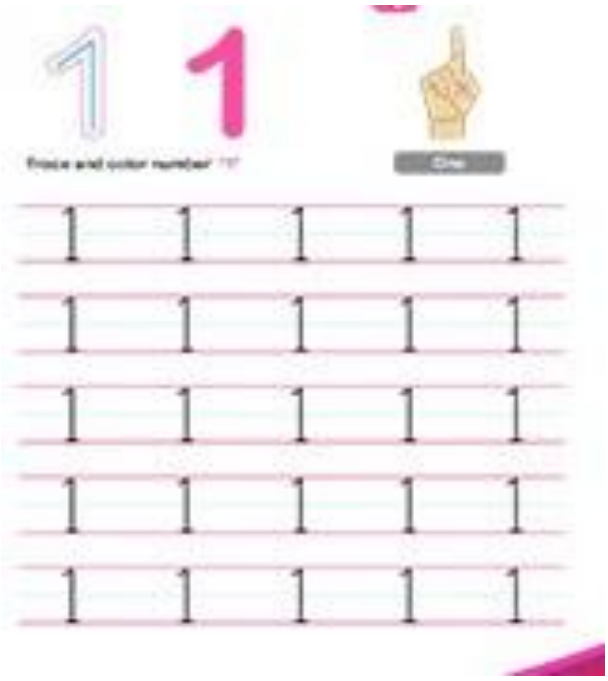

Trace number 1.

Q2.

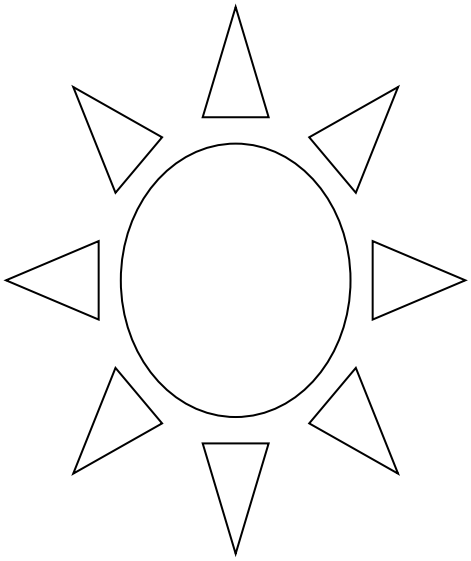

Colour The Circle Shape.

# HARI VIDYA BHAWAN

## WORKSHEET

## SUBJECT-ENGLISH

## CLASS-KG

## Q1) MATCH THE LETTER WITH THE SAME LETTERS.

| | |
|---|---|
| A | M |
| M | A |
| Q | P |
| P | Q |
| W | A |
| A | W |

## Q2) WRITE A TO Z .

## Q3) WRITE a to z .

## Q4) FILL THE MISSING VOWELS (a,e,i,o,u).

1) H _____ n
2) F _____ n
3) B _____ t
4) H _____ t
5) F _____g

# HARI VIDYA BHAWAN

## CLASS—K.G

## SUBJECT—MATHS WORKSHEET

**DATE:24/03/20**

**Q1) ORAL COUNTING 1 TO 100.**

**Q2) WRITE 1TO 50 COUNTING.**

**Q3) FILLUP THE BLANKS.**

a) 26_____

b) 40_____

c) 12_____14

d) _____12

e) _____33

f) _____10

g) 43_____45

h) 7_____

**Q4) DRAW A CIRCLE SHAPE OBJECT AND COLOUR IT.**

**Q5) COUNT AND WRITE:**

**a)** 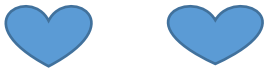 ----- _____

**b)** 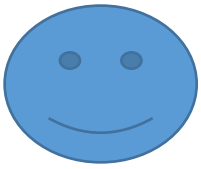 ----- _____

**c)** 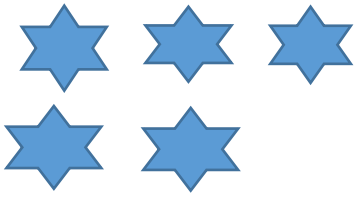 ----- _____

**d)** 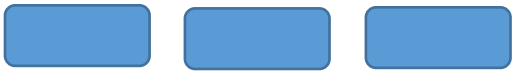 ----- _____

# HARI VIDYA BHAWAN

## WORKSHEET-04

## CLASS-I ENGLISH

**DATE: 24-03-2020**

**Q-1.** Add ''ing'' to make new word :-

**i.** Sit + _____ = _____

**ii.** Drink + _____ = _____

**iii.** Play + ____ = _____

**iv.** Watch + ____ = _____

**v.** Sing + ____ = _____

**vi.** Ring + ____ = _____

**vii.** Run + ____ = _____

**viii.** Talk + ____ = _____

**ix.** Climb + ____ = _____

**x.** Think + ____ = _____

**Q-2.** Write 5 sentences using ''ing'' in each sentence:-

# HARI VIDYA BHAWAN

**DATE-23-03-2020** **WORKSHEET-02**

## CLASS-I MATHS

**Q-1. Fill in the blanks:-**

**a)** The number just after 3 is _____.

**b)** The number just before 2 is _____.

**3)** The number between 6 and 8 is ____.

**Q-2. Guess who am I ?**

**a)** I am the number that comes just after 7 _____.

**b)** I am the number that comes just before 4 ____.

**c)** I am the number that comes between 2 and 4 ____.

**d)** I am the number that comes between 7 and 9 ____.

**e)** I am the number that comes before 6 and after 4 _____.

**f)** I am the nubmer that comes before 1 _____.

**g)** I am the number that comes after 5 and before 7 ____.

**HARI VIDYA BHAWAN**

**WORKSHEET -NO -3**

**SUBJECT-ENGLISH**

**. CLASS-II**

**DATE:-24-03-2020**

**Q1) Write the antonyms of the given words.**

**(a) Hot. ----------**
**(b) Old. ----------**
**(c) Fast. ----------**
**(d) Big. ----------**
**(e) Happy. ----------**

**Q2) Write five lines on my best friend.**

**(i) ----------**
**(ii) ----------**
**(iii) ----------**
**(iv) ----------**
**(v) ----------**

**Q3) Circle the proper nouns in the following sentence**

**(a) Radha is a beautiful girl**

**(b) India Gate is a very famous monument.**

**(c) Rohan is playing with his toys.**

**(d Meenu is going to the school**

**HARI VIDYA BHAWAN**

**WORKSHEET NO-1**

**SUBJECT-MATHS**

**CLASS-II**

**DATE:-24-03-2020**

**Q1) Write the numbers in the standard form.**

**(a) 60 + 2 ------**
**(b) 40 + 7 ------**
**(c) 20 + 4 ------**
**(d) 10 + 9 ------**
**(e) 90 + 5 ------**

**Q2) Write the number names**

**(a) 848 ----------**
**(b) 246 ----------**
**(c) 528 ----------**
**(d) 962 ----------**

**Q3) Draw different types of shapes and colour it.**

**HARI VIDYA BHWAN**

# English Worksheet-3

Class-III Date-24 March 2020

Q1. Circle the nouns in each sentences :

a) Hockey is my favorite sport.

b) Sita is feeling thirsty.

c) A monkey jumped on the tree.

d) The plane landed safely.

e) The doctor gave me a medicine.

Q2. Write the plural forms of the following:

a) Book -

b) Table -

c) Picture -

d) Frame -

e) Pencil -

Q3. Fill in the blanks using articles (a,an,the) :

a) _____ umbrella is very colorful.

b) _____Taj Mahal is located at Agra.

c) _____ boy is reading a book.

d) _____ owl is sitting on the tree.

e) _____ cricket match is being played.

Q4. Write the antonyms of the following:

a) Long -

b) Clean -

c) Day -

d) Fat -

e) Thick -

**HARI VIDYA BHAWAN**
**SUBJECT- MATHEMATICS (WORKSHEET-3)**
**CLASS- III**

**Date: <u>24-3-2020</u>**

Q1. Fill in the missing sign (+ or -)

a. 3 ___ 9 = 12
b. 456 ___ 10 = 446
c. 120 ___ 5 = 125
d. 45 ___ 7 = 38
e. 68 ___ 1 = 69
f. 12 ___ 6 = 18
g. 378 ___ 12 = 390
h. 200 ___ 40 = 240
i. 160 ___ 4 = 156
j. 23 ___ 7 = 30

Q2. Fill in the missing number :

1. 24 + 6 = ___
2. 36 + ___ = 42
3. ___ + 10 = 35
4. 50-20 = ___
5. 35 - ___ = 25
6. ___ - 6 = 46
7. 222 + ___ = 230
8. ___ - 100 = 400
9. 400 + 300 = ___
10. 156 - ___ = 150

Q3. Solve the following problem :

(a) 7 3 9 9 - 6 1 2 5
(b) 8 3 2 0 - 4 1 1 0
(c) 9 2 7 6 - 2 0 4 3
(d) 8 7 9 3 - 2 4 8 9
(e) 5 4 0 9 - 2 1 9 8

# Hari Vidya Bhawan

Subject- English (worksheet - 3)

Class- IV

Date: 24.03.2020

Q1. Unscramble these words.

(a) TOKO -
(b) CEAM-
(c) DEAM-

Q2. Write meaning of the following words.

(a) Chorus-
(b) Cologne-
(c) Blaze-
(d) Gruel-

Q3. Read these sentences and fill the correct options.

(a) He said that he ____ (will/may) definitely come tomorrow.
(b) Amna is not sure about her plans.She ____(may not/will not) go this weekend.
(c) It is already sold out. You _____ (may not/ will not) find it in the stores.
(d) Human beings _____ (will/may) travel to other galaxies in future.

Q4. Write five lines on topic" Coronavirus disease".

# HARI VIDYA BHAWAN
# CLASS-4th
# MATHS WORKSHEET 3
# Date: 24-03-2020

Q1) Write the Time in 24 hour format:

a) 11:28 a.m ----

b) 4:56 p.m -----

c) 9:45 a.m ----

d)2:35 p.m ---

e) 10:53 p.m ----

Q2) Fill in the blanks :

a)3:15 a.m is _____ hours.

b)17:21 hours is _____ p.m.

c) 12:26 a.m is _____ hours.

d) 11:15 hours is _____a.m.

Q3)Sandhya reaches the school at 8:48 a.m.But the school starts at 8:30 hours.

Did she reach or miss the school?

Q4)Draw a beautiful clock in your copy and show your favourite time( any time).

And the clock .

# Hari Vidya Bhawan

Subject- English (worksheet - 3)

Class- V

Date: 24-03-2020

Q1. Write meaning of these words.

(a) Squash-
(b) Wheelbarrow-
(c) Publisher-
(d) Wand-

Q2. Unscramble these words.

(a) NYMA -
(b) PWEE-
(c) APCEE-

Q3. Choose the correct option to make appropriate word combination.

(a) Noise

1. Do. 2. Take. 3. Make. 4. Have

(b) the dishes

1. Do. 2. Take. 3. Make. 4. Have

(c)a haircut

1. Do. 2. Take. 3. Make. 4. Have

(d) lunch

1. Do. 2. Take. 3. Make. 4. Have

Q4. Write five lines on the topic " Coronavirus disease".

**HARI VIDYA BHAWAN**
**SUBJECT- MATHEMATICS (WORKSHEET - 3)**
**CLASS- V**

**Date: <u>24-3-2020</u>**

Q1. Write 148,603 in expanded form :

_____

Q2. Put sign > or <

1. 1023 ____ 6543
2. 3055 ____ 6789
3. 1290 ____ 1034
4. 8009 ____ 8099
5. 4506 ____ 5064

Q3. Circle the smallest number :

| | | | | |
|---|---|---|---|---|
| a. | 6785 | 8976 | 6578 | 3456 |
| b. | 1002 | 2398 | 9002 | 1000 |
| c. | 4569 | 3452 | 8976 | 2340 |
| d. | 3209 | 2190 | 3490 | 3049 |

Q4. Round off the number to nearest 1000.

a. 14,555
b. 20,456
c. 13,567
d. 92,515
e. 34,789

Q5. Write the numbers in words :

i. 60,432
ii. 45,701
iii. 34,001
iv. 23,789
v. 43,678