हरि विद्या भवन

वर्कशीट - 3

विषय - हिंदी

कक्षा - नर्सरी

पाठ - 1 (स्वर)

तिथि - 23 अप्रैल 21 / दिन - शुक्रवार

निर्देश: -

· कृपया अब से ध्यान दें कि संबंधित विषय की notebook में सभी वर्कशीट पूरी होनी चाहिए।

· ये वर्कशीट आपके आवधिक परीक्षण के रूप में मानी जाएगी, मार्क पूरा होने पर दिया जाएगा और आपको पेन पेपर टेस्ट के लिए उपस्थित होना होगा जो स्कूल में फिर से खुलता है।

· अपने पाठ्यक्रम की पुस्तक से अध्याय के कार्यपत्रक में दिए गए प्रत्येक विषय को पढ़ें।

· सभी छात्रों को पाठ्यक्रम की किताबें खरीदनी चाहिए क्योंकि यह आपको अध्याय को समझने में सक्षम करेगा।

· कार्यपत्रक से संबंधित सभी प्रश्नों को सुबह 8:00 बजे से दोपहर 1:30 बजे तक हल किया जाएगा।

आओ मिलकर गाएँ

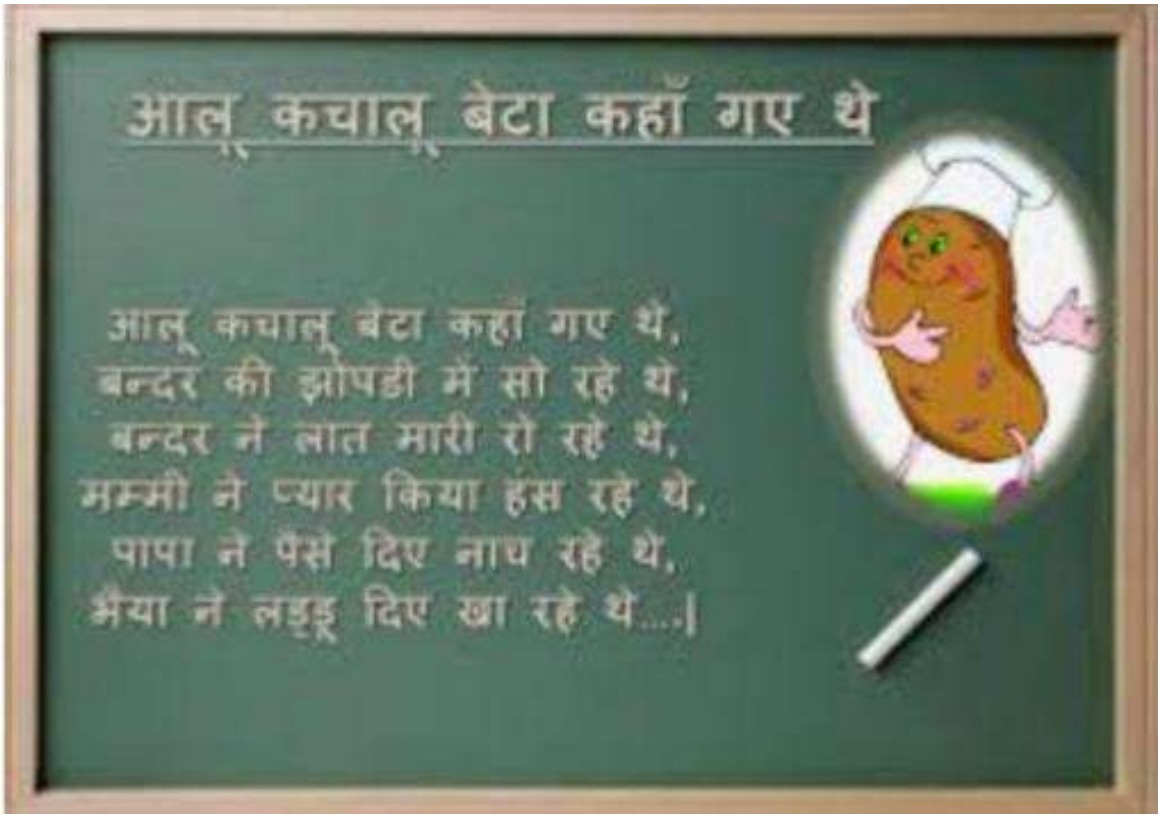

आओ लिखना सीखें

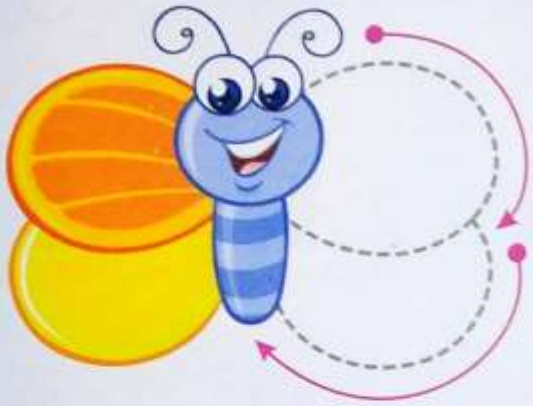

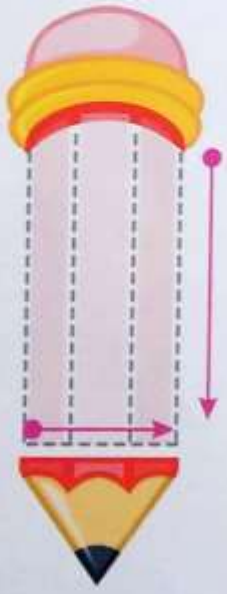

बिंदुओं को आपस में मिलाते हुए अनुरेखण कीजिए।

हरि विद्या भवन

वर्कशीट - 3

विषय - हिंदी

कक्षा - K.G.

पाठ - 2 (व्यंजन)

तिथि - 23 अप्रैल 21 / दिन - शुक्रवार

निर्देश: -

· कृपया अब से ध्यान दें कि संबंधित विषय की notebook में सभी वर्कशीट पूरी होनी चाहिए।

· ये वर्कशीट आपके आवधिक परीक्षण के रूप में मानी जाएगी, मार्क पूरा होने पर दिया जाएगा और आपको पेन पेपर टेस्ट के लिए उपस्थित होना होगा जो स्कूल में फिर से खुलता है।

· अपने पाठ्यक्रम की पुस्तक से अध्याय के कार्यपत्रक में दिए गए प्रत्येक विषय को पढ़ें।

· सभी छात्रों को पाठ्यक्रम की किताबें खरीदनी चाहिए क्योंकि यह आपको अध्याय को समझने में सक्षम करेगा।

· कार्यपत्रक से संबंधित सभी प्रश्नों को सुबह 8:00 बजे से दोपहर 1:30 बजे तक हल किया जाएगा।

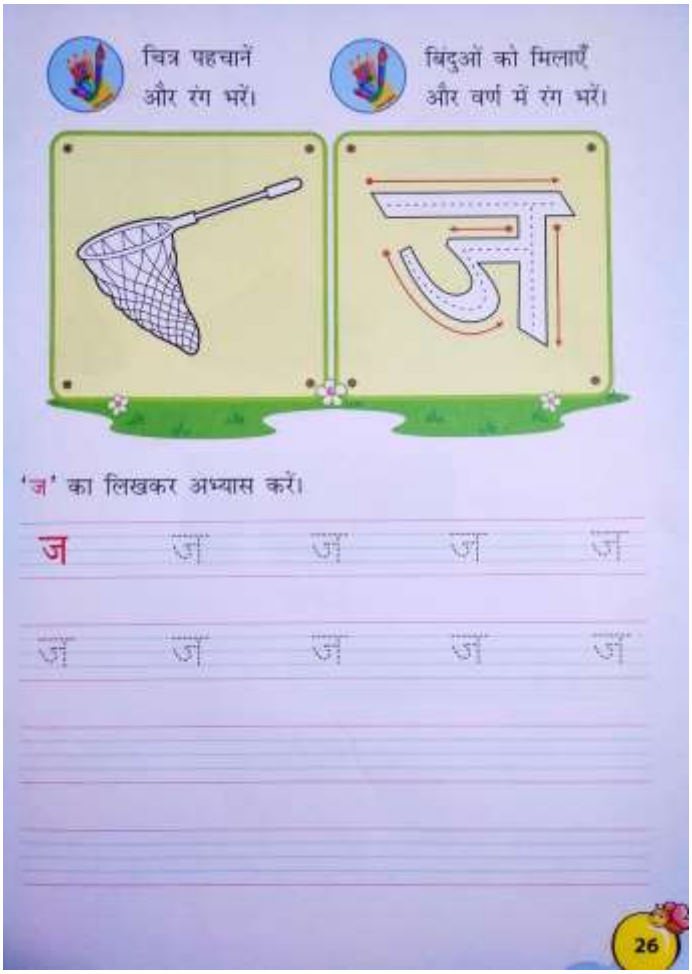

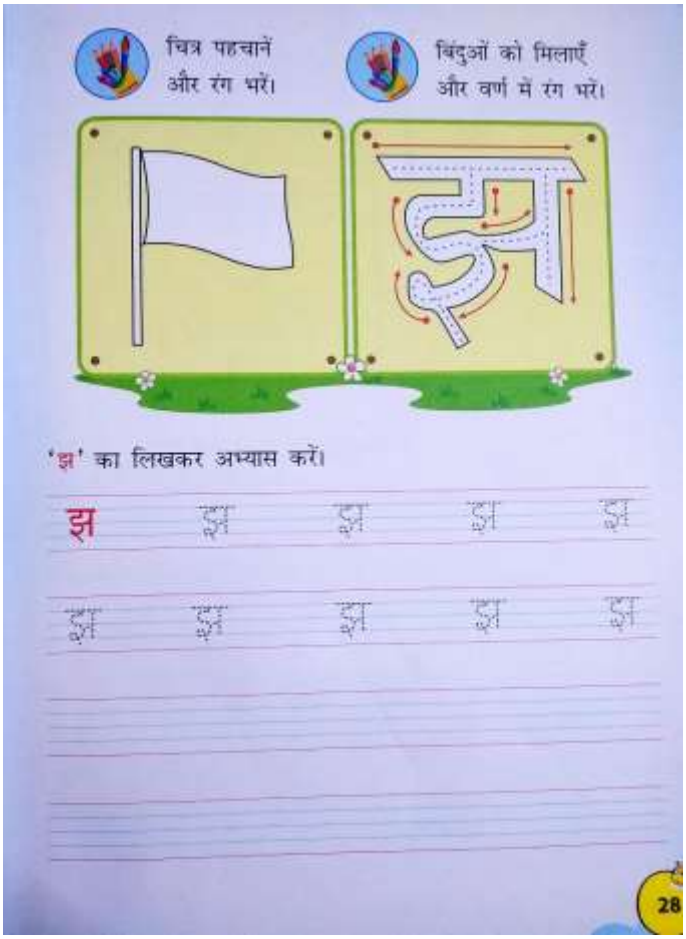

प्रश्न :- स्वर 'अ' से 'अः' तक तथा व्यंजन 'क' से 'ड़' तक लिखें।

अभ्यास

यह कार्य अपनी हिंदी की कॉपी तथा किताब में करें।

आओ गीत गाएँ

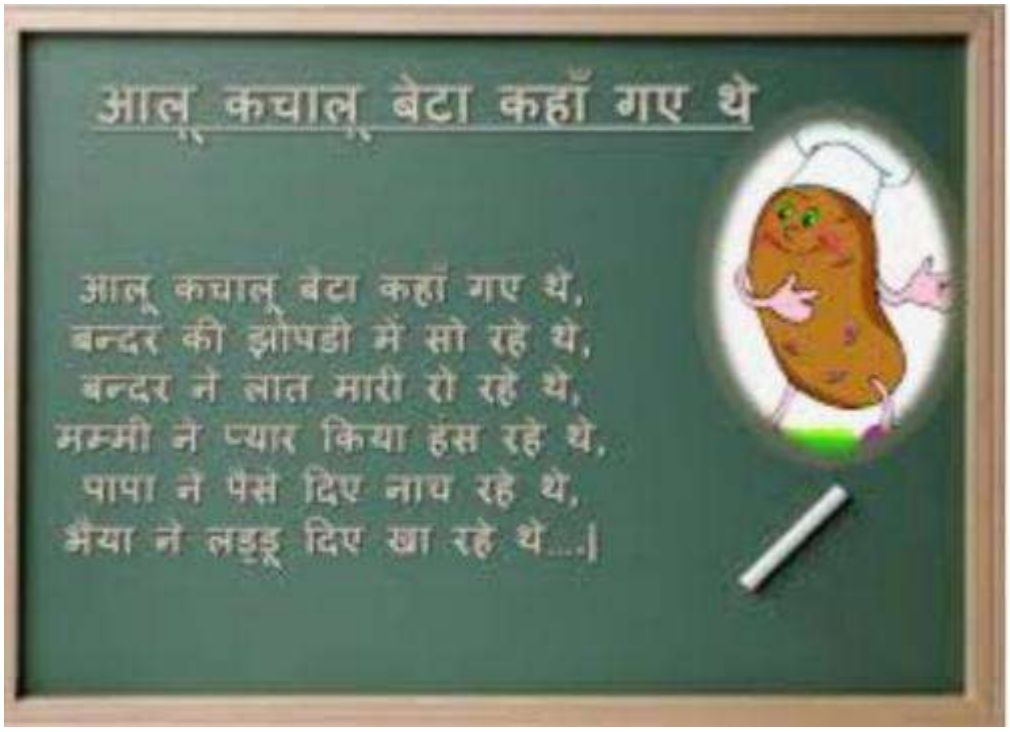
आलू कचालू बेटा कहाँ गए थे
आलू कचालू बेटा कहाँ गए थे,
बन्दर की झोपडी में सो रहे थे,
बन्दर ने लात मारी रो रहे थे,
मम्मी ने प्यार किया हंस रहे थे,
पापा ने पैसे दिए नाच रहे थे,
भैया ने लड्डू दिए खा रहे थे....।

HARI VIDYA BHAWAN

CLASS -I

SUBJECT – EVS

WORKSHEET – 6

CHAPTER – 3 HOME AND AROUND

Date – 23.04.21

 # Instructions:-

*** Please note from now onwards all worksheet should be completed in Notebook of respective subjects.**

*** These worksheet will be considered as your periodic test, marks will be given on computation else you will have to appear for pen paper test ones the school reopen.**

*** Read every topic which will be given in worksheet of the chapter from your course book.**

*** All students must purchase course book as it will enable you to understand the chapter.**

*** All queries regarding worksheet shall be resolved from 8:00 a.m. to 3:00 p.m.**

*** Watch the video of chapter 3 given in the Next Curriculum App.**

HOME AND AROUND

Q1 – Fill in the blanks –

(a) People watch television and relax in the living room.
(b) People study and do their homework in the study room.
(c) People cook food in the kitchen
(d) People eat food in the dining room
(e) People rest and sleep in the bedroom
(f) People bathes in the bathroom

Q2 – What does our house gives us?

Ans . Our house gives us shelter and keeps us safe.

HARI VIDYA BHAWAN

CLASS – 1

SUBJECT – MATHS

WORKSHEET – 5

CHAPTER – 2 (Numbers 0 – 9)

Date – 23-04-2021

 # Instructions:-

*** Please note from now onwards all worksheet should be completed in Notebook of respective subjects.**

*** These worksheet will be considered as your periodic test, marks will be given on computation else you will have to appear for pen paper test ones the school reopen.**

*** Read every topic which will be given in worksheet of the chapter from your course book.**

*** All students must purchase course book as it will enable you to understand the chapter.**

*** All queries regarding worksheet shall be resolved from 8:00 a.m. to 3:00 p.m.**

*** Watch the video of chapter – 2 given in the Next Curriculum App.**

NUMBERS (0-9)

Q1) Write the missing numbers in the spaces provided .

0 1 2 3 4 5 6 7 8 9

Q2- Write the numbers that comes :

(a) Before 9 8
(b) After 7 8
(c) Between 6 and 8 7
(d) After 12 13
(e) Before 8 7
(f) Between 10 and 12 11

HARI VIDYA BHAWAN

CLASS :-2nd

SUBJECT :-English

TOPIC :- Rama learns to read

WORKSHEET - 6

Date :-23rd April 21 / Day :-FRIDAY

Instructions :-

- **Please note from now onwards all worksheet should be completed in notebook of respective subject.**
- **These worksheet will be considered as your periodic test, mark will be given on completion else you will have to appear for pen paper test ones the school reopens.**
- **Read every topic which will be given in worksheet of the chapter from your course book.**
- **All the students must purchase course books as it will enable you to understand the chapter.**

All queries regarding worksheet shall be resolved from 8:00 am to 1:30

Difficult words(write each word 3times)

- **Lunch**
- **Classroom**
- **Playground**
- **Flying**
- **Playing**
- **Grazing**
- **little**
- **Smiled**

- Apartment
- Declared
- Together
- Classroom
- Friends
- Learning
- Enjoyed

WORD MEANING:-

in turn: as a reply

declared: announce ***something*** after taking a decision

grinned: smiled

stated: to say something strongly

Get Going

A. Let us find the answers from the story.

1. Who said this and to whom?
   (a) "Yes, she is Rama. Her father is the security guard in our apartment." Gia to Hussain
   (b) "*Didi*, I love to come here every day. I want to go to school too. I want to read books like you, *didi*." Rama to Gia
   (c) "Do you know her?" Hussain to Gia
2. Read these sentences. Write **T** for true or **F** for false.
   (a) Rama and Hussain were playing with a flying disc. F
   (b) Rama wanted to go to school. T
   (c) Gia's father is a security guard. F
   (d) Gia and Rama met at the park to study. T
   (e) Rama brought guavas for Gia and Hussain. T
   (f) Hussain taught Rama to write. T

(B) Ans-1 :- Rama was the daughter of a security guard in the school and her father did not gave the money to sent her to School.

B. Let us read between the lines.

1. Why couldn't Rama go to school like Gia?
2. Gia tells Rama that she will help her read and write. What does this tell us about Gia? Gia is a kind and helpful girl

Do all the work in your notebook and textbook both.

Next curriculum app

HARI VIDYA BHAWAN

CLASS :-2nd

SUBJECT :-Maths

TOPIC :- NUMBER'S TILL 100

WORKSHEET - 6

Date :- 23rd April 21 / Day :-FRIDAY

Instructions :-

- **Please note from now onwards all worksheet should be completed in notebook of respective subject.**
- **These worksheet will be considered as your periodic test, mark will be given on completion else you will have to appear for pen paper test ones the school reopens.**
- **Read every topic which will be given in worksheet of the chapter from your course book.**
- **All the students must purchase course books as it will enable you to understand the chapter.**
- **All queries regarding worksheet shall be resolved from 8:00 am to 1:30**

Book-C(page no.17,18 and 19)

2.6 Increasing and Decreasing Order

Learning Outcome(s): Order numbers

1. Arrange these sets of numbers in increasing order.

(a) 74 47 79

47, 74, 79

(b) 30 13 31 43

13, 30, 31, 43

(c) 72 27 57 87 78

27, 57, 72, 78, 87

2. Arrange these sets of numbers in decreasing order.

(a) 49 92 50

92, 50, 49

(b) 65 75 56 67

75, 67, 65, 56

(c) 9 20 22 12 32

32, 22, 20, 12, 9

3. What is the greatest and smallest 2-digit number that you can make with each set of digits?

(a) 9, 2
Greatest number 92
Smallest number 29

7, 4
Greatest number 74
Smallest number 47

8, 6
Greatest number 86
Smallest number 68

5, 3
Greatest number 53
Smallest number 35

(b) Arrange all the greatest numbers formed in increasing order.

53 74 86 92

4. Navya and her parents shop at the fair. They buy 29 decorative items, 48 packets of sweets, 56 plastic garlands and 50 *diyas*. Write the number of items they buy in decreasing order.

56 50 48 29

2.7 Even and Odd Numbers

Learning Outcome(s): Identify even and odd numbers

1. Circle all the odd numbers.

11 87 47 96 23 92 10

24 84 48 6 66 74 53

2. Write the next five odd numbers.

(a) 67, 69, 71 73 75 77 79

(b) 41, 43, 45 47 49 51 53

3. Write the next five even numbers.

(a) 66, 68, 70 72 74 76 78

(b) 40, 42, 44 46 48 50 52

Next curriculum app.

HARI VIDYA BHAWAN

CLASS – 3

SUBJECT – General Knowledge

WORKSHEET – 3

Unit – 1 The Asiatic Nations India

- **Do this work in your Book.**

Date – 23/04/2021

 # Instructions: -

*** Please note from now onwards all worksheet should be completed in Notebook of respective subjects.**

*** These worksheets will be considered as your periodic test, marks will be given on computation else you will have to appear for pen paper test ones the school reopen.**

*** Read every topic which will be given in worksheet of the chapter from your course book.**

*** All students must purchase course book as it will enable you to understand the chapter.**

*** All queries regarding worksheet shall be resolved from 8:00 a.m. to 1:30 p.m.**

*** Page No – 11,12,13,14,15**

5. Famous Musicians

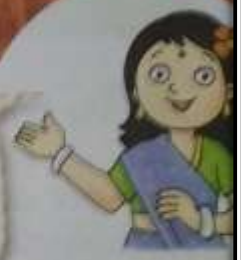

Now moving on from books, what about exploring some musical instruments? Have you heard about Pandit Ravi Shankar? He is one of the best players of sitar, a string musical instrument that originated in India.

Identify a few other instrument players with the musical instruments they play. The first one has been done for you.

1. 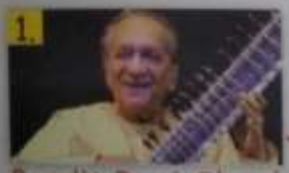
Pandit Ravi Shankar

2. 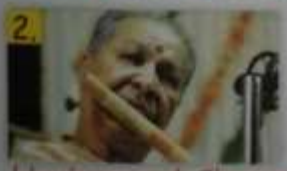
Hariprasad Chaurasia

3. 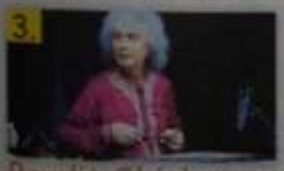
Pandit Shivkumar Sharma

4. 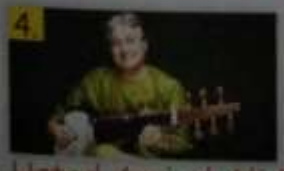
Ustad Amjad Ali Khan

5. 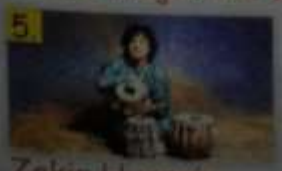
Zakir Hussain

a. Famous for playing the **sarod** (4)

b. Famous for playing the string instrument **sitar**

c. A prominent Indian **tabla** player (5)

d. A renowned **santoor** (3) player

e. Legendary master of (2) the bamboo **flute**

Unit-2
The Asiatic Nations
Other Countries

6. Foods of Asia

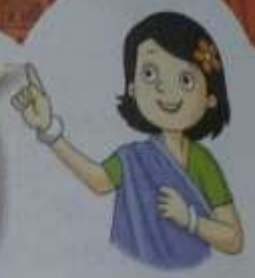

I am sure you all are familiar with dishes like sushi, dumpling, chow mein, thukpa, etc. Although these dishes are available at Indian restaurants, they are not originally from India. Let's check the origins of some of these dishes.

Write the name of the place of origin for each of these dishes. Use the Help Box as your guide.

1.

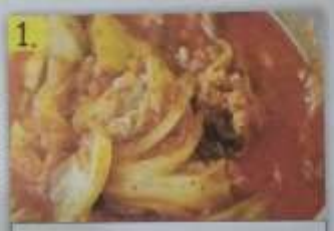

kimchi

Korea

2.

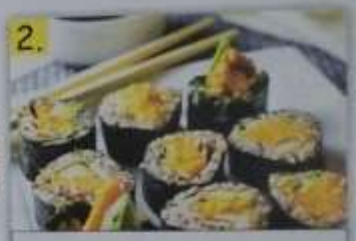

sushi

Japan

3.

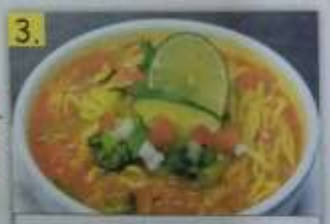

thukpa

Tibet

4.

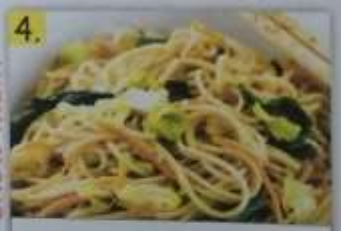

chow mein

China

5.

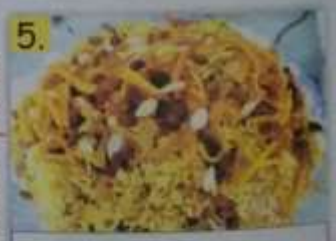

kabuli pulao

Afghanistan

6.

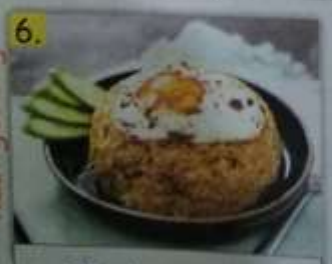

nasi goreng

Indonesia

7.

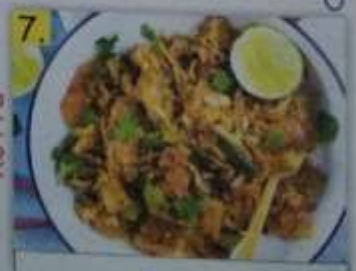

kottu

Sri Lanka

Help Box

a. Sri Lanka
b. Indonesia
c. Afghanistan
d. Korea
e. Japan
f. Tibet
g. China

7. Famous Cities

Now that you have some idea about the cuisines of Asian countries, what about exploring some famous cities of these countries!

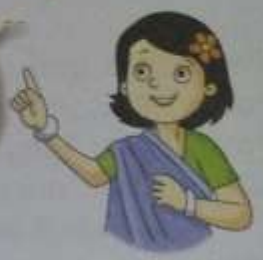

Look at the famous landmarks of some of the capital cities of Asian countries. Write the city names below their pictures using the Help Box.

1.

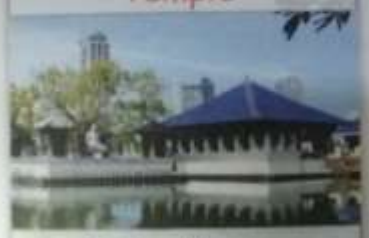

Gangaramaya Temple

Colombo

2.

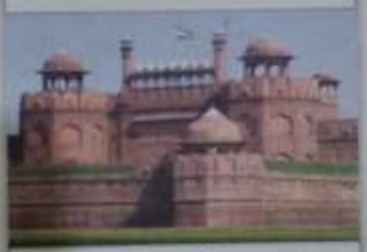

Red Fort

Delhi

3.

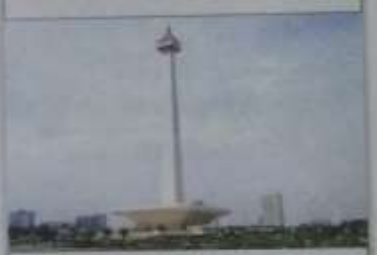

Monas

Jakarta

4.

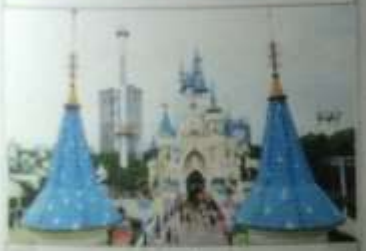

Lotte World

Seoul

5.

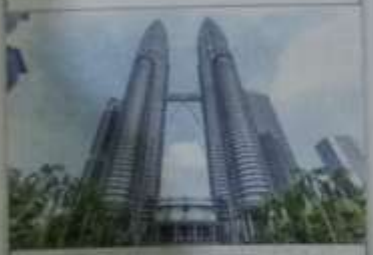

Petronas Towers

Kuala Lumpur

6.

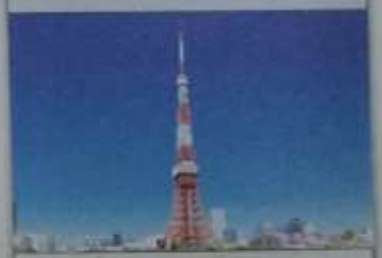

Tokyo Tower

Tokyo

Help Box

a. Delhi
b. Jakarta
c. Kuala Lumpur
d. Tokyo
e. Seoul
f. Colombo

8. Sources of Energy

Petrol, gas and coal are the sources of energy. Nature takes thousands of years to make them. They are called fossil fuels. They are finishing very fast. So we should use natural sources of energy more than fossil fuels.

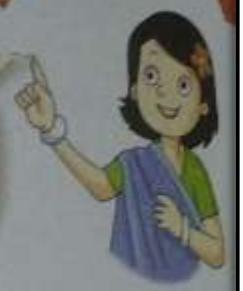

Write the names of these alternative sources of energy. Use the Help Box as your guide.

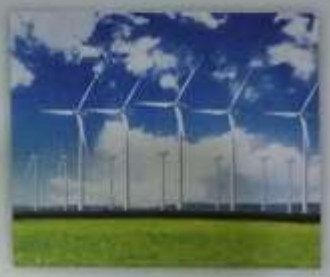

1.

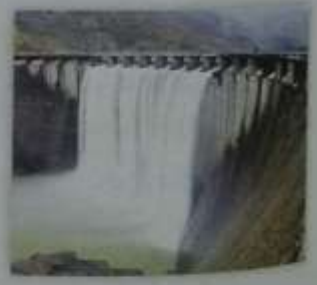

In this process, wind is used to generate electricity.

   wind energy

2.

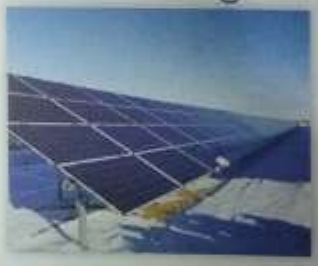

It harnesses the power of flowing water to generate electricity.

   hydroelectric energy

3. It converts light and heat from the sun into electricity.

   Solar power

Help Box

a. solar power b. wind energy c. hydroelectric energy

Do You Know?

Fossil fuels are being burned faster than they are formed.

Review Sheet – 1

Tick (✓) the correct options.

Let Us Revise

1. **What is the capital city of Telangana?**
   Panaji ☐ Bengaluru ☐ Hyderabad ☑
2. **What is the name of the 14th Prime Minister of India?**
   Rajiv Gandhi ☐ V. P. Singh ☐ Narendra Modi ☑
3. **Who is the author of the book, Malgudi Days?**
   R. K. Narayan ☑ Ved Vyasa ☐ Sage Valmiki ☐
4. **Who among the following is a renowned santoor player?**
   Pandit Shivkumar Sharma ☑ Hariprasad Chaurasia ☐
   Pandit Ravi Shankar ☐

Let Us Find Out

1. **What is the capital city of Sikkim?**
   Gangtok ☑ Dehradun ☐ Chandigarh ☐
2. **Which Prime Minister of India had the longest tenure?**
   Rajiv Gandhi ☐ Jawaharlal Nehru ☑ Indira Gandhi ☐
3. **Who is the author of Wings of Fire?**
   Anita Desai ☐ A. P. J. Abdul Kalam ☑ Amitav Ghosh ☐
4. **Which of the following is a wind instrument?**
   sarod ☐ shehnai ☑ tabla ☐

Value-based Question: (Discuss)

Reading is a good habit. How can you help your friend to build this good habit?

HARI VIDYA BHAWAN

CHAPTER – 2 (Numbers)
MATHEMATICS (Worksheet – 6)
Class – 3rd

Date: 23-04-2021

Instructions:

- **Please note from now onwards all worksheet should be completed in notebook of respective subjects.**
- **These worksheets will be considered as your periodic test, marks will be given on completion else you will have to appear for pen paper test once the school reopens.**
- **Read every topic which will be given in worksheet of the chapter from your course book.**
- **All the students must purchase course book as it will enable you to understand the chapter.**
- **Watch the video of Chapter – 2 in the next curriculum app.**
- **All queries regarding worksheet shall be resolved from 8:00am to 3:00pm.**
- **Watch the video related to numbers beyond 999 from given link https://youtu.be/m5-NSMMLDeE.**

Q1. Addition and subtraction:

(a)
$$\begin{array}{r} 4\ 5\ 6\ 7 \\ +\ 9\ 0\ 8 \\ \hline 5\ 4\ 7\ 5 \end{array}$$

(b)
$$\begin{array}{r} 6\ 0\ 0\ 4 \\ +\ 8\ 7\ 9 \\ \hline 6\ 8\ 8\ 3 \end{array}$$

(c)
$$\begin{array}{r} 9\ 8\ 3\ 0 \\ -\ 9\ 7\ 6 \\ \hline 8\ 8\ 5\ 4 \end{array}$$

(d)
$$\begin{array}{r} 8\ 9\ 5\ 2 \\ -\ 3\ 9\ 7\ 9 \\ \hline 4\ 9\ 7\ 3 \end{array}$$

Q2. Write the numbers that come between the following set of numbers:

(a) 1,080 and 1,110

1,080	1,081	1,082	1,083	1,084	1,085	1,086	1,087	1,088	1,089
1,090	1,091	1,092	1,093	1,094	1,095	1,096	1,097	1,098	1,099
1,100	1,101	1,102	1,103	1,104	1,105	1,106	1,107	1,108	1,109
1,110									

(b) 1,965 and 2,015

1965	1966	1967	1968	1969	1970	1971	1972	1973	1974
1975	1976	1977	1978	1979	1980	1981	1982	1983	1984
1985	1986	1987	1988	1989	1990	1991	1992	1993	1994
1995	1996	1997	1998	1999	2000	2001	2002	2003	2004
2005	2006	2007	2008	2009	2010	2011	2012	2013	2014

2015									

Q3. Place a comma at the appropriate place in the given numbers:

(i) 2345 = 2,345
(ii) 5309 = 5,309
(iii) 6789 = 6,789
(iv) 9810 = 9,810
(v) 4777 = 4,777

Q4. Write the numbers that come before, between or after the given numbers:

(a) 2,019 , 2,020
(b) 2,576 , 2,577 , 2,578
(c) 6,665 , 6,666
(d) 9,996 , 9,997 , 9,998

Q5. Observe each sequence and write next four numbers:

2,133	**2,135**	**2,137**	**2,139**	**2,141**	**2,143**	**2,145**
3,256	**3,356**	**3,456**	**3,556**	**3,656**	**3,756**	**3,856**

Q6. Write the following numbers in words:

(a) 7,623

Seven thousand six hundred twenty-three.

(b) 1,010

One thousand ten.

(c) 3,008

Three thousand eight.

(d) 5,740

Five thousand seven hundred forty.

Q7. Match the following :

Column A	Column B

(i) 2345	(a) 3,762 (ii)
(ii) 3762	(b) 3,450 (iv)
(iii) 5309	(c) 2,345 (i)
(iv) 3450	(d) 5,309 (iii)

Q8. Fill in the blanks:

(a) 3 thousand = 30 hundreds = 300 tens.
(b) 5 thousand = 50 hundreds = 500 tens.
(c) 7 thousand = 70 hundreds = 700 tens.

Q9. Gautam has some red and some green balls. The number of green balls is one more than the number of red balls. He has 999 red balls. How many green balls does he have?

Ans.

Number of red balls = 999
Number of green balls = 999 + 1
Total balls = 1,000

Q10. Swati wants to use base 10 blocks to show the number 4,725. She has 5 blocks, 5 flats, 100 rods and 100 units.Then the most suitable option that she can use to show the number of base 10 blocks.

Options: (a) 4blocks, 72 rods and 5 units (b) 4 blocks, 5 flats, 22rods and 5 units
(c) 4 blocks, 7 flats, 2 rods and 5 units.

Answer:

Option (c) 4 blocks, 7 flats, 2 rods and 5 units

Hari Vidya Bhawan

CLASS-4

Sub EVS

Chapter -02 (HEALTHY TEETH)

Date – 23/04/21

Work sheet-5

Instructions:-

* Please note from now onwards all worksheet should be
completed in Notebook of respective subjects.

* These worksheet will be considered as your periodic
test,
marks will be given on computation else you will have to
appear for pen paper test ones the school reopen.

* Read every topic which will be given in worksheet of the chapter from your course book.

* All students must purchase course book as it will

enable you to understand the chapter.

All queries regarding worksheet shall be resolved

from 8 a.m. to 3pm.

* Watch the video of ch-2 from next curriculum

app.

Page no – 17

Q.1 How are canines helpful to us ?

Ans. Canines help in tearing the food into pieces.

Q.2 State one difference between premolars and molars.

Ans. **Premolars:-**

1.) They are placed next to the canines broad and flat in shape.

2.) They help in chewing food and work like a nutcracker.

Molars :-

1)They are present behind the premolars, are wider and bigger than the molars.

2)They help in grinding the food and make it easy to swallow.

Q.3

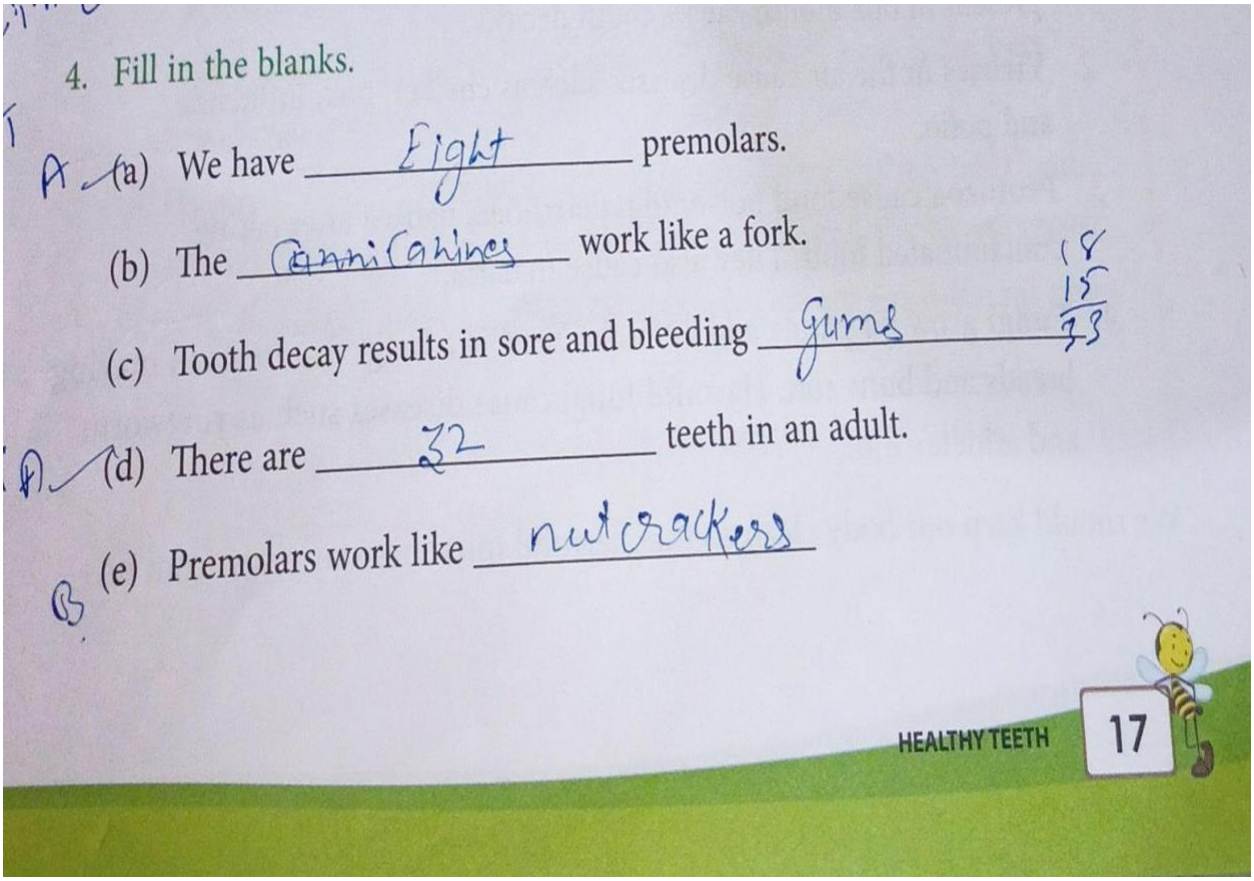

If you do not remove plaque .It can lead to the formation of tartar on teeth. what is tarter.?

And. Tarter : It is a deposit that is formed when plaque hardens on the tooth.

4. Fill in the blanks.

(a) We have Eight premolars.

(b) The Canines work like a fork.

(c) Tooth decay results in sore and bleeding Gums

(d) There are 32 teeth in an adult.

(e) Premolars work like nutcrackers

Page no -19

Q.1 Name any four diseases caused by microbes.

Ans. The four diseases caused by microbes are tuberculosis, Chickenpox, diarrhoea, ringworm.

2. Tick (✓) the correct statements and cross (✗) the incorrect ones.

(a) Fungi cause diseases such as ringworm and athlete's foot. ✓

(b) All kinds of bacteria are harmful. ✗

(c) Yeast makes breads and buns soft. ✓

(d) Viruses cause diseases such as typhoid and tuberculosis. ✗

HARI VIDYA BHAWAN

Subject – G.K (Worksheet – 3)

Class - IV

Unit - 2

The Asiatic Nations

Other Countries

Date : 23/04/2021

General Instructions :

- **Please note from now onwards all worksheet should be completed in notebook of respective subjects.**
- **Do this work in your Gk book.**
- **These worksheets will be considered as your periodic test, marks will be given on completion else you will have to appear for pen paper test once the school reopens.**
- **Read every topic which will be given in worksheet of the chapter from your course book.**
- **All the students must purchase course book as it will enable you to understand the chapter.**
- **All queries regarding worksheet shall be resolved from 8:00am to 3:00pm**

9. Flora and Fauna

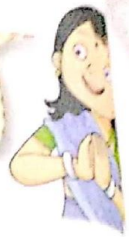

Do you like animals? Have you ever been to a jungle safari? Asia has some of the most diverse and unique wildlife species. Let us read about them.

Complete the names of animals from India and other Asian countries.

1.

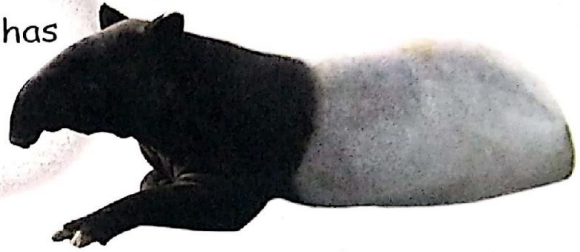

It looks like an ant eater and has a distinctive snout.

   MA_L_A_Y_A_N_ TA_P_I_R_

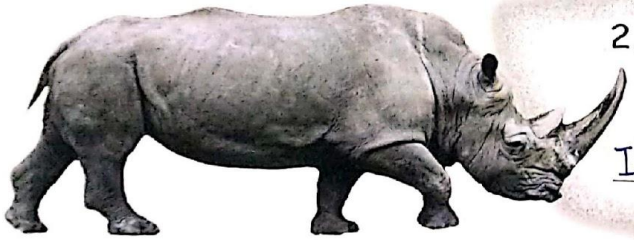

2. It has a single horn. India and Nepal are countries where it is found.

   _I_N_D_I_A_N_ R_H_ _I_NOC_E_ROS

3.

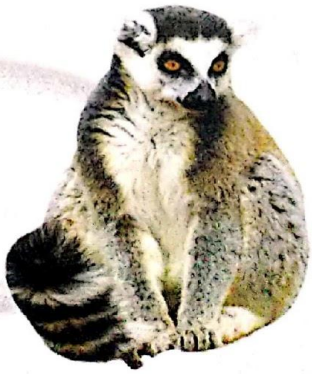

It lives in tree hollows, crevices and branches. Its eyes are round and owl like, and the head round, with tiny ears.

   S_L_O_W_ LO_R_I_S_

4.

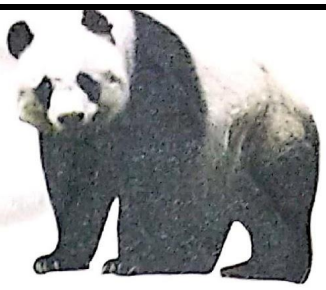

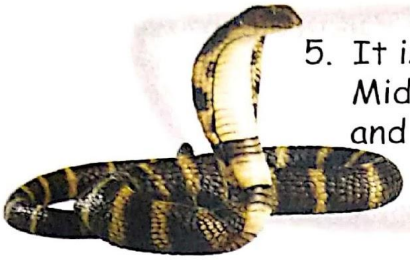

It has thick and woolly fur coat that is black and white. It lives in China.

GIANT PANDA

5. It is a venomous snake native to the Middle East, India, China, Bangladesh and Indonesia.

COBRA

6.

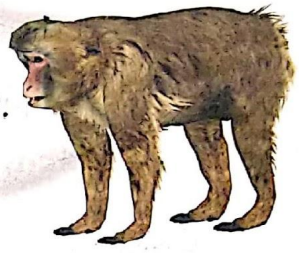

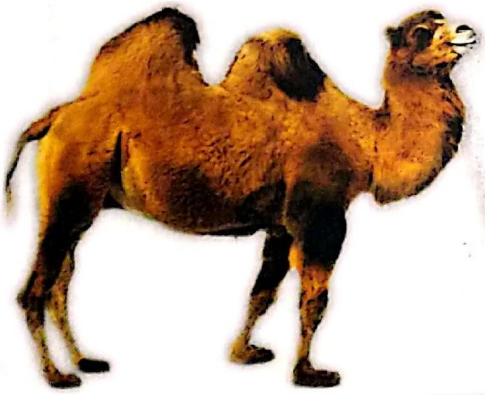

Also called the snow monkey, it is native to Japan in Honshu, Shikoku and Kyushu islands.

MACAQUE

7. It has two humps and is native to the deserts of southern Mongolia, China and Kazakhstan.

BACTRIAN CAMEL

8.

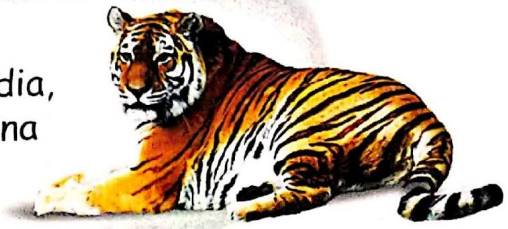

Its body colour is orange with black stripes. It is found in India, Bangladesh, Nepal, Bhutan, China and Myanmar.

BENGAL TIGER

10. Art in Asia

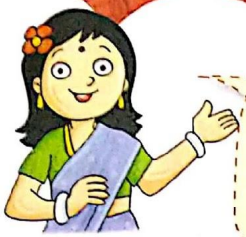

Have you ever made a rangoli outside your home? Rangoli is a form of sand painting decoration made of finely ground white powder and colours. On this page we will read about some examples of eastern art.

Write the names of the art from the East.

1. Ancient "cord pattern" pottery produced by Japan's first Stone Age culture Jomon pottery
2. Japanese art of paper folding known as Zhezhi in China Origami
3. A common visual device in Buddhist art that represents the ideal universe Mandala
4. Bhutanese art that is rich in bronze Kham-so
5. Japanese woodcuts that were fashionable during the Edo culture Ukiyo-e
6. Stone carvings seen in street corners and courtyards of Kathmandu Chaityas
7. Asia's oldest known cave art in Indonesia Sulawesi cave art
8. An exotic Philippine art form characterized by an illusion of three-dimensional space kut kut

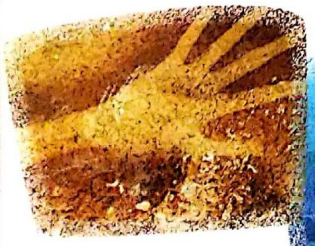

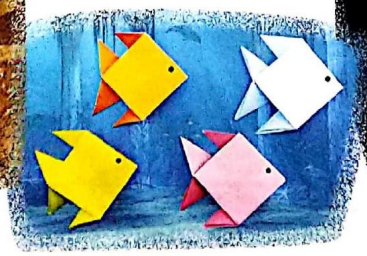

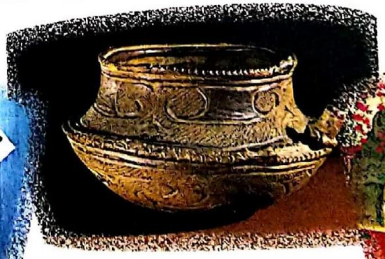

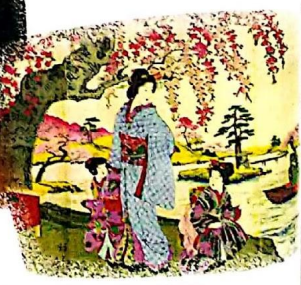

Help Box

a. Kham-so b. Ukiyo-e c. Origami d. Kutkut
e. Jomon pottery f. Chaityas g. Sulawesi cave art h. Mandala

PM Publishers Pvt. Ltd.

Review Sheet – 1

A. Tick the correct option.

1. Naga hills are in _____ India.
   - north ☐
   - south ☐
   - west ☐
   - east ☑
2. Wings of Fire has been written by
   - A.P.J. Abdul Kalam ☑
   - Jawaharlal Nehru ☐
   - Mahatma Gandhi ☐
   - Bal Gangadhar Tilak ☐
3. Celestial mountains in China refer to
   - Yangtze ☐
   - Himalayas ☐
   - Rub' al Khali ☐
   - Tien Shan ☑
4. Bengaluru is in
   - Karnataka ☑
   - Maharashtra ☐
   - Haryana ☐
   - Uttarakhand ☐
5. Large Japanese drums struck with sticks are called
   - t'rung ☐
   - taiko ☑
   - nafiri ☐
   - shehnai ☐

B. Fill in the blanks.

1. Mumbai is the capital of Maharashtra.
2. The national game of Afghanistan is Buzakshi.
3. Lake Baikal is in Russia.
4. Sindbad is a part of the Arabian Nights.
5. Bactrian camel has two humps.
6. Bhutanese art that is rich in bronze is called kham-so.

C. Identify the pictures.

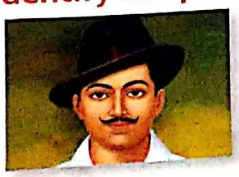

1. Bhagat Singh

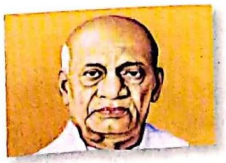

2. Sardar vallabhbhai Patel

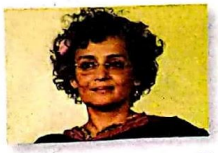

3. Arundhati Roy

Hari Vidya Bhawan

(Worksheet - 4)
Subject- English
Class- V
Chapter - 2
Little White dog

Date : 23.04.2021
General Instructions :

- **Please note from now onwards all worksheet should be completed in notebook of respective subjects.**
- **These worksheets will be considered as your periodic test, marks will be given on completion else you will have to appear for pen paper test once the school reopens.**
- **Read every topic which will be given in worksheet of the chapter from your course book.**
- **All the students must purchase course book as it will enable you to understand the chapter.**
- **Watch the video of Chapter - 2, Reading Junction in the next curriculum app.**
- **All queries regarding worksheet shall be resolved from 8:00am to 3:00pm.**

The Little White Dog
Reading Junction

Little white dog with the meek brown eyes,
Tell me the boon that you most prize.
Would a juicy bone meet your heart's desire?
Or a cosy rug by a blazing fire?
Or a sudden race with a truant cat?
Or a gentle word? Or a friendly pat?
Is that ball you have always near
The dearest of all the things held dear?
Or is the home you left behind
The dream of bliss to your doggish mind?

But the little white dog just shook his head
As if “None of these are best,” he said.
A boy's clear whistle soon came from the street
Ah! There's a wag of the tail and a twinkle of feet,
And the little white dog did not even say,
“Excuse me, ma’am,” as he scampered away;
But I’m sure as can be, his greatest joy
Is just to trot behind that little boy.

- May Ellis Nicholas

Get Going

A. Let us find the answers from the poem.

1. What are the some of the things the poet offers the dog?
2. Match the nouns and the adjectives.

(a) Meek.	pat
(b) Blazing	bone
(c) Truant	eyes
(d) Worn - out.	fire
(e) Brown	ball
(f) Sudden	eyes
(g) Friendly	rug
(h) gentle	cat
(i) Juicy	race
(j) cosy	word

B. Let us read between the lines.

1. Who says: "None of these are best" and "Excuse me, ma'am" ?
2. Why did the dog start wagging his tail when he heard the boy's whistle?
3. Write meaning of these words.

(a) Meek	(f) bliss
(b) Boon	(g) wag
(c) Prize.	(h) twinkle
(d) Blazing	(i) scampered away
(e) Truant	(j) trot

C. Let us go beyond the poem.
Imagine that you are whistling as you are walking down the road, and a dog comes up to you wagging it's tail. What would you do? How would you react?

Answers

A.

Ans 1. The poet offers the little white dog many things such as juicy bone, a cosy rug, a race with a cat, a friendly pat ,a ball etc.

Ans 2.

(a) Meek	eyes
(b) Blazing.	fire
(c) Truant	cat
(d) Worn - out	ball
(e) Brown	eyes
(f) Sudden	race
(g) Friendly	pat
(h) gentle	word
(i) Juicy	bone
(J) cosy.	rug

B.

Ans 1. The poet says these things.

Ans 2. The boy was probably the dog's owner. So, when it heard the whistle, it immediately scampered away to meet him.

Ans 3.

(a) gentle, mild.
(b) wish.
(c) something you desire a lot.
(d) very hot.
(e) stray
(f) happiness.
(g) move to and fro

(h) quick movement
(i) ran away very fast
(j) walk by skipping on diagonal
pair of legs

C. If I were down the road, and a dog comes up to me, with it's tail wagging, I'll feel very happy.

Note :

- **Do this work in neat and clean handwriting.**
- **Do 15 minutes reading daily.**

HARI VIDYA BHAWAN

CHAPTER – 2 (Four Operations Together)
MATHEMATICS (Worksheet – 6)
Class – 5th

Date: 23-04-2021

Instructions:

- **Please note from now onwards all worksheet should be completed in notebook of respective subjects.**
- **These worksheets will be considered as your periodic test, marks will be given on completion else you will have to appear for pen paper test once the school reopens.**
- **Read every topic which will be given in worksheet of the chapter from your course book.**
- **All the students must purchase course book as it will enable you to understand the chapter.**
- **Watch the video of Chapter – 2 in the next curriculum app.**
- **All queries regarding worksheet shall be resolved from 8:00am to 3:00pm.**

Q1. Add the numbers:

(a) 2,54,672 + 24,897 = 2,79,569 (b) 35,87,982 + 4,75,953 = 40,63,935
(c) 6,23,45,809 + 10,89,247 + 12,577 = 6,34,47,633

(d) 1,12,345 + 13,02,008 + 80,789 = 14,95,142

Q2. Subtract the numbers:

(a) 28,72,954 – 8,72,489 = 20,00,465 (b) 7,75,84,926 – 4,62,48,692 = 3,13,36,234
(c) 5,38,20,003 – 19,34,508 = 5,18,85,495 (d) 98,22,762 – 1,83,456 = 96,22,762

Q3. What should be added to 5,32,45,891 to get 5,89,44,603 ?

Answer. 56,98,712

Q4. What should be subtracted from 8,85,69,471 to get 8,33,32,484 ?

Answer. 52,36,987

Q5. Find the sum of the largest 8-digit number and the smallest 7-digit number.

Answer. 9,99,99,999 + 10,00,000 = 10,09,99,999

Q6. Word problems related to addition and subtraction:

(a) Mr. Suri collects Rs. 59,99,999 as funds for a trust. He spends Rs. 42,00,121 to build a hospital and Rs. 1,78,645 to buy equipment for the hospital. What amount is he left with?

Solu : Total amount = 59,99,999
Spend to build hospital = 42,00,121
Purchase equipment = 1,78,645
Total amount spend = 42,00,121 + 1,78,645 = 43,78,766
Amount left = 59,99,999 – 43,78,766 = 16,21,233

(b) Light travels at a speed of 29,97,92,458 meters per second. If a ray of light has already travelled 10,19,99,798 meters, how much distance is left for it to travel in that second?

Solu : Speed of light (per sec) = 29,97,92,458
Already travelled = 10,19,99,798
Distance left = 29,97,92,458 – 10,19,99,798 = 19,77,92,660m

(c) A biscuit factory places an order for 10,34,567 kg of flour in a month. Out of this, 3,47,98,000 g is corn flour, 7,89,24,000 g is maize flour, 16,54,10,000 g is oat flour and the remaining is whole wheat flour. How much wheat flour does the biscuit factory order?

Solu : Total flour = 10,34,567 kg
Corn flour = 3,47,98,000g **Convert into (kg) = 3,47,98,000 ÷ 1000 = 34,798kg**
Maize flour = 7,89,24,000g **Convert into (kg) = 7,89,24,000 ÷ 1000 = 78,924kg**
Oat flour = 16,54,10,000g **Convert into (kg) = 16,54,10,000 ÷ 1000 = 1,65,410kg**
Total = 34,798 + 78,924 + 1,65,410 = 2,79,133
Wheat flour = 10,34,567 – 2,79,133 = 7,55,434kg

Q7. Complete the table:

Number 1	Number 2	Number 1 + Number 2
2,34,56,908	45,67,123	2,80,24,031
7,89,90,012	1,10,66,222	9,00,56,234
12,34,88,633	3,45,12,231	8,89,76,402