HARI VIDYA BHAWAN

WORKSHEET -20 (21.04.2020)

CLASS – NURSERY

SUBJECT – MATHS

*NOTE- This worksheet can be done in any rough notebook or any other notebook available at home.

Q1.Oral counting 1 to 10 (Recite Loudly)

Tens	Ones
0	1
0	2
0	3
0	4
0	5
0	6
0	7
0	8
0	9
1	0

Q2.

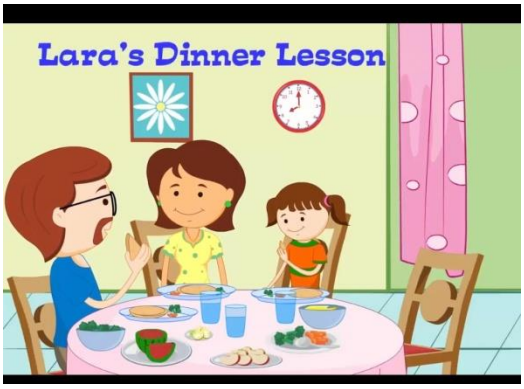

Let's learn about circle shape (Watch video "Lara's dinner" from Pearson app)

Shapes–Circle

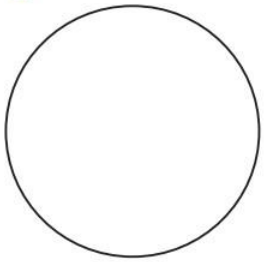

This is a **circle**.

Examples

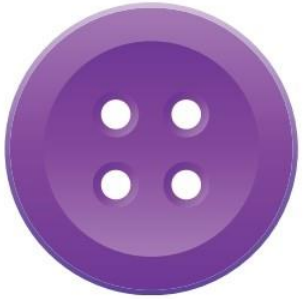

button

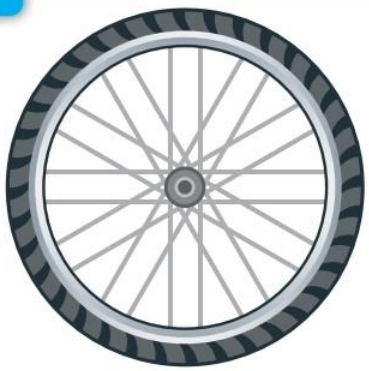

wheel

Activity

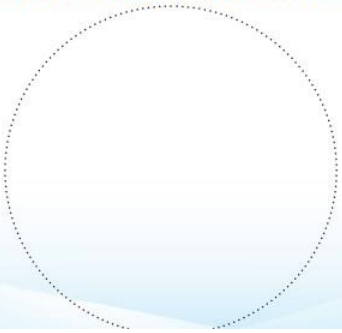

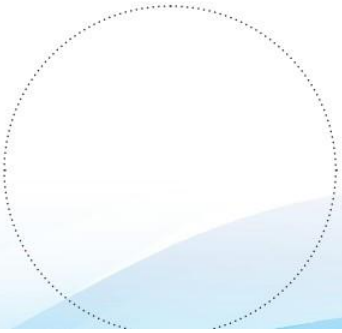

Trace and colour the circles.

HARI VIDYA BHAWAN

WORKSHEET -1 (21.04.2020)

CLASS – NURSERY

SUBJECT– S.K.

*NOTE- This worksheet can be done in any rough notebook or any other notebook available at home.

*This subject in nursery class is only for oral there will be no written paper of s.k.

ALL ABOUT ME

A. Are you a boy or a girl? Circle the correct picture.

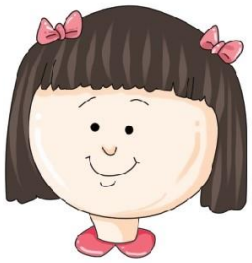

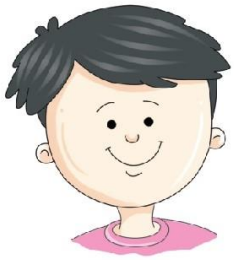

B. How old are you? Colour the same number of balloons.

C. Draw or paste pictures of your favourite—

toy

food

HARI VIDYA BHAWAN

CLASS- KG

SUBJECT- ENGLISH WORKSHEET

CHAPTER- 1 OUR ALPHABETS

DATE: 21/04/2020

Q1)

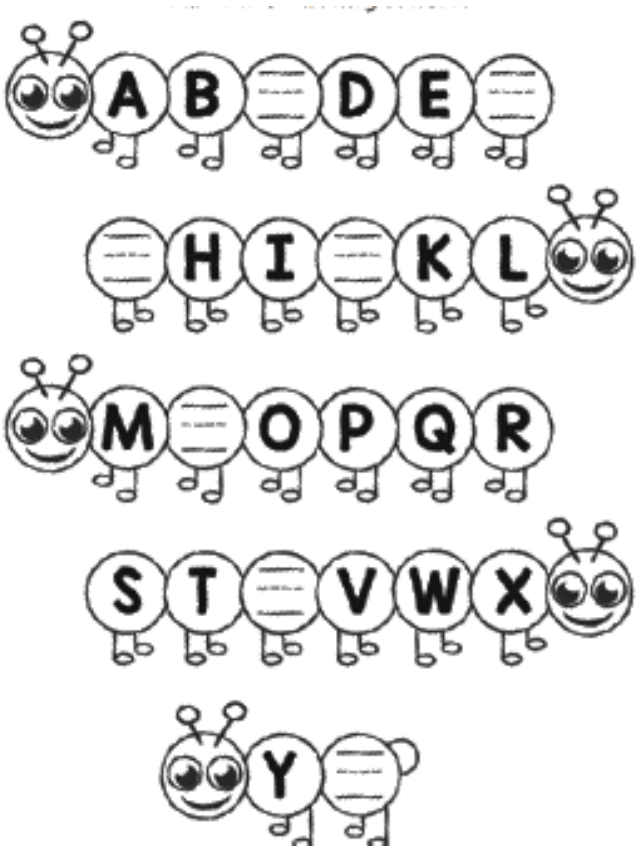

FILL THE MISSING ALPHABETS IN THIS CATERPILLAR.

Q2) FILL THE VOWELS 'op' and 'og' IN THE BLANKS.

M_____ C_____

L_____ D_____

T_____ J_____

F_____ Fr_____

Cr_____ P_____.

Q3) READ A LOUD AND LEARN THIS RHYME:

I Love the Way

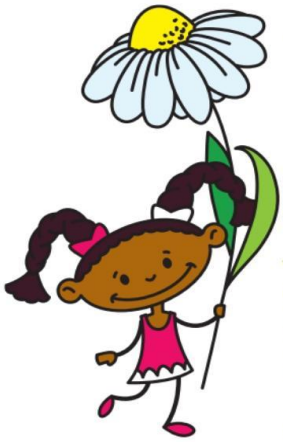

I love the way I eat my breakfast,
Eat my breakfast, eat my breakfast.

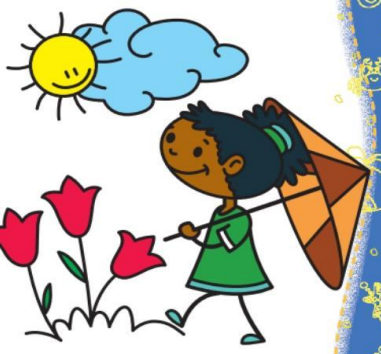

I love the way I go to school,
Go to school, go to school.

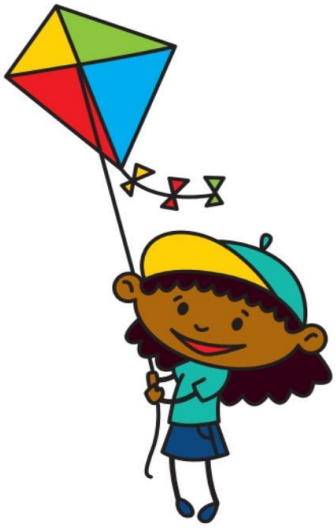

I love the way I play with a ball,
Play with a ball, play with a ball.

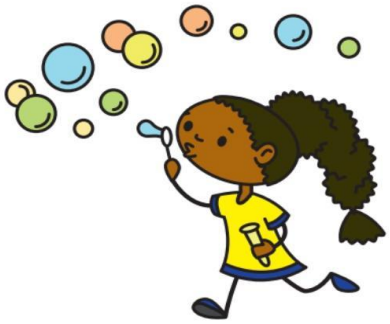

I love the way I dance for all,
Dance for all, dance for all.

HARI VIDYA BHAWAN

CLASS-KG

SUBJECT- MATHS WORKSHEET

CHAPTER-3 NUMBERS 11 TO 20

DATE:21/04/2020

Q1)

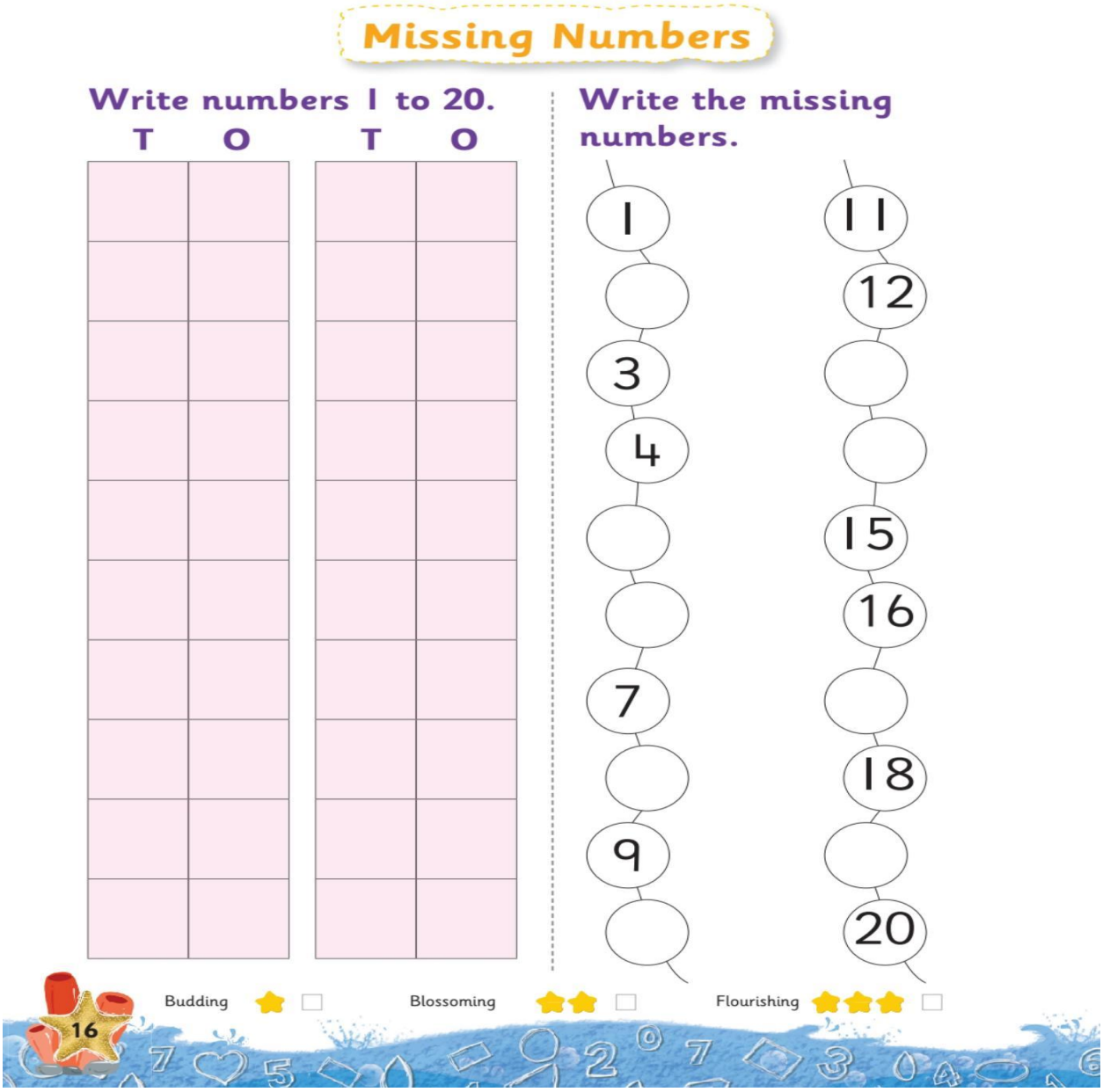

These following question's are from course book.

Missing Numbers

Write numbers 1 to 20.

T	O	T	O

Write the missing numbers.

1, ___, 3, 4, ___, ___, 7, ___, 9, ___

11, 12, ___, ___, 15, 16, ___, 18, ___, 20

Budding ☐ Blossoming ☐ Flourishing ☐

Backward Counting

Count backwards and write 20 to 11.

20

Count backwards and write 10 to 1.

10

Extension Activities

- The easiest way to introduce reverse counting is by using fingers. Ask learners to hold up their hands. Ask them to put one finger down as you start counting backward.

INTRODUCTION WITH NUMBER NAMES, FIRSTLY TRACE IT AND THE WRITE IT.

Number Names

Count, trace and write.

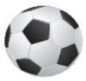	1	one	
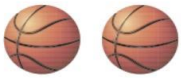	2	two	
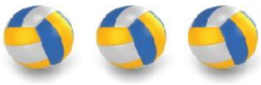	3	three	
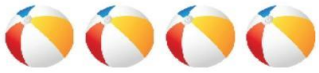	4	four	
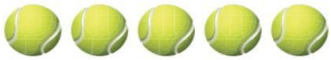	5	five	

Draw the given number of flowers and write the number names.

3	5

NOTE: WORKSHEETS ARE DONE IN COURSEBOOKS OR IN ROUGH OR IN FAIR NOTEBOOKS..... STAY SAFE AT HOME 🙏😊

HARI VIDYA BHAWAN

WORKSHEET-3

CLASS-1

SUBJECT-ENGLISH

CH-1 (Mili's Scrapbook)

DATE-21-4-2020

NOTE:DO THIS WORK IN ANY NOTEBOOK

Q-1 (C.R.W) Write five lines about My self.

Q-2. Recite poem –" The Finger Family"

Q-3. Vocabulary- Mother, Father. (ONLY FOR READING)

Q-4. Match the following with what Mili's family love to do-

	Column A	**Column B**
a.	Mili	Loves to paint
b.	Mili's mother	Loves to sing and dance
c.	Mili's father	Loves gardening
d.	Grandfather	Loves to read books
e.	Grandmother	Loves to bake cakes

Q-5.

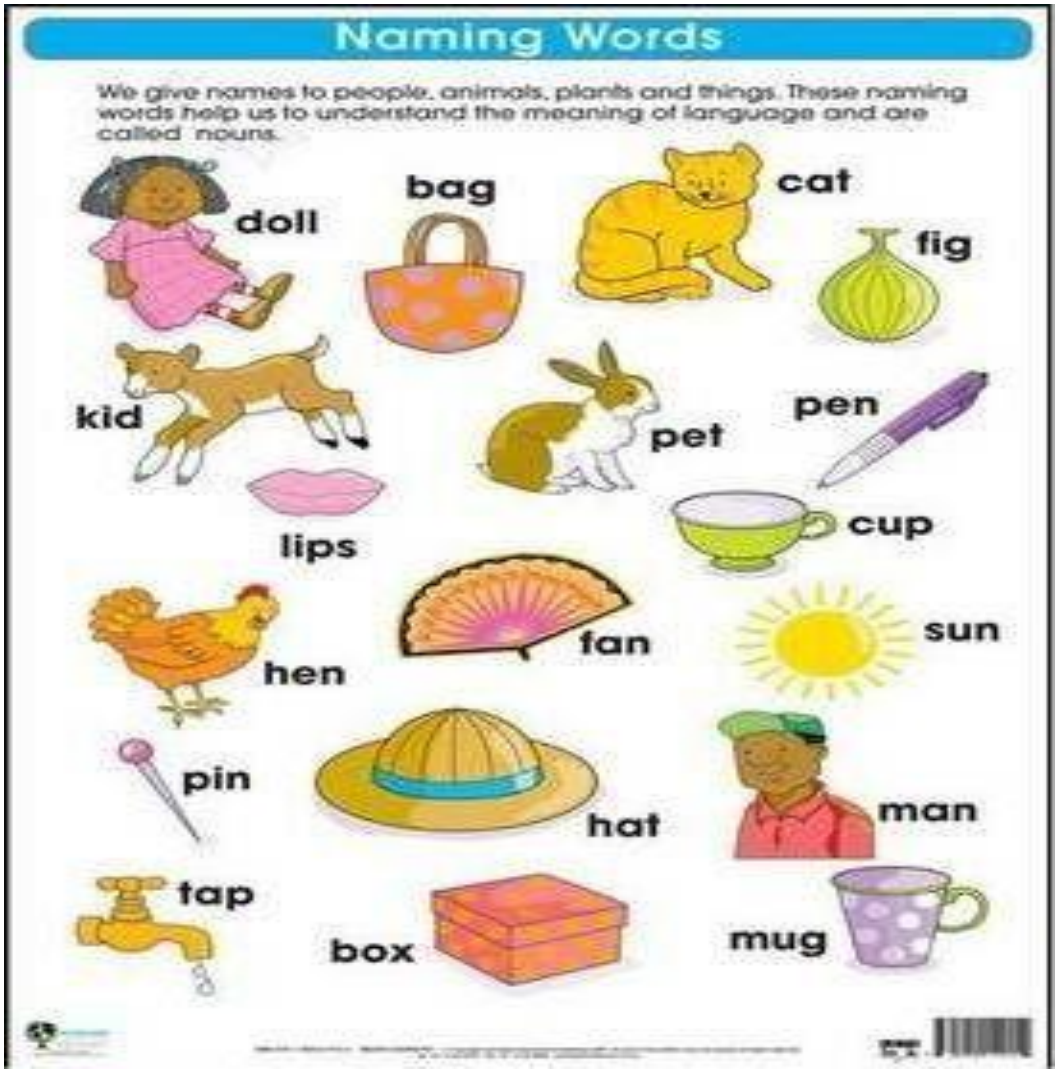

– What is noun?

Noun is a word use to indicate person, thing, place or idea or we can say noun is refer to specific person, place, thing.

Example- Ram is good boy-(Ram is person so the noun is Ram)

ii. The Taj Mahal is very beautiful. (Noun is Taj Mahal)

- These are some more examples of nouns.

HARI VIDYA BHAWAN

WORKSHEET-3

CLASS-I

SUBJECT – MATHS

CH-2 NUMBERS

DATE-21-4-2020

NOTE: DO THIS WORK IN ANY NOTEBOOK

Q-1. Revise number name 1 to 10.

Q-2. Counting 1 to 100.(ORAL)

Q-3. Write and learn backward counting 10 to 1.

Q-4. Addition of one digit number-

a.	b.	c.	d.
2	4	0	1
+ 3	+ 0	+ 3	+ 1

Q-4. Count the pictures and write :-

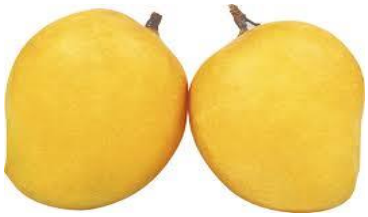

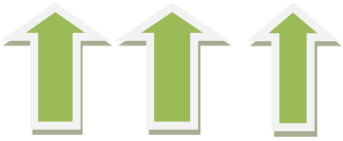

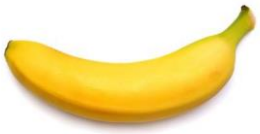

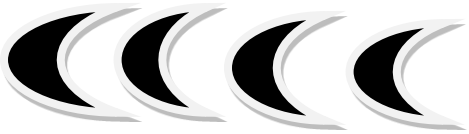

Q-5. Match the following with pictures according to numbers-

i. Two

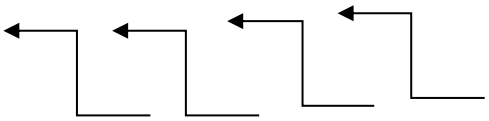

ii. Three

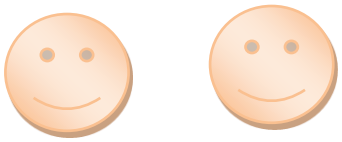

iii. One

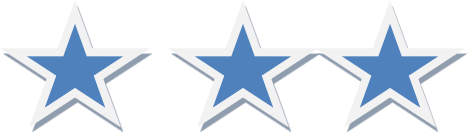

iv.

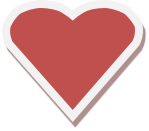

Four

Q-6. Learn and write table of 2.

HARI VIDYA BHAWAN

CLASS-II

SUBJECT- ENGLISH

TEST-PAPER-2

CHAPTER-1(Emily Makes Friends)

DATE:21-04-2020

Instruction:- (i)You can do this test-paper in any old and new copy.

(ii) This test-paper is based on previous worksheets.

Q1) Rearrange the letters and name them.

(a) Alsi - ---------
(b) Yha- ---------
(c) Etpa - ---------
(d) Ekca - ---------
(e) Oraid - ---------
(f) Nitpa - ---------

Q2) Answer the following questions

(a) Who said this and to whom ?

(i)I love to play in the blue sky. ----------

(ii) I live and play in water. ----------

(b)What does Finny ask Emily to do to be her friend?

Q3) Write the opposite of the given words.

(a) Hot. - ---------

(b) Old. - ---------

(c) Big. - ---------

(d) Fast. - -------

(e) Up. - -------

HARI VIDYA BHAWAN

Worksheet-7

CLASS-2

SUB-MATHS

CH-1 SHAPES,LINES AND SHADOWS

DATE:-21-04-2020

General Instructions:-

(i) You can do the test paper in any notebook .
(ii) Before solving the worksheets please go through the video of related chapter.

Q.1 Match the following from column A to the shapes in column B

Column A.	**Column B**
1) When a flat face of cone is traced we get a	Rectangle
2) When the face of a cube is traced we get a.	Circle
3) When any of the flat faces of a cuboid is traced we get a.	Square

Q.2 Fill in the blanks.

a) A flat shape with four sides, two long, two short, opposite sides being equal is a _____.
b)A flat shape with four equal sides is a _____.
c)A flat shape with three sides, and three corners is a _____.
d)A flat shape with no sides, and no corners is a _____.
e) The opposite corners of a square or rectangle are joined by line called _____.

Practice Time

Q.3 write ordinal numbers from 1 to 5.

Q.4 Revise counting 1 to 100.

Q.5 Revise tables of 2 & 3.

HARI VIDYA BHAWAN

Subject-English

Class-III

Chapter-1 Playtime

TEST PAPER-2

Date- 21-4-20

GENERAL INSTRUCTIONS:

*You can do this work in copy.

*Be honest while giving test paper.

Q1.Write the meaning of the following words:

a) Sweeten- b) Galoshes-

c) Attic- d) Great-

Q2.Write the plurals of the following:

a) Dog- b) Curry-

c) Knife- d) Bench-

Q3.Write the irregular plurals:

a) Tooth- b) Ox-

c) Foot- d) Sheep-

Q4.Unjumbled the words:

a) HAIRC- b) NAF-

c) ROOD- d) PNELIC-

Q5.Write five words using suffix (-ed).

Note: • You can recheck the answer from the previous worksheet.

- Do a loud reading of chapter -1.

HARI VIDYA BHAWAN

CHAPTER – 2 (Numbers)
MATHEMATICS (Worksheet -3)
Class – 3rd

Date: 21-04-2020

Instructions:

- You can do this work in any notebook.
- Before start your worksheet watch the video of chapter 2 given in next curriculum app.
- For understanding the place value watch the video by given link https://youtu.be/GHIAxF90bBU

Q1. Write the numbers in expanded form and word form also:

(a) 1,329
(b) 2,426
(c) 4,908
(d) 3,720

Q2. Write the place value of 6 in given numbers:

(a) 2,647
(b) 6,938
(c) 2,256
(d) 4,326

Q3. Write the given numbers in standard form:

(a) 6000 + 40
(b) Three thousand one hundred nine.
(c) Six thousand four hundred seventy-six.
(d) 7000 + 70 + 7

Q4. Write the place value and face value of the given numbers:

Number	Place value	Face value
(a) 3,118		
(b) 5,330		
(c) 7,058		
(d) 9,909		
(e) 4,008		

Q5. Multiplication and division:

Multiply	**Divide**
3 4 8 **x 7 8**	**678 ÷ 15**

Hari Vidya Bhawan

Subject- English (Worksheet - 1)
Class- IV
Chapter - 2
The First Tooth

Date : 21.04.2020

General instructions:

- **You can do the work in any copy.**
- **Before doing the work, please go through the video on Next Curriculum app.(Go through the Reading junction)**

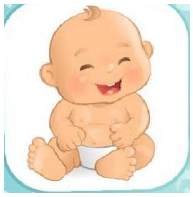

The First Tooth

Reading Junction

Through the house what busy joy,
Just because the **infant** boy
Has a tiny new tooth to show!
I have got a double row,
All as white, and all as small;
Yet no one cares for mine at all.

He can say but a few half words,
Yet, those sounds are favoured
To all the words that I can say
In the longest summer day.

He cannot walk, yet if he put
With **mimic motion** out his foot,
As if he thought he were walking,
It's prized more than my best dancing.

Get going

A. Let us find the answers from the poem.

1. Match each stanza of the poem to what it describes.

Stanza	Description
1	the baby's movement
2	the baby's appearance
3	the baby's speech

2. List the differences between the baby boy and the older child.
3. Write the meaning of these words.
   (a) Infant -
   (b) Mimic -
   (c) Motion -

B. Let us read between the lines.

1. What do these lines mean?
   "I have got a double row,
   All as white, and all as small;
   Yet no one cares for mine at all."

2. Explain the meaning of these phrases.

(a) double row
(b) Mimic motion

Note :. Do 1 page writing daily.

- Do loud reading of chapter - 2 at home.

Creative writing

- Write five lines on topic ' My best friend'.

Answers

A.

Ans 1.

Stanza	Description
1	the baby's appearance
2	the baby's speech
3	the baby's movement

Ans 2.

Baby boy	Older boy
One tooth	Two rows of teeth
Can say only a half word	Can say many words and sentences
Mimic walking by standing out his legs	Can walk and dance

Ans 3. **(a) Infant - a child between the ages of about four to eight**
(b) Mimic - copy
(c) Motion - movement

B.
And 1. The whole family is excited at the single tooth of the small child. And the poet is sad because no one cares for him. He feels that he has a double row of small teeth but he is neglected by the elders in the family.

Ans 2. (a) Two row, one on top and one below
(b) To stretch a leg as if taking a step

HARI VIDYA BHAWAN
CLASS-4
SUBJECT – MATHEMATICS
Ch-2 ADDITION AND SUBTRACTION
WORKSHEET No.1

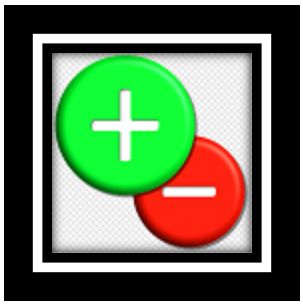

Date: 21-04-2020

Instructions:

- You can do this work in any notebook.
- Before doing your worksheet watch the video given in your chapter in next curriculum app .

JUMP START

1. A Clothing store has put its items on sale.

(a)

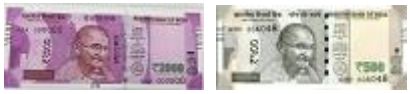

Rahul reads the banner outside the stores and goes into check some clothes for himself. He buys a pair of trousers and 3 shirts. He gives

to the shopkeeper.

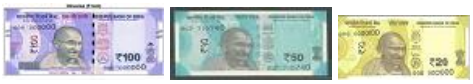

The shopkeeper returns

Is the amount returned by the shopkeeper correct?

If not, how much supposed to return?_____

(b) Simran buys 3 ladies' suits, while Aliya buys 4 shirts and a pair of trousers. Who pays more money and how much more?_____

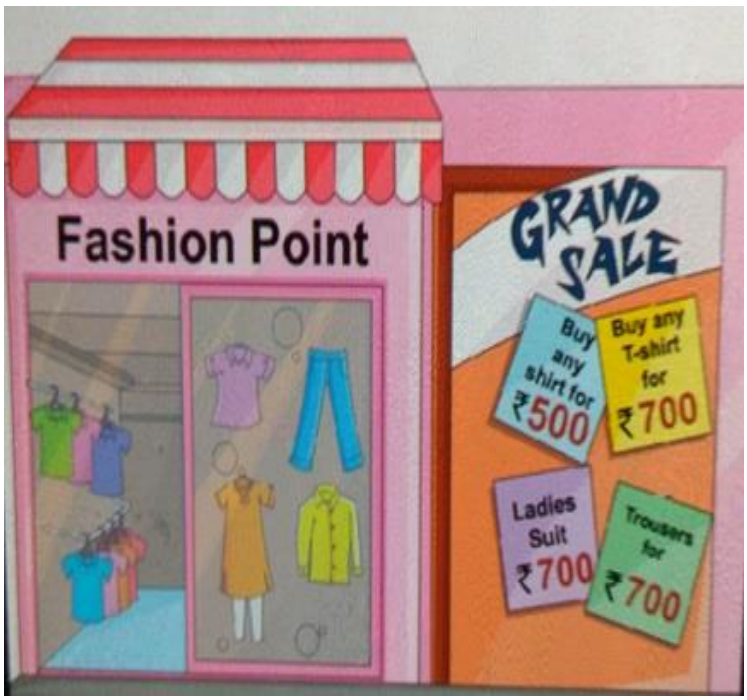

Add the given numbers :-

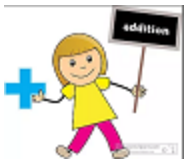

(a) 100 + 234 =
(b) 333 + 627 =
(c) 567 + 204 =
(d) 606 +000 =

ADDITION OF LARGE NUMBERS:-

Add the given numbers:-

(a) 5465 + 2134 =
(b) 81725 +15432 =
(c) 31264 + 24578 =
(d) 413274 + 24562 =

Fill the missing numbers:-

(a) __3___26 + 10531 = 93957 (4 and 8)

(b) 7__3___8___ + 2563 ___2 = 979569 (7,8,2 and 1)

ANSWERS FOR SELF – CHECKING WILL BE UPLOADED NEXT DAY.

STAY SAFE STAY HOME

Hari Vidya Bhawan

Subject- English (Worksheet - 1)
Class- V
Chapter - 2
The Little White Dog

Date : 21.4.20

General instructions:

- **You can do the work in any copy.**
- **Before doing the work, please go through the video on Next Curriculum app.(Go through the Reading junction)**

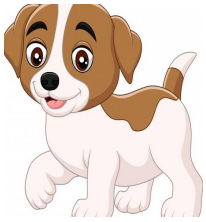

The Little White Dog

Reading Junction

Little white dog with the **meek** brown eyes,
Tell me the **boon** that you most **prize**.
Would a juicy bone meet your heart's desire?
Or a cosy rug by a **blazing** fire?
Or a sudden race with a **truant** cat?
Or a gentle word? Or a friendly pat?

Is that ball you have always near
The dearest of all the things held dear?
Or is the home you left behind
The dream of **bliss** to your doggish mind?
But the little white dog just shook his head
As if "None of these are best," he said.

A boy's **clear** whistle soon came from the street
Ah! There's a **wag** of the tail and a **twinkle** of feet,
And the little white dog did not even say,
"Excuse me, ma'am," as he **scampered away**;
But I'm sure as can be, his greatest joy
Is just to **trot** behind that little boy.

- May Ellis Nicholas

Get Going

A. Let us find the answers from the poem.

1. What are the some of the things the poet offers the dog?
2. Match the nouns and the adjectives.

(a) Meek	pat
(b) Blazing	bone
(c) Truant	eyes
(d) Worn - out	fire
(e) Brown	ball
(f) Sudden	eyes
(g) Friendly	rug
(h) gentle	cat
(i) Juicy	race
(j) cosy	word

B. Let us read between the lines.

1. Who says: "None of these are best" and "Excuse me, ma'am" ?
2. Why did the dog start wagging his tail when he heard the boy's whistle?
3. Write meaning of these words.

(a) Meek	(f) bliss
(b) Boon	(g) wag
(c) Prize	(h) twinkle
(d) Blazing	(i) scampered away
(e) Truant	(j) trot

C. Let us go beyond the poem.

Imagine that you are whistling as you are walking down the road, and a dog comes up to you wagging it's tail. What would you do? How would you react?

Note :. Do 1 page writing daily.

- **Do loud reading of chapter - 2 at home.**

<u>Creative writing</u>

- **Write five lines on topic ' My best friend '**

Answers

A.

Ans 1. The poet offers the little white dog many things such as juicy bone, a cosy rug, a race with a cat, a friendly pat ,a ball etc.

Ans 2.

(a) Meek	eyes
(b) Blazing	fire
(c) Truant	cat
(d) Worn - out	ball
(e) Brown	eyes
(f) Sudden	race

(g) Friendly pat
(h) gentle word
(i) Juicy bone
(J) cosy rug

B.

Ans 1. The poet says these things.

Ans 2. The boy was probably the dog's owner. So, when it heard the whistle, it immediately scampered away to meet him.

Ans 3. (a) gentle, mild.
(b) wish.
(c) something you desire a lot.
(d) very hot.
(e) stray
(f) happiness.
(g) move to and fro
(h) quick movement
(i) ran away very fast
(j) walk by skipping on diagonal pair of legs

C. If I were down the road, and a dog comes up to me, with it's tail wagging, I'll feel very happy. I'll pet the dog and give it some biscuits if I can.

HARI VIDYA BHAWAN

CHAPTER – 2 (Four Operations Together)
MATHEMATICS (Worksheet -2)
Class – 5th

Date: 21-04-2020

Instructions:

- You can do this work in any notebook.
- Before start your worksheet watch the video of chapter 2 given in next curriculum app.

Q1. Word problems related to addition and subtraction:

(a) Mr. Suri collects Rs. 59,99,999 as funds for a trust. He spends Rs. 42,00,121 to build a hospital and Rs. 1,78,645 to buy equipment for the hospital. What amount is he left with?

(b) Light travels at a speed of 29,97,92,458 meters per second. If a ray of light has already travelled 10,19,99,798 meters, how much distance is left for it to travel in that second?

(c) A biscuit factory places an order for 10,34,567 kg of flour in a month. Out of this, 3,47,98,000 g is corn flour, 7,89,24,000 g is maize flour, 16,54,10,000 g is oat flour and the remaining is whole wheat flour. How much wheat flour does the biscuit factory order?

Q2. Complete the table:

Number 1	Number 2	Number 1 + Number 2
2,34,56,908	45,67,123	
7,89,90,012		9,00,56,234
	3,45,12,231	8,89,76,402

Q3. Revise the table of 2 to 15 and learn and write the table of 16 to 18.

Stay Home & Stay Safe.