HARI VIDYA BHAWAN

Class – VI

Subject : Mathematics

Chapter 3: Playing with Numbers

Worksheet – 13 **Date: 18/05/2021**

INSTRUCTIONS :

***Please note from now onwards all worksheets should be completed in the notebook of respective subjects.**

These worksheets will be considered as your periodic test. Marks will be given on completion else you will have to appear for a pen-paper test once the school reopens.

***Read every topic which will be given in worksheet of the chapter from your coursebook.**
***All the students must purchase course books as it will enable you to understand the chapter.**

***All queries regarding worksheets shall be resolved from 8:00 am - 3:00 pm**

***Kindly download active app which is must for your effective learning.**

Solve in Maths Rehearse (pearson) -Playing with Numbers - worksheet level - 6

1. Find the HCF of the following numbers :

(a) 18, 48

(b) 30, 42

(c) 18, 60

(d) 27, 63

(e) 36, 84

_____

_____

_____

_____

_____

2. What is the HCF of two consecutive

(a) numbers?

(b) even numbers?

(c) odd numbers?

_____

_____

_____

_____

_____

HARI VIDYA BHAWAN

CLASS – 6th

SOCIAL SCIENCE

WORKSHEET – 13

DATE: 18/05/2021

General Instructions: -

1. Please note from now onwards all worksheets should be completed in notebook of respective subject.
2. These worksheets will be considered as your periodic test. Marks will be given on completion else you will have to appear for pen paper test once the school reopens.
3. Read every topic which will be given in worksheet of the chapter from your course book.
4. All the students must purchase course books as it will enable you to understand the chapter.
5. All queries regarding worksheets shall be resolved from 8:00 a.m. to 3:00p.m.
6. See video 1.3.3 on active app and read chapter 3 of history from social science course book for this worksheet as it will help you to understand the topic.
7. Kindly download active app which is must for your effective learning.
8. You need to do this worksheet in notebook 2.

HISTORY

CHAPTER – 3

From Hunters to Farmers

Que 1. Fill in the blanks:

1. Humans began producing crops through long _____ and with human _____.

2. Domestication of plants and animals led to the emergence of village communities based on a _____ life.

3. _____ people made crude and unshaped tools.

4. _____ people began domesticating animals and producing plants.

Que 2. Match the columns:

Column A	Column B
1. Chirand	a. Turkey
2. Mehrgarh	b. Brahmaputra valley
3. Catal Huyuk	c. Bihar
4. Hallur	d. Baluchistan
5. Daojali Hading	e. Andhra Pradesh

Que 3. Answer the following questions:

1. List two animals that were domesticated during the Neolithic Age.

_____.

2. Name the earliest agricultural settlements in the Indian subcontinent.

_____.

3. Name two village settlements found in the Kashmir region that belong to the Neolithic Age.

_____.

4. Bring out the differences between the Palaeolithic and Neolithic ages. Mention at least five distinguishing features of each.

_____
_____
_____.

HARI VIDYA BHAWAN

Class – VII

Subject : Mathematics

Chapter 3: Data Handling

Worksheet – 13 **Date: 18/05/2021**

INSTRUCTIONS :

***Please note from now onwards all worksheets should be completed in the notebook of respective subjects.**

These worksheets will be considered as your periodic test. Marks will be given on completion else you will have to appear for a pen-paper test once the school reopens.

***Read every topic which will be given in worksheet of the chapter from your coursebook.**
***All the students must purchase course books as it will enable you to understand the chapter.**

***All queries regarding worksheets shall be resolved from 8:00 am - 3:00 pm**

***Kindly download active app which is must for your effective learning.**

Solve in Maths Rehearse (pearson) - Data Handling worksheet level -6

1. Tell whether the following is certain to happen, impossible, can happen but not certain.

(i) You are older today than yesterday.

(ii) A tossed coin will land heads up.

(iii) A die when tossed shall land up with 8 on top.

(iv) The next traffic light seen will be green.

(v) Tomorrow will be a cloudy day.

_____

_____

_____

_____

_____

_____

2. There are 6 marbles in a box with numbers from 1 to 6 marked on each of them.

(i) What is the probability of drawing a marble with number 2?

_____

_____

_____

_____

_____

_____

(ii) What is the probability of drawing a marble with number 5?

_____

_____

_____

_____

_____

_____

3. A coin is flipped to decide which team starts the game. What is the probability that your team will start?

_____

_____

_____

_____

_____

_____

HARI VIDYA BHAWAN

CLASS – 7th

SOCIAL SCIENCE

WORKSHEET 13

DATE: 18/05/2021

General Instructions: -

1. Please note from now onwards all worksheets should be completed in notebook of respective subjects.
2. These worksheets will be considered as your periodic test. Marks will be given on completion else you will have to appear for pen paper test once the school reopens.
3. Read every topic which will be given in worksheet of the chapter from your course book.
4. All the students must purchase course books as it will enable you to understand the chapter.
5. All queries regarding worksheets shall be resolved from 8:00am to 3:00pm.
6. See videos on active app (1.2.3) and read the chapter as it will help you to understand the topic.
7. You need to do this worksheet in notebook 2.

History

CHAPTER – 2

Emergence of New Kingdoms [700-1200CE]

Q A. Fill in the blanks.

1. Administrative officials who were granted land by the rulers were known as _____.
2. The _____ were the most prominent among the Rajput kingdoms that emerged during the early medieval period.
3. The Pratihara dynasty flourished the most under the rule of _____ and his successor _____.
4. In _____ Mahmud Ghazni attacked, looted and demolished the _____.
5. _____ defeated the Cheras and seized _____.

Q B. Write true or false:

1. Prithviraj Raso was written by Chand Bardai. _____
2. Devapala built the famous mahavihara at Vikramsila near Bhagalpur. _____
3. Nagabhatta I, the Rashtrakuta king, defended western India from the Arab incursions from Sindh to Rajasthan. _____
4. The First Battle of Tarain was fought in 1191 CE between Prithviraj Chauhan and Mohammad Ghori. _____

5. The Tripartite struggle was a conflict between the Palas, Rashtrakutas and Gurjara-Pratiharas for gaining control over the fertile Indus Valley. _____

Q C. Answer the following questions:

1. What are brahmadevayas?

_____.

2. Which ruler built the Kailash Temple at Ellora?

_____.

3. How many times did Mahmud Ghazni invade India? What was his aim?

_____

_____

_____.

HARI VIDYA BHAWAN

Class – VIII

Subject : Mathematics

Chapter 3: Understanding Quadrilaterals

Worksheet – 13 **Date: 18/05/2021**

INSTRUCTIONS :

***Please note from now onwards all worksheets should be completed in the notebook of respective subjects.**

These worksheets will be considered as your periodic test. Marks will be given on completion else you will have to appear for a pen-paper test once the school reopens.

***Read every topic which will be given in worksheet of the chapter from your coursebook.**
***All the students must purchase course books as it will enable you to understand the chapter.**

***All queries regarding worksheets shall be resolved from 8:00 am - 3:00 pm**

***Kindly download active app which is must for your effective learning.**

<u>Solve in Maths Rehearse (pearson)</u> - Understanding Quadrilaterals worksheet level - 3

1.

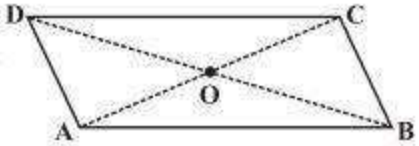

Given a parallelogram ABCD. Complete each statement along with the definition or property used.

(i) AD = …… (ii) ∠DCB = ……

(iii) OC = …… (iv) m ∠DAB + m ∠CDA = ……

_____

_____

_____

_____

_____

_____

2. Consider the following parallelograms. Find the values of the unknown x, y, z

(i)

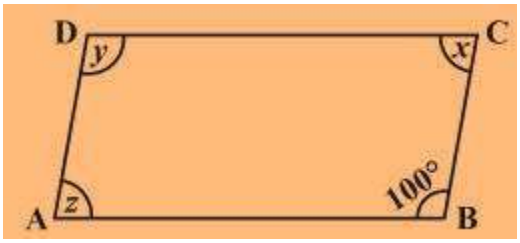

(ii)

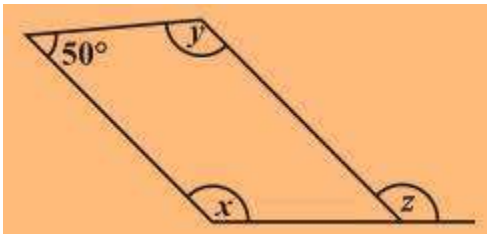

HARI VIDYA BHAWAN
CLASS – 8th
SOCIAL SCIENCE
WORKSHEET –13

DATE: 18/05/2021

General Instructions: -

1. Please note from now onwards all worksheets should be completed in notebook of respective subject.
2. These worksheets will be considered as your periodic test. Marks will be given on completion else you will have to appear for pen paper test once the school reopens.
3. Read every topic which will be given in worksheet of the chapter from your course book.
4. All the students must purchase course books as it will enable you to understand the chapter.
5. All queries regarding worksheets shall be resolved from 8:00 a.m. to 3:00p.m.
6. See video 1.2.3 on active app and read chapter 2 of history from social science course book for this worksheet as it will help you to understand the topic.
7. Kindly download active app which is must for your effective learning.
8. You need to do this worksheet in notebook 2.

HISTORY
CHAPTER – 2
Colonial Rule in India

Que 1. Fill in the blanks:

1. The Marathas started fighting with each other for power after the death of _____.

2. The Carnatic Wars destroyed _____ dreams in India.

3. The British constructed Fort William in Calcutta and Fort St George in _____.

4. Mughal Emperor _____ permitted the British to carry out trade without paying custom duties.

5. After the Battle of Plassey, the English received zamindari rights for _____.

Que 2. Match the columns:

Column A	Column B
1. Tipu Sultan	a. Lord Dalhousie
2. Sir Thomas Roe	b. Battle of Buxar
3. Diwani of Bengal, Bihar and Odisha	c. Mysore
4. Annexation of Awadh	d. 1600

5. English East India Company	e. Factory at Surat

Que 3. Answer the following questions:

1. Who introduce the Subsidiary Alliance?

_____.

2. What happened during the Anglo-Maratha Wars that overturned the luck of the British?

_____

_____

_____.