HARI VIDYA BHAWAN

CLASS :- Nursery

SUBJECT :- ENGLISH

TOPIC – LETTER - D

WORKSHEET :- 9

Date :- 17th May 21 / Day :- Monday

Instructions :-

- **Please note from now onwards all worksheet should be completed in notebook of respective subject.**
- **These worksheet will be considered as your periodic test, mark will be given on completion else you will have to appear for pen paper test ones the school reopens.**
- **Read every topic which will be given in worksheet of the chapter from your course book.**
- **All the students must pue course books as it will enable you to understand the chapter.**
- **All queries regarding worksheet shall be resolved from 8:00 am to 1:30 pm.**
- **Watch the video of Topic – Letter - C given in Pearson App.**

ACTIVITY TIME

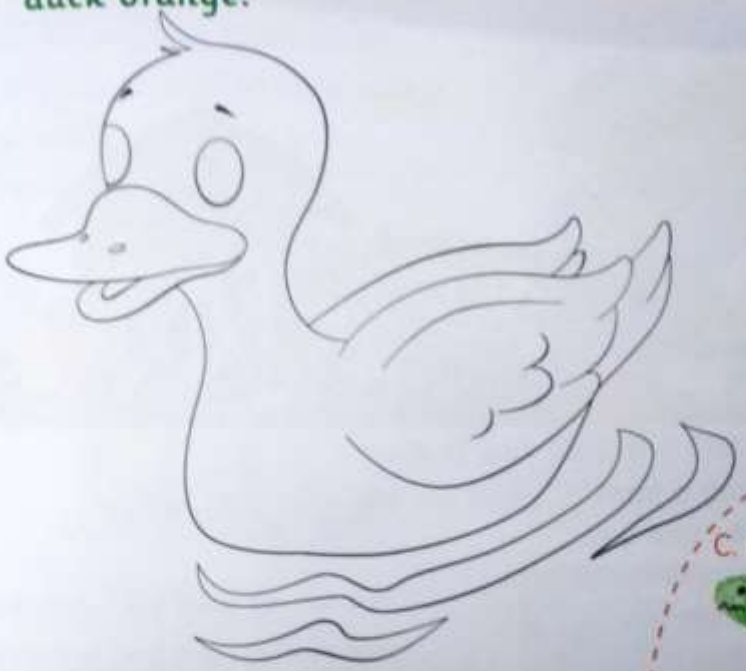

A. Spread some glue on the duck. Then tear and paste tissue paper on it. Colour the beak of the duck orange.

B. Colour the boxes with b and the boxes with d.

b	d	d
b	d	b

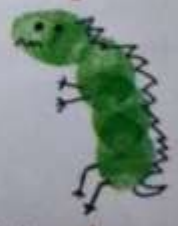

C. Try This Out!

Make a dinosaur using your fingerprints.

LEARNING TIME

Q 2

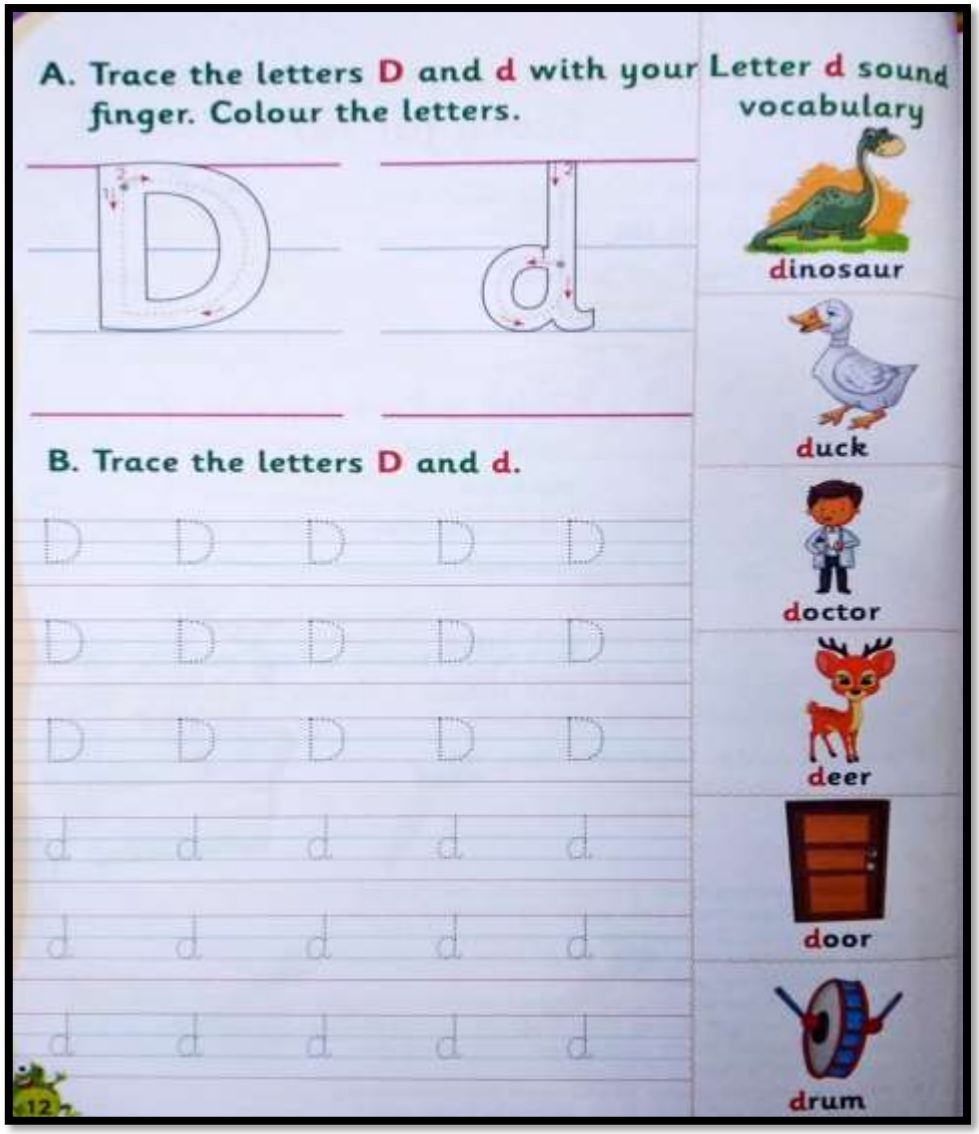

:- Write a page of capital and small letters ‘Aa ,Bb and Cc . (Do it in your English notebook)

HARI VIDYA BHAWAN

CLASS :-K.G.

SUBJECT :- ENGLISH

TOPIC :-SHORT VOWEL 'a' & 'e'

WORKSHEET – 9

Date :- 17th May 21 / Day :- Monday

Instructions :-

- **Please note from now onwards all worksheet should be completed in notebook of respective subject.**
- **These worksheet will be considered as your periodic test, mark will be given on completion else you will have to appear for pen paper test ones the school reopens.**
- **Read every topic which will be given in worksheet of the chapter from your course book.**
- **All the students must purchase course books as it will enable you to understand the chapter.**
- **All queries regarding worksheet shall be resolved from 8:00 am to 1:30 pm.**
- **Watch the video of Topic – SHORT VOWEL 'a' and 'e' given in Pearson App.**

FUN TIME

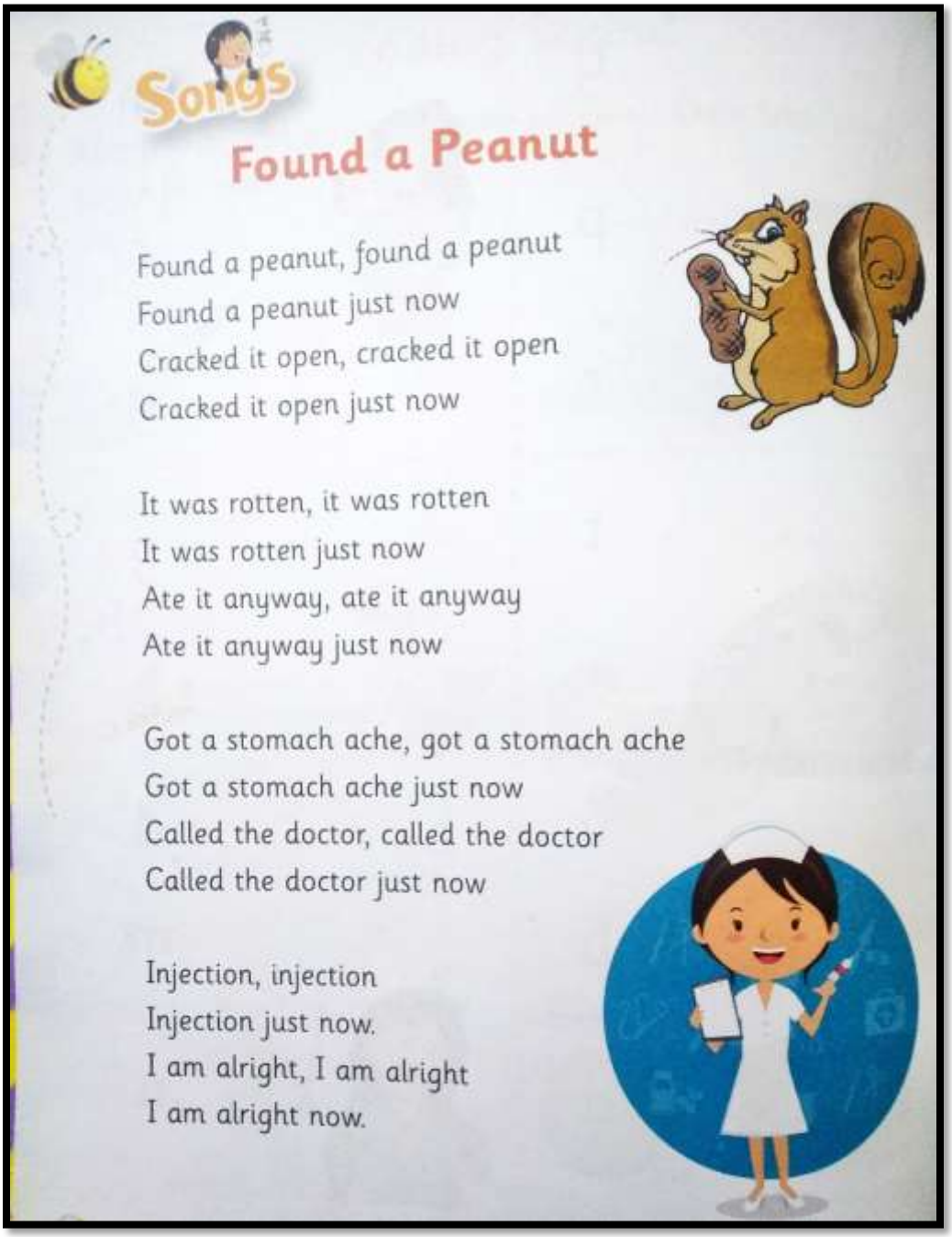

Songs

Found a Peanut

Found a peanut, found a peanut
Found a peanut just now
Cracked it open, cracked it open
Cracked it open just now

It was rotten, it was rotten
It was rotten just now
Ate it anyway, ate it anyway
Ate it anyway just now

Got a stomach ache, got a stomach ache
Got a stomach ache just now
Called the doctor, called the doctor
Called the doctor just now

Injection, injection
Injection just now.
I am alright, I am alright
I am alright now.

LEARNING TIME

Q 1 :- Write capital and small letters Aa to Zz.

Q 2 :- Write 10 words on 'a' & 'e' vowel sound.

' a '	' e '
bat	Hen
rat	den
mat	ram
man	men
fan	pet
pan	net
bag	wed
tag	bed

jam	web
tap	red

Q 3 :- Rhyming words

1. rat – bat , mat.

2. wet – pet , net.

3. map – nap , tap.

4. fan – van , pan.

5. wed – bed , red.

NOTE - Do this work in your Notebook .

HARI VIDYA BHAWAN

CLASS -I

SUBJECT – ENGLISH

WORKSHEET – 13

CHAPTER – 3 MY SCHOOL

Date – 17.05.21

 # Instructions:-

*** Please note from now onwards all worksheet should be completed in Notebook of respective subjects.**

*** These worksheet will be considered as your periodic test, marks will be given on computation else you will have to appear for pen paper test ones the school reopen.**

*** Read every topic which will be given in worksheet of the chapter from your course book.**

*** All students must purchase course book as it will enable you to understand the chapter.**

*** All queries regarding worksheet shall be resolved from 8:00 a.m. to 3:00 p.m.**

*** Watch the video of chapter 3 given in the Next Curriculum App.**

MY SCHOOL

Q1. Choose the correct preposition to complete the sentences.

1. 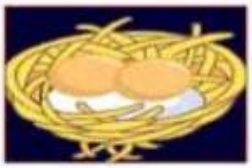

The egg is _____ the nest.
(in, on, under)

2. 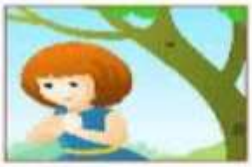

The girl is _____ the tree.
(in, on, under)

3. 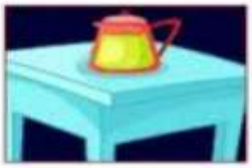

A jug is _____ the table.
(in, on, under)

4. 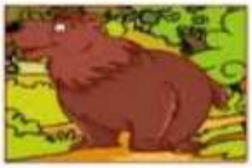

A bear is _____ the jungle.
(in, on, under)

5. 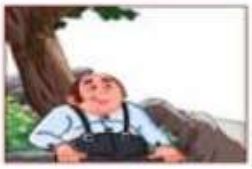

Man is sitting _____ a tree.
(in, on, under)

6. 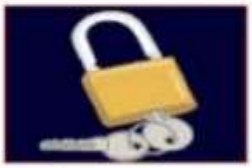

A key is _____ a lock.
(in, on, under)

Ans- 1. In 2.under 3. On 4. In 5. Under 6.Under

Q2. Underline the time of action in these sentence.

A) Father is going to Mumbai on Saturday.

B)The delivery boy brings the parcels in the afternoon.

C) I go for music class in the morning .

D)Krish was playing on a Monkey bar in the afternoon

हरी विद्या भवन

कक्षा-1

वर्कशीट 7

विषय- हिंदी

पुनरावृति पाठ 2 ,3

दिनांक:17.05.21

कार्यपत्रक के निर्देश-

1.अब से सभी संबंधित विषयों की वर्कशीट नोटबुक में पूरा करना अनिवार्य है

2.यह वर्कशीट आपके periodic test के रूप में जानी जाएगी, इसके पूरे होने पर ही आपको अंक दिए जाएंगे अन्यथा स्कूल खुलने पर आपको पेन पेपर टेस्ट देना होगा ।

3.हर विषय को पढ़े जो आपके पाठ्यक्रम की पुस्तक के अध्याय की वर्कशीट में दिया जाएगा ।

4.सभी छात्रों को पाठ्यक्रम के पुस्तक खरीदनी चाहिए क्योंकि यह आपको अध्याय को समझने में सक्षम होगी।

5.Next Curriculum एप्लीकेशन का वीडियो देखें।

वर्कशीट से संबंधित सभी प्रश्नों को सुबह 8.00 बजे से अपराहन 3.00 बजे तक हल किया जायेगा ।

पुनरावृति

प्र1. किन किन जानवरों का घर ज़मीन के अंदर होता है?

उत्तर. चूहा , सांप, केंचुआ , खरगोश आदि ।

प्र2. किन किन जानवरों का घर पानी होता है ?

उत्तर . मछली , सांप , ऑक्टोपस , दरियाई घोड़ा आदि।

प्र2.अगर हमारे पास रहने के लिए घर न होते तो हमें क्या क्या परेशानियां होतीं?

उ - अगर हमारे पास रहने के लिए घर ना होते तो हम खुद को आंधी बारिश और जंगली जानवरों से बचा नहीं पाते।

HARI VIDYA BHAWAN

WORKSHEET- 7

CLASS- 2

SUBJECT- COMPUTER

CHAPTER-3

DATE- 17/05/21

INSTRUCTIONS:

- **Please note from now onwards all worksheets should be completed in notebook of respective subjects.**
- **These worksheets will be considered as your periodic test mark will be given on computation else you will have to appear for pen paper test once the school reopen.**
- **Read every topic which will be given in worksheet of the chapter from course book.**
- **All student must purchase course book as it will enable you to understand the chapter.**
- **All queries regarding worksheets shall be resolved from 8:00 am to 1:30pm.**

E. APPLICATION BASED QUESTION:

Rashmi wants to know how a man is still better Then a computer. Give one argument to prove her The same.

Ans- A man can take decision on his own.

ACTIVITY SECTION

1.

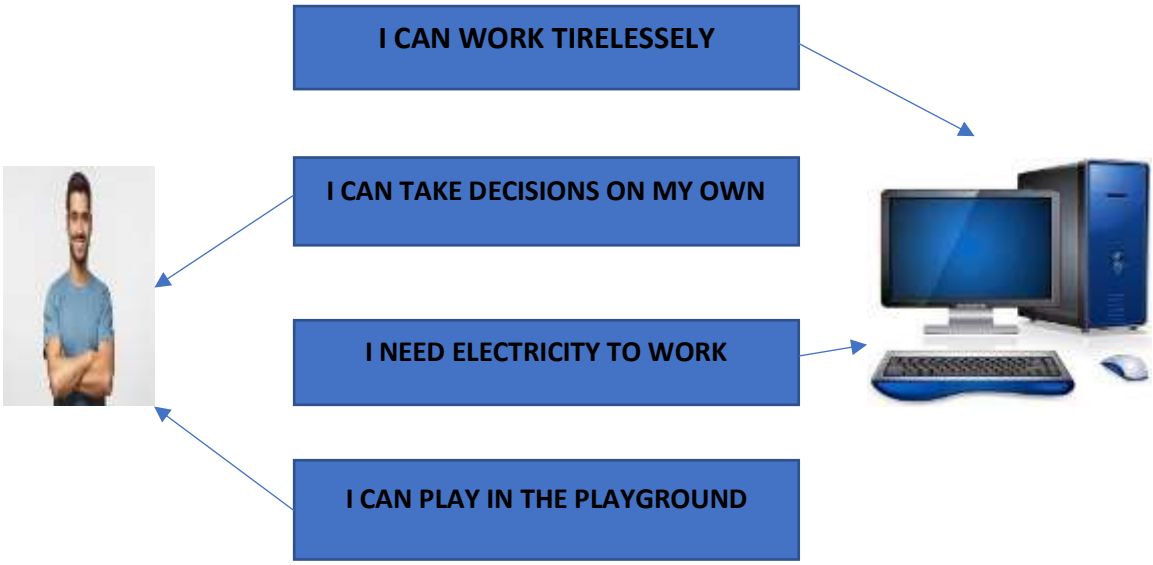

Match the text boxes with the picture of a man or a computer.

2. Visit your computer room. Stand in front of your computer. Do not give any instruction. Does the computer work?

   Ans. NO

HARI VIDYA BHAWAN

CLASS :-2nd

SUBJECT :-VALUE EDUCATION

TOPIC :- TEAMWORK

WORKSHEET – 7(REVISION)

Date :- 17th MAY 21 / Day :- Monday

Instructions :-

- **Please note from now onwards all worksheet should be completed in notebook of respective subject.**
- **These worksheet will be considered as your periodic test, mark will be given on completion else you will have to appear for pen paper test ones the school reopens.**
- **Read every topic which will be given in worksheet of the chapter from your course book.**
- **All the students must purchase course books as it will enable you to understand the chapter.**

All queries regarding worksheet shall be resolved from 8:00 am to 1:30

ANSWER THE FOLLOWING QUESTIONS:-

Q-1 Why did the donkey decided to leave the farmhouse?

Ans-

Q-2 Why didn't the master of the dog need him anymore?

Ans-

Q-3 Why was the rooster scared?

Ans-

Q-4 How did the four friends plan to scare the robbers away?

Ans-

HARI VIDYA BHAWAN

CLASS – 3

SUBJECT – ENGLISH

WORKSHEET – 13

CHAPTER – 3 The White Rabbit

- **Do this work in your BOOK B.**

Date – 17/05/2021

 # Instructions: -

*** Please note from now onwards all worksheet should be completed in Notebook of respective subjects.**

*** These worksheets will be considered as your periodic test; marks will be given on computation else you will have to appear for pen paper test ones the school reopen.**

*** Read every topic which will be given in worksheet of the chapter from your course book.**

*** All students must purchase course book as it will enable you to understand the chapter.**

*** All queries regarding worksheet shall be resolved from 8:00 a.m. to 1:30 p.m.**

*** Watch the video of chapter – 3 given in the Next Curriculum App.**

3 The White Rabbit

Date: 17-05-2021

3.1 Reading Junction

1. The Rabbit was hurrying because he was late. Have you ever been late to school? Why? Do you think it is okay to be late?

I had been late for school twice because i missed my school bus. No, I don't think being late is okay and i don't appreciate it.

2. Would you have followed the Rabbit if you had been Alice? Give reasons for your answer.

I will definately follow the Rabbit if i had been Alice. To check on what will happen next to him.

Learning Outcome(s): To relate to a story at a personal level

Grade:

3.2 Vocabulary Junction

1. Unscramble these words and find out names of different garments.

(a) C J E A T K Jacket

(b) S T W I O A A T C Waist Coat

(c) T A C O Coat

(d) R I D C A A N G Cardigan

(e) E S W R A T E Sweater

2. Write the names of three types of clothes we wear when:

(a) It is very hot T-Shirt Shorts Frock

(b) It is raining Raincoat Gumboots Umbrella

(c) It is very cold Sweater Gloves Jacket

3. Draw the hands of the clocks.

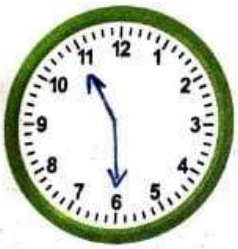

Half past eleven

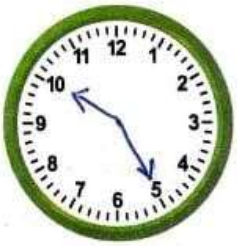

Ten to five

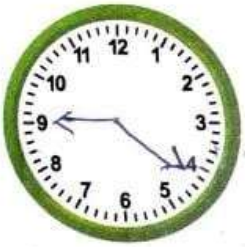

Twenty past nine

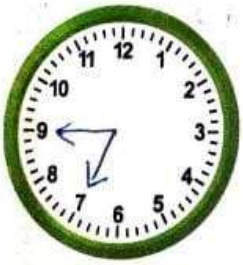

Quarter to seven

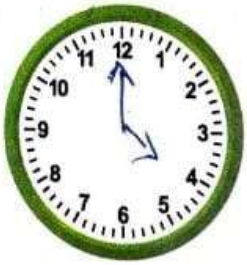

Four o'clock

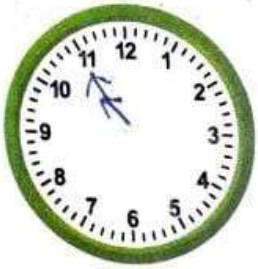

It's five to eleven

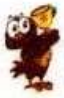

Learning Outcome(s): Identify clothes that suit specific seasons and weather conditions; familiarise oneself with the spellings of target vocabulary; understand and use time-related vocabulary appropriately

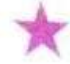

Grade:

Date: _____

3.3 Phonics Junction

Read these words aloud. Underline the letters that have the f sound with red. Underline the letters that have the j sound with green.

Bridge	Telephone	Fridge	Autograph	Fish
Gem	Laugh	Giraffe	Atmosphere	Age
Forget	Jingle	Jog	Alphabet	Cough

Learning Outcome(s): Distinguish between the different occurrences of the phonemes /f/ and /dʒ/

Grade:

Date: _____

3.4 Grammar Junction

1. Choose the correct options to complete these sentences.

   (a) When you called me, I was watching TV.

   i) watch ✓ii) was watching iii) watched

   (b) Rohan was talking on the phone when his brother came in.

   i) talking ii) talked ✓iii) was talking

   (c) I did not help him because I was studying for my exam.

   ✓i) was studying ii) study iii) studying

   (d) She was crossing the road when the car hit her.

   i) were crossing ii) cross ✓iii) was crossing

2. Choose the correct options and rewrite these sentences.

   (a) The phone rang while I (*was reading/am reading/were reading*) the newspaper.

The phone rang while I was reading the newspaper.

(b) Hina got very sick while she (*was travelling/were travelling*) abroad.

Hina got very sick when she was travelling abroad.

(c) You (*was studying/were studying/studied*) when I came to see you.

You were studying when I came to see you.

(d) My friends (*were planning/was planning*) to come and meet me.

My friends were planning to come and meet me.

(e) They (*eat/were eating/was eating*) a pizza.

They were eating a pizza.

हरि विद्या भवन

कक्षा 3

विषय हिंदी

पाठ3

गतिविधि (चित्र वर्णन)

दिनांक 17/5/21

आवश्यक सामग्री _ए4 शीट, पैंसिल, पेन, रबड़,रंग।

गतिविधि _ए4 साइज शीट पर मधुमक्खियों के चित्र बनाकर उनके बारे में लिखेंगे।

उद्देश्य _विद्यार्थी मधुमक्खियों के बारे में जान सकेंगे।

हरि विद्या भवन

कक्षा 4

विषय हिंदी

पाठ3(प्रेरक प्रसंग)

गतिविधि (जीवन परिचय)

दिनांक 17/5/21

आवश्यक सामग्री _ए4 शीट, पैंसिल, पेन, रबड़,रंग।

गतिविधि _ए4 साइज शीट पर गोपाल कृष्ण गोखले का चित्र बनाकर उनके बारे में लिखें।

उद्देश्य _विद्यार्थी गोखले जी के बारे में जान सकेंगे।

HARI VIDYA BHAWAN
CLASS-4
SUBJECT – MATHEMATICS
Ch- 3 GEOMETRY
WORKSHEET No. 11

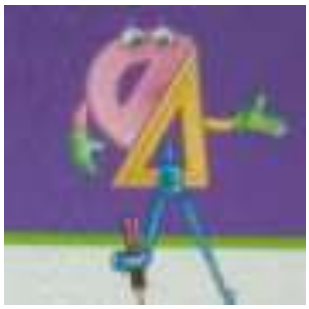

Date: 17-05-2021

Instructions:

- **Please note from now onwards all worksheet should be completed in notebook of respective subjects.**
- **These worksheets will be considered as your periodic test, marks will be given on completion else you will have to appear for pen paper test once the school reopens.**
- **Read every topic which will be given in worksheet of the chapter from your course book.**
- **All the students must purchase course book as it will enable you to understand the chapter.**
- **Watch the video of Chapter – 3 in the next curriculum app.**
- **All queries regarding worksheet shall be resolved from 8:00am to 3:00pm.**

MENTAL MATH

1. How many lines can pass through:

a) A point :-

b) Two points:-

2.

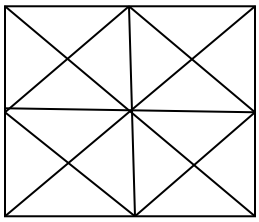

Count the number of squares in the given figure

3.

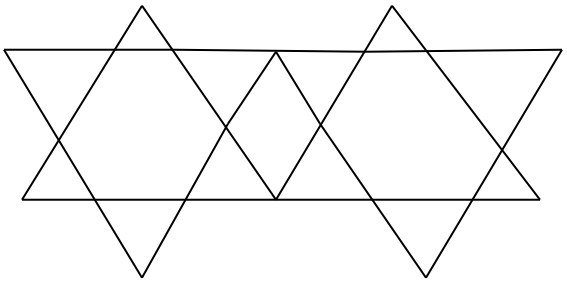

Count the number of triangles in the given figure.

4. Fill in the blanks:-

a) A part of a line is called a _____

b) A _____ has 8 sides and 8 vertices.

c) A polygon has a minimum of _____ sides.

d) A _____ has no end point.

5. The London Eye, the famous Ferris wheel, has a diameter of 120 m.

What is its radius? _____

6. Draw four different polygons of 5 sides each.

7. Practice to draw a circle using compass with given radius:-

a) 4 cm b) 5 cm c) 3.5 cm d) 2 cm

Note :- Firstly you all try to solve these questions of mental math. Then after you can check your answer from next page of this worksheet.

Answers of mental math

1. a) Infinite number of lines.

   b) One line

2) 6 squares

3) 16 triangles

4) a) Line segment

   b) Octagon

   c) 3 sides

   d) line

5) 60 m

6) Do it by yourself

7) Do it by yourself

8) Do it by yourself

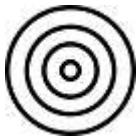

Note :- Try to practice the topic circular design which is given in your chapter 3 from next curriculum app. And also practice to make concentric circle.

(Circle with the same centre but different radii is called concentric circle.

Hari Vidya Bhawan

Class – 5

SUB-EVS

Work Sheet – 11(Revision Work)

Date : 17/05/21

Note : Do this work in your note book.

Q.1 write any two functions of the muscles in the human body.

Ans. Functions of muscle system are follow:-

1 Muscles help in body movement.

2 Muscles helps us perform everyday activities like caring a School bag, blinking eyes etc.

Q 2. Write a short note on 'femur'

Ans. The femurs or Thigh bones are present in the upper legs.

They bear the weight of our entire body, they are also the longest bones in body . The femur fits into the hip girdle at the top and is connected to the lower leg at the knee.

Q.. 3 What would have happened had our back bones been made up of fixed long bones without any linkage in between?

Ans. If our backbone was made of one Long straight bone ,we would not have been able to bend ,twist and turn.

हरि विद्या भवन

कक्षा 5

विषय हिंदी

पाठ3

गतिविधि (कारक चिह्न)

दिनांक 17/5/21

आवश्यक सामग्री _ए4 शीट, पैंसिल, पेन, रबड़,रंग।

गतिविधि _ए4 साइज शीट पर कारक और उसके चिह्न को लिखेंगे।

उद्देश्य _विद्यार्थी कारकों को समझ सकेंगे।