HARI VIDYA BHAWAN
CLASS- NURSERY
SUBJECT- ENGLISH
TEST PAPER

Date:- 16-01-2021/ Day – Saturday

Instructions:- After complete the test, send your test paper in class whatsapp group till 12:30 p.m. After 12:30 p.m your test paper will not accepted.

Q1)

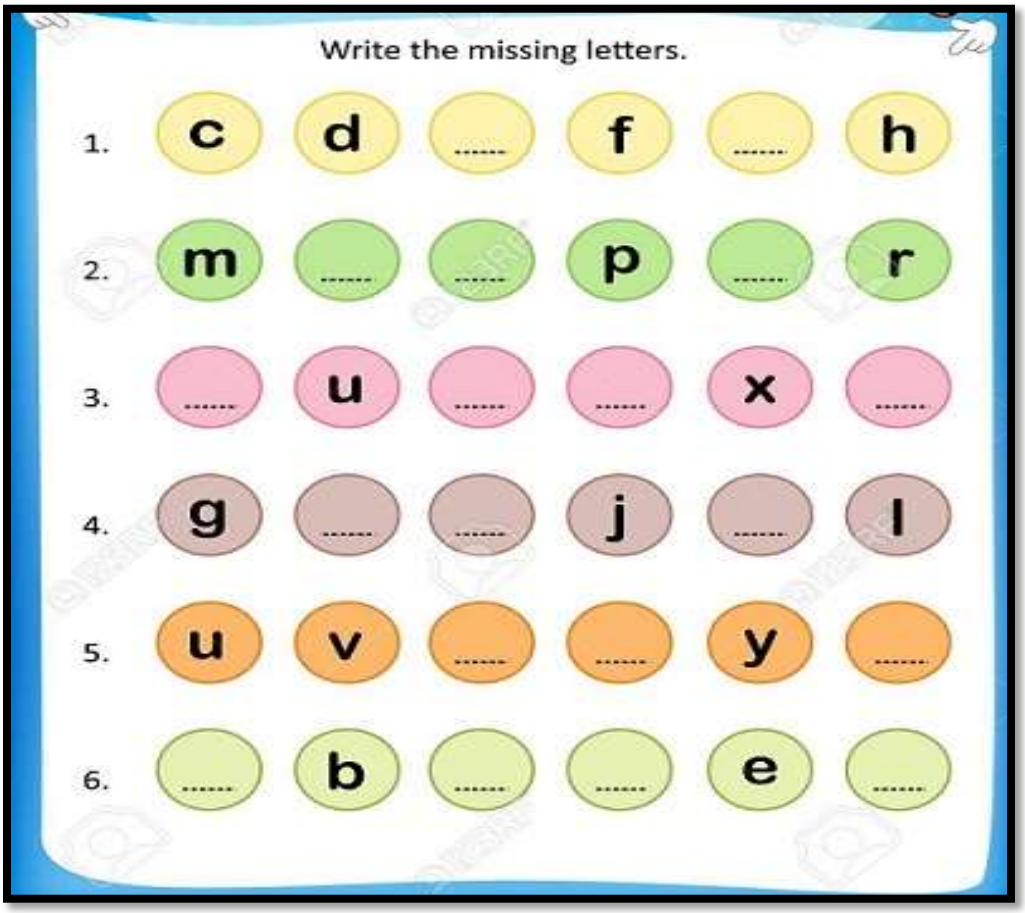

Write missing letters:- (5)

Q2)

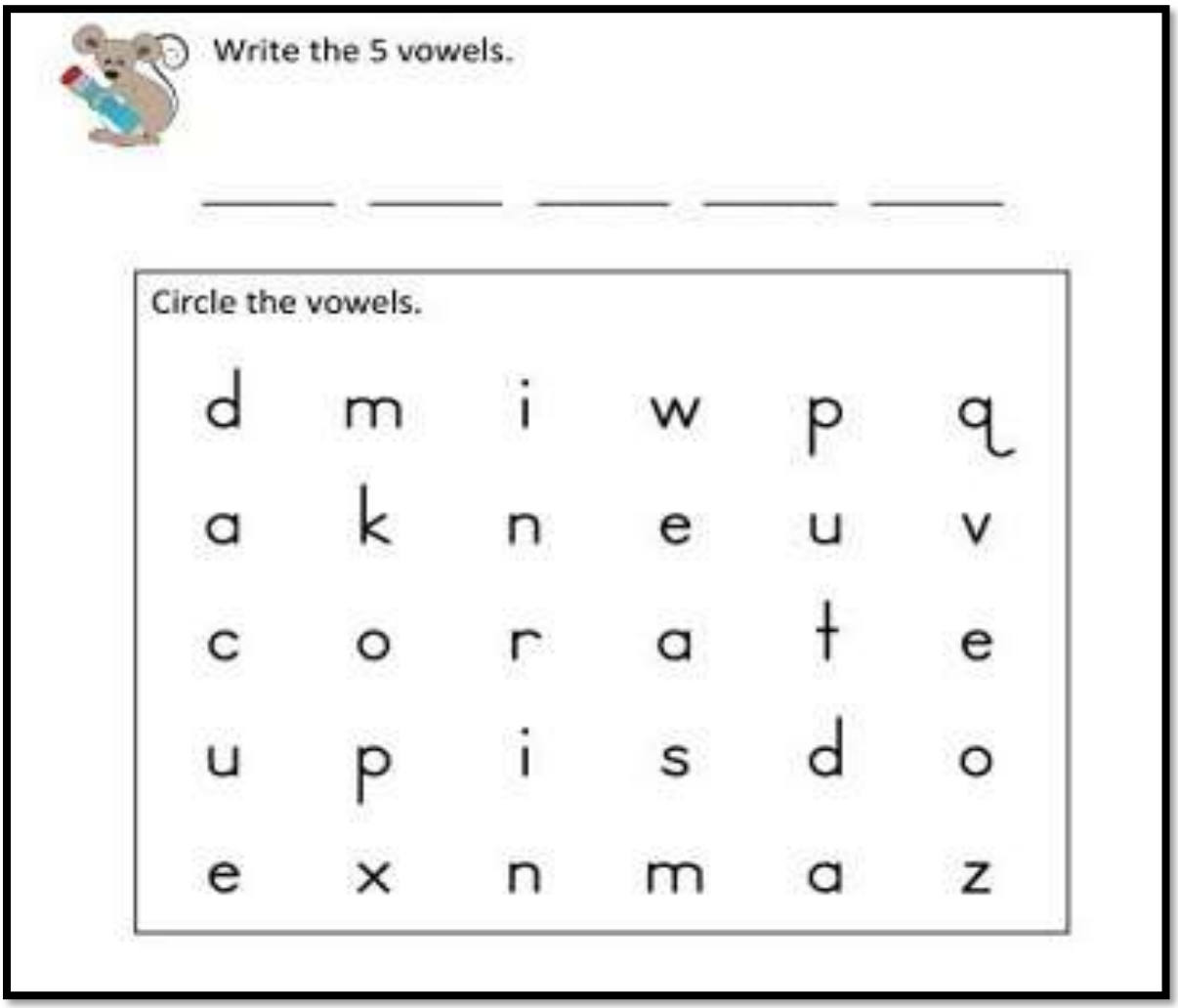

circle the vowel:- (5)

Q3)

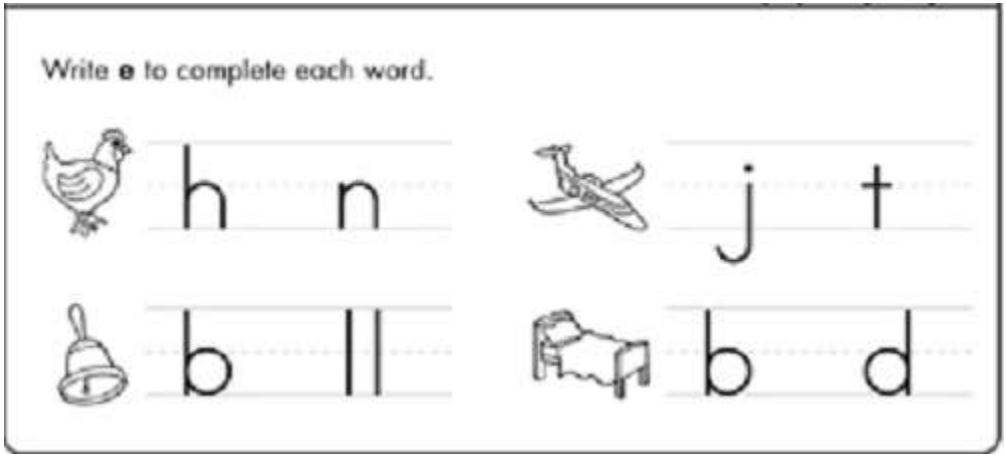

Fill the short vowel ‘e’. (5)

Q4)

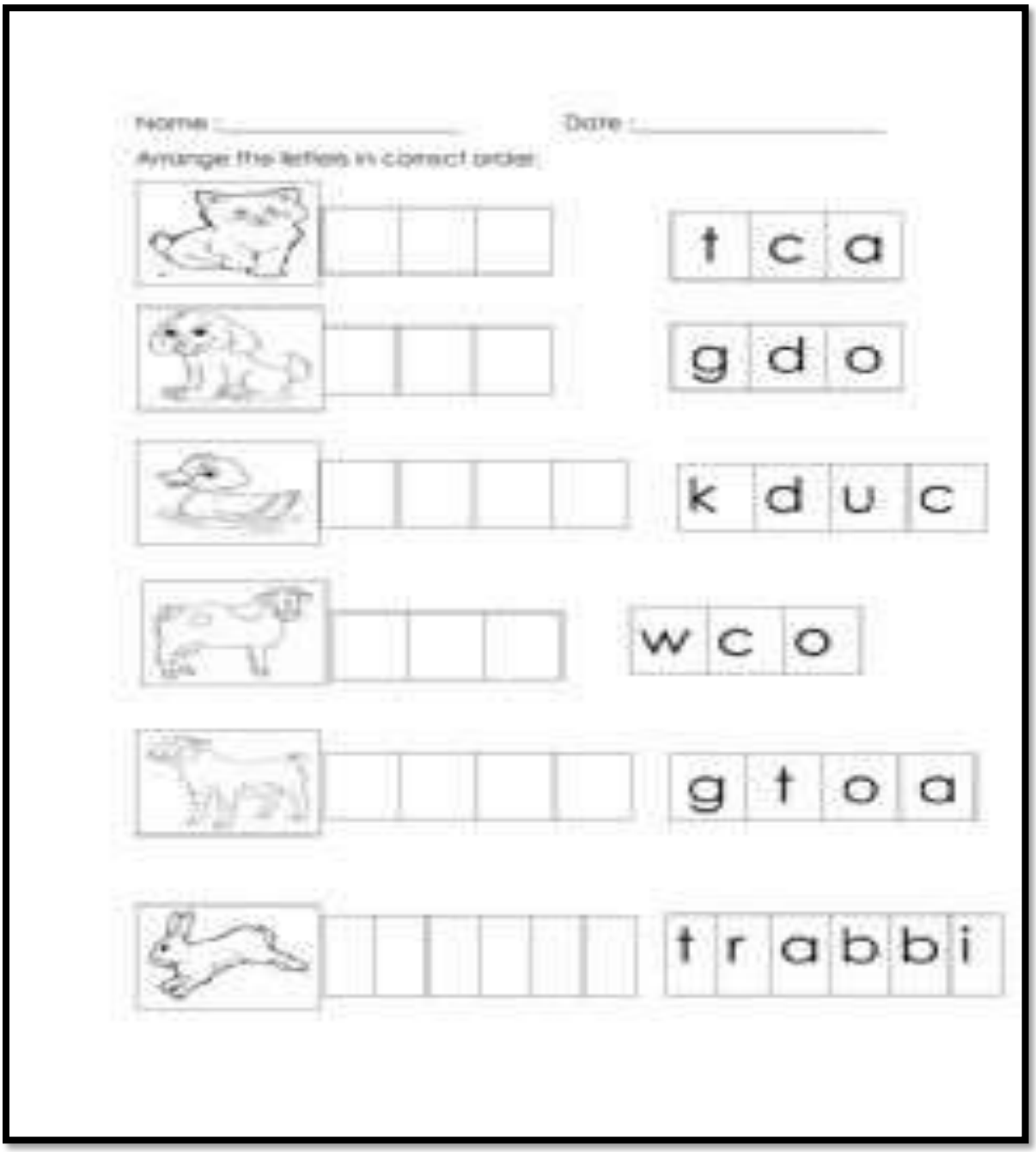

Arrange the letters in correct order:- (5)

HARI VIDYA BHAWAN
CLASS- NURSERY
SUBJECT- MATHEMATICS
TEST PAPER

Date:- 16-01-2021/ Day – Saturday

Instructions:- After complete the test, send your test paper in class whatsapp group till 12:30 p.m. After 12:30 p.m your test paper will not accepted.

Q1. Write the missing numbers. (5)

1		3		5
6		8		10
	12		14	
16		18		20
	22		24	
26		28	29	

Q2) What comes after:- (5)

- 10 _____
- 23_____
- 16_____
- 9_____
- 6_____

Q3) What comes before:- (5)

- _____ 3
- _____ 7
- _____ 20
- _____ 30
- _____ 15
-

Q4)

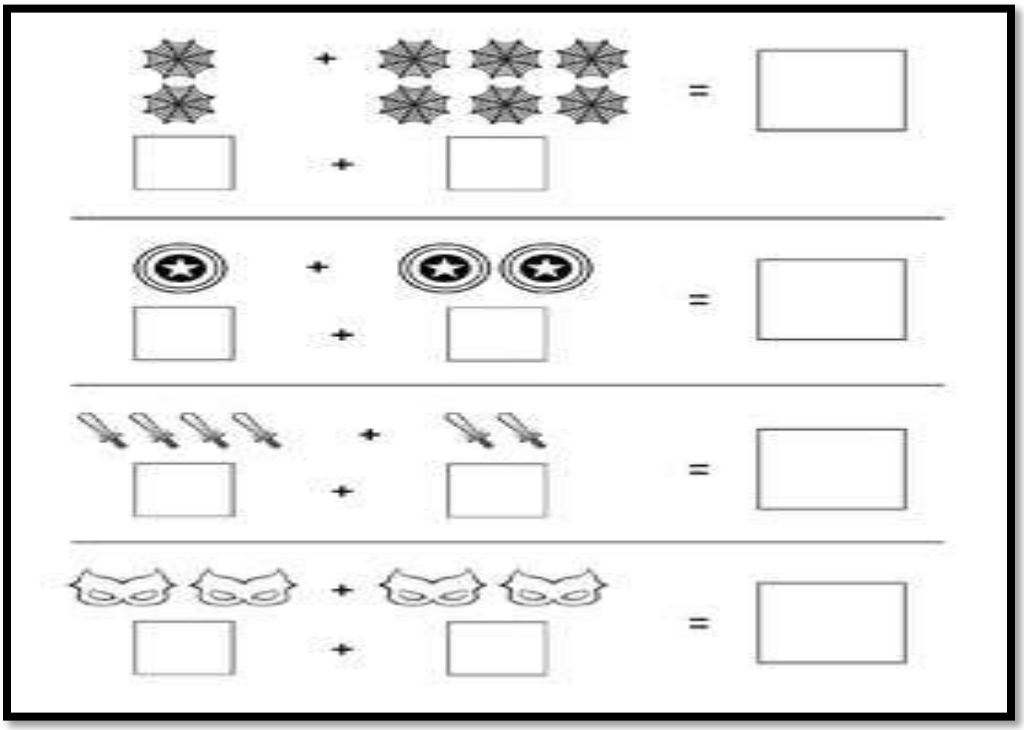

Count, add and write:- (5)

HARI VIDYA BHAWAN
CLASS- K.G
SUBJECT- ENGLISH
TEST PAPER

Date:- 16-01-2021/ Day – Saturday

Instructions:- After complete the test, send your test paper in class whatsapp group till 12:30 p.m. After 12:30 p.m your test paper will not accepted.

Q1) Write opposite words:- (5)

- Tall- _____
- Big - _____
- Slow- _____
- Near - _____
- Up - _____

Q2) Write 'A' or 'An'. (5)

- _____ Elephant
- _____ Box
- _____ Apple
- _____ Umbrella
- _____ Cat

Q3) Write Rhyming words:- (5)

- Mug - _____
- Cake - _____
- Top - _____
- Bone - _____
- Ice - _____

Q4) write two words from the given letter:- (5)

- G - _____ , _____
- Y - _____ , _____
- R - _____ , _____
- Z - _____ , _____
- T - _____ , _____

HARI VIDYA BHAWAN
CLASS- K.G
SUBJECT- MATHEMATICS
TEST PAPER

Date:- 16-01-2021/ Day – Saturday

Instructions:- After complete the test, send your test paper in class whatsapp group till 12:30 p.m. After 12:30 p.m your test paper will not accepted.

Q1. Write the missing numbers. (5)

1		3		5
6		8		10
	12		14	
16		18		20
	22		24	
26		28	29	
31		33		35
	37		39	
41		43	44	
46			49	

Q2)

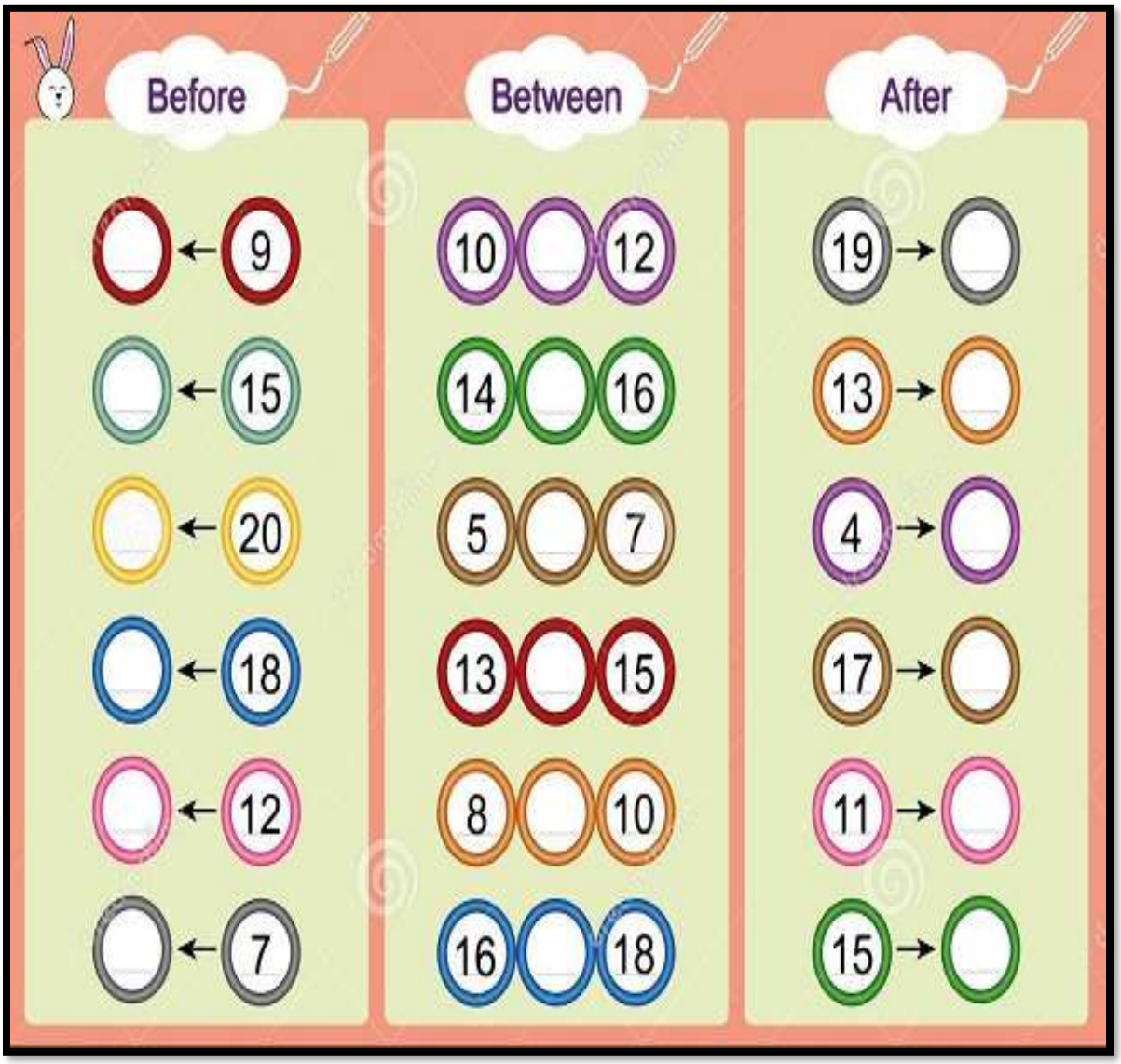

What comes after, before and between:- (5)

Q3) Write number names :- (5)

- 10 _____
- 24_____
- 15 _____

- 29 _____
- 30 _____

Q4) Solve the following :-

5	9	4	2	8
- 2	+ 1	+ 4	+ 3	- 3
9	3	8	9	1
- 2	+ 6	- 7	- 5	+ 9
3	9	6	5	4
+ 9	- 7	- 0	+ 6	+ 8

HARI VIDYA BHAWAN

CLASS :- 1

SUBJECT :- ENGLISH

TEST PAPER

DATE :- 16.1.21. / DAY :- SATURDAY

INSTRUCTIONS :- After complete the test, send your test paper to the group till 12:30p.m. Please don't send your test after time.

Q 1 :- Opposite words. (5)

1. Fast –
2. Boy –
3. Boy –
4. Wife –
5. Cow –
6. Day –
7. King –
8. Uncle –
9. Man –

10 Tiger –

Q 2 :- Fill in the blanks with is, am or are. (2½)

1. We _____ watching television.
2. Rohit ____ a strong boy.

3. She ____ a taxi driver.
4. You _____ late again .
5. Tom and Jerry ____ cartoon characters.

Q 3

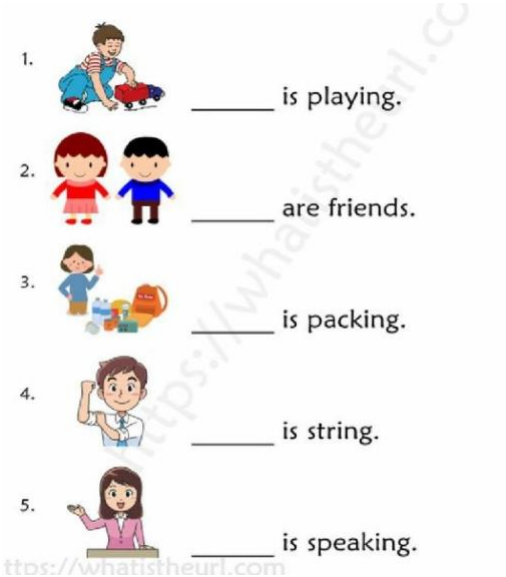

:- Fill in the blanks with correct Pronouns. (2 ½)

Q 4 :- Fill in the blanks with A, An articles. (2½)

1. It was ___ hot sunny day.
2. I will draw ____ little penguin.
3. That is ___ adorable puppy.
4. Ravi lives in ___ small house.
5. Can we go for ___ early morning walk ?

Q 5 :- Read the story below and Write the missing nouns next to each picture. (2 ½)

I love going to 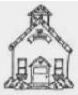 _____. I ride my 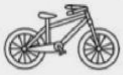 _____. My friend takes the 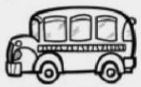 _____. Some boys and girls ride in a 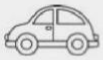 _____ with their 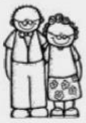 _____. Kids who have their 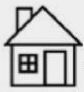 _____ nearby, walk to school.

HARI VIDYA BHAWAN

CLASS – 1

SUBJECT – MATHS

TEST PAPER

Date :- 16.1.21 / Day :- Saturday

Instructions :- After complete the test, send your test paper to the group till 12:30p.m. Don't send your test after time.

Q 1 :- Write the missing numbers. (5)

1. ___ 12 ___ 14 ___ 16 ___.
2. 35 ____ , ____, 38, ____, ___, 41.
3. 50, ____, 48, 47, _____, ____, 44.
4. 22 , 21, ____, ____, 18 , ____, ____.
5. ____, 45,____, 47,____,____, 50.

Q 2 :- What comes after, before and between. (2 ½)

1. 23 ____25
2. 37____39
3. ____ 48 ____
4. 32 ____34
5. ____ 40 ____
6. ____ 29 ____
7. 11 ___ 13
8. 29 ___ 31

9. ___ 42 ____

10. 20 ____22

Q 3 :- Number names. (2 ½)

1. 50 –
2. 43 –
3. 22 –
4. 14 –
5. 39 –

Q 4 :- Dodging tables. (2 ½)

1. 2 × 6 = ____
2. 5 × 8 = ____
3. 4 × 5 = ____
4. 3 × 7 = ____
5. 5 × 4 = ____

Q 5 :- Solve these sums. (5)

6 8	5 7
+ 3 3	- 2 4
_____	_____

5 1 + 3 2 _____	8 9 - 4 6 _____
2 8 + 9 3 _____	7 4 - 3 1 _____
9 6 + 0 5 _____	6 4 - 3 0 _____
5 2 + 3 7 _____	7 9 - 4 7 _____

HARI VIDYA BHAWAN

CLASS- II

SUBJECT- ENGLISH

REVISION WORKSHEET

DATE – 16- 1 – 2021

NOTE: DO THIS WORKSHEET IN YOUR COPY ONLY.

PLACE OF ACTION – The word down tells us where the action is taking place. Some examples of words that describe the place of action are here, downstairs, inside, outside, around, near and anywhere.

Q-1. Underline the words that describe where an action takes place in each sentence.

a) Rumi is going <u>downstairs</u>.
b) Neha looks <u>around</u> but she could not find her doll.
c) Deep was waiting to play <u>inside</u>.
d) Come <u>here</u>!
e) She took the child <u>outside</u>.

Q-2. Fill in the blanks using the appropriate words from the box.

Outside	Anywhere	Around	Down	Everywhere	Here	There

a) The children want to go <u>outside</u>.
b) We could not find you <u>anywhere</u>.
c) The villagers were standing all <u>around</u>.
d) Mani was climbing <u>down</u>.
e) I looks <u>everywhere</u>.
f) Heep the pen <u>here</u>.
g) The books are <u>there</u>.

HARI VIDYA BHAWAN

CLASS- II

Subject- MATHS

REVISION WORKSHEET

DATE – 16- 1 – 2021

NOTE : DO THIS WORKSHEET IN YOUR COPY ONLY

Q-1. Weeks name-

a) Monday
b) Tuesday
c) Wednesday
d) Thursday
e) Friday
f) Saturday

Q-2. Complete the multiplication sentences-

a) 4 × 7 = 16
b) 3 × 8 = 24
c) 5 × 6 = 30
d) 6 × 9 = 54
e) 2 × 4 = 8
f) 1 × 7 = 7

Q-2. Fill in the blanks blanks.

a) 12 7 = 84
b) 9 13 = 117
c) 25 9 = 225
d) 31 9 = 279
e) 14 8 = 112

HARI VIDYA BHAWAN

REVISION WORKSHEET

CLASS-3

SUBJECT-ENGLISH

DATE: 16/01/2021

Note: - Do this worksheet in your class notebook.

Q1) Write the opposite words of the following words:

a) Happy – Sad

b) Rich – Poor

c) Love – Hate

d) Reject – Accept

Q2) Write the correct spellings of the following words:

a) Dehli = Delhi

b) Insact = Insect

c) Ballon = Balloon

d) Cofee = Coffee

Q3) Write one words for the following groups of words:

a) An animal that eats grass, plants. - Herbivore

b) A group of judges - Jury

c) A group of stars in the sky – Galaxy

d) Life story of a man written by himself – Autobiography

Q4) Fill in the blanks using 'much' or 'many':

a) We had not **much** rain.

b) I have **many** cows

c) There is not **much** food in the house.

d) **Many** boys have won prizes.

Q5)

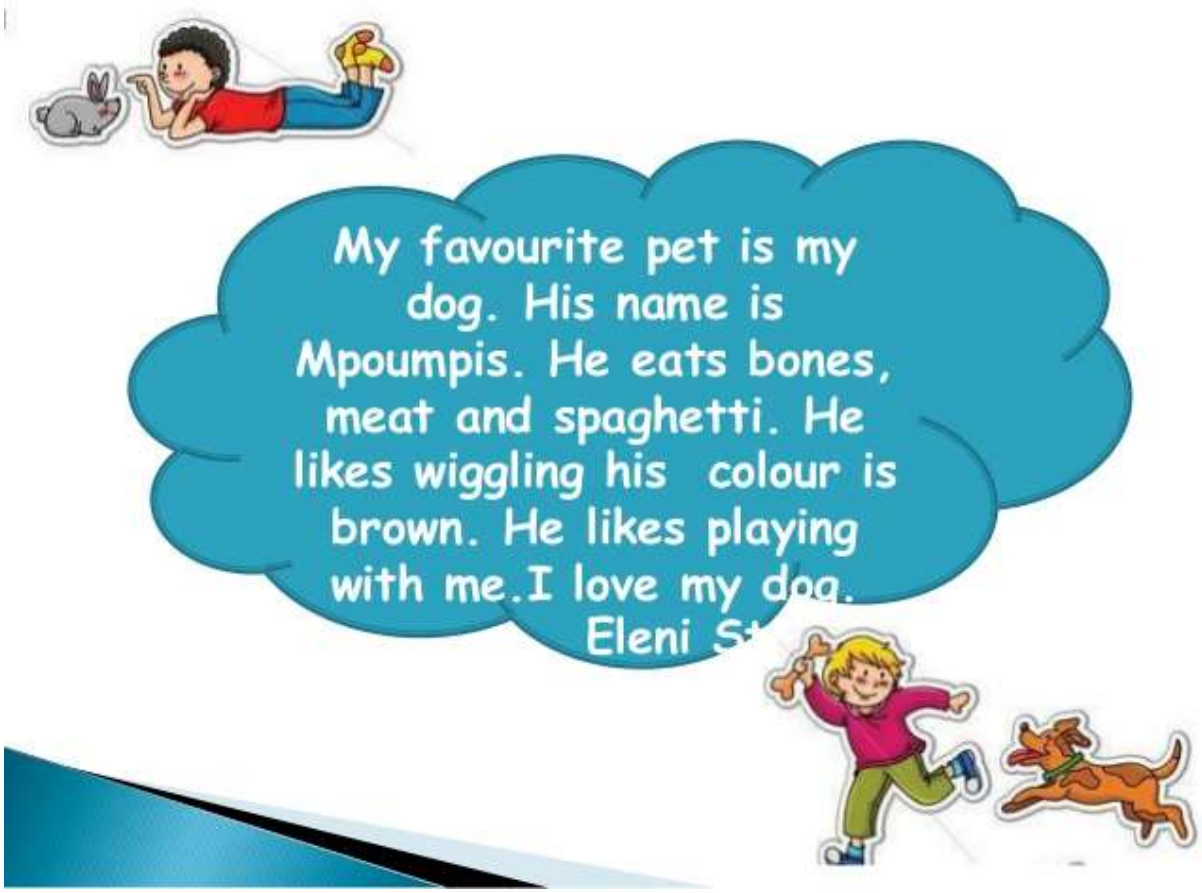

learn and write about 'My Favourite Pet'.

HARI VIDYA BHAWAN

REVISION WORKSHEET

CLASS-3

SUBJECT-MATHS

DATE: 16/01/2021

Note: - Do this worksheet in your class notebook.

Q1) Learn and write month names.

January	July
February	August
March	September
April	October
May	November
June	December

Q2) Try to solve it:

Addition & Subtraction II

65	94	58	33
+ 23	+ 12	+ 29	+ 40
69	84	47	75
– 17	– 55	– 11	– 39

Q3) Try to solve it:

Division (A)

Find each quotient.

$5\overline{)40}$ $5\overline{)20}$ $3\overline{)18}$ $9\overline{)72}$

$1\overline{)2}$ $8\overline{)8}$ $8\overline{)24}$ $7\overline{)56}$

Q4)

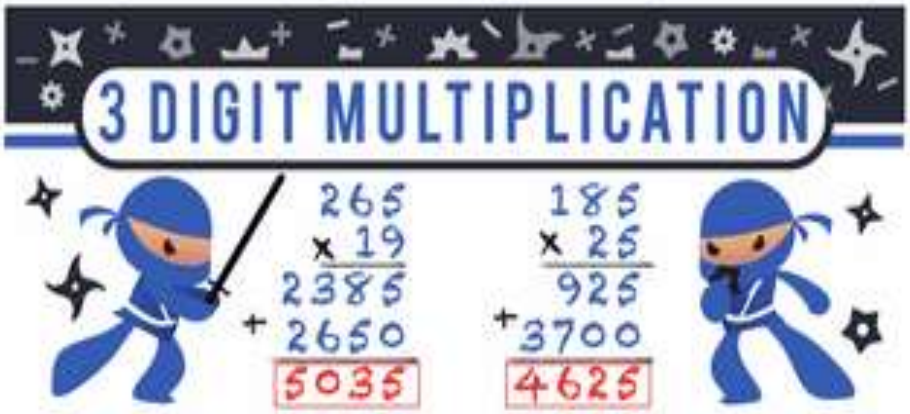

Try to solve it:

MULTIPLY. REGROUP IF NEEDED.

A. $\begin{array}{r} 499 \\ \times\ 55 \\ \hline \end{array}$ $\begin{array}{r} 575 \\ \times\ 36 \\ \hline \end{array}$ $\begin{array}{r} 705 \\ \times\ 11 \\ \hline \end{array}$ $\begin{array}{r} 671 \\ \times\ 35 \\ \hline \end{array}$

B. $\begin{array}{r} 292 \\ \times\ 93 \\ \hline \end{array}$ $\begin{array}{r} 598 \\ \times\ 54 \\ \hline \end{array}$ $\begin{array}{r} 485 \\ \times\ 71 \\ \hline \end{array}$ $\begin{array}{r} 113 \\ \times\ 64 \\ \hline \end{array}$

HARI VIDYA BHAWAN

Subject – English

(Practice Worksheet – 1)

Class - IV and V

Date : 16.01.2021

General Instruction:

- **Do this work in your English notebook.**

Q1. Read this passage carefully and give answer of the following questions.

The Painted Desert, located in Arizona, covers 93,500 acres and stretches over 160 miles. It is called "painted" because of it has colored rocks that look like they were painted. This colorful desert has cliffs and hills. It also has trees that turned to stone long ago. These trees are located in a place called, "the Petrified Forest."

1. Where is the Painted Desert located?
2. Why is it called "painted"?
3. How many acres of land does it cover?
4. How many miles long is the Painted Desert?
5. Write a suitable title of this passage.

Q2. Write a short paragraph on 'Republic Day'.

Note :

- **Do this work in neat and clean handwriting.**

HARI VIDYA BHAWAN

MATHEMATICS (Test paper-1)
Class – 4th

Date: 16.01.2021
Marks: 20

Instructions:

- **You can do this test in any notebook.**
- **Be honest when you do your test.**

Q1. Write the table of 16 and 17.

Q2. Write these numbers in expanded form.

(a) 99,999
(b) 98,900
(c) 68,101

Q3. Solve these.

(a) 5,45,890 – 2,35,123
(b) 78,945 + 34,890

Q4. Multiply these.

(a) 234 x 102
(b) 450 x 405
(c) 923 x 321

HARI VIDYA BHAWAN

Subject – English

(Practice Worksheet – 1)

Class - IV and V

Date : 16.01.2021

General Instruction:

- **Do this work in your English notebook.**

Q1. Read this passage carefully and give answer of the following questions.

The Painted Desert, located in Arizona, covers 93,500 acres and stretches over 160 miles. It is called "painted" because of it has colored rocks that look like they were painted. This colorful desert has cliffs and hills. It also has trees that turned to stone long ago. These trees are located in a place called, "the Petrified Forest."

1. Where is the Painted Desert located?
2. Why is it called "painted"?
3. How many acres of land does it cover?
4. How many miles long is the Painted Desert?
5. Write a suitable title of this passage.

Q2. Write a short paragraph on 'Republic Day'.

Note :

- **Do this work in neat and clean handwriting.**

HARI VIDYA BHAWAN

MATHEMATICS (Test paper-1)
Class – 5th

Date: 16.01.2021
Marks: 20

Instructions:

- **You can do this test in any notebook.**
- **Be honest when you do your test.**

Q1. Write the table of 18 and 19.

Q2. Write these numbers in expanded form.

(a) 9,99,999
(b) 40,98,900
(c) 32,68,101

Q3. Solve these.

(a) 3,00,451 + 45,890 – 2,35,123
(b) 78,945 + 34,890 – 4,567

Q4. Multiply these.

(a) 2345 x 102
(b) 4509 x 405
(c) 8923 x 321