HARI VIDYA BHAWAN

WORKSHEET – 4 (02.04.2020)

CLASS – NURSERY

SUBJECT – MATHS

Q1. Oral counting 1 to 10

Tens	Ones
0	1
0	2
0	3
0	4
0	5
0	6
0	7
0	8
0	9
1	0

Q2.

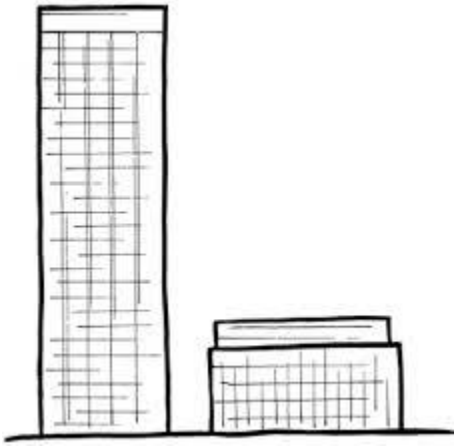

Colour the tall building red and short building green.

Q3. Write one page of counting number 1.

HARI VIDYA BHAWAN

WORKSHEET - 1

CLASS - K.G

SUBJECT - English

CH -1 Find Your Partner

Date - 02/ 04/ 2020

Can you help Pihu find the smaller partner? Colour the answer yellow.

A	b	e	a	B	d	b	h
C	o	c	q	D	d	b	h
E	a	c	e	F	f	q	g
G	g	q	p	H	h	l	d

(Preventive Measures for Corona Virus)

- **Wash your Hands regularly for 20 seconds at least.**
- **Don't shake Hands**
- **Do Namaste**
- **Stay at Homes**

HARI VIDYA BHAWAN

CLASS-KG

SUBJECT-MATHS WORKSHEET(2)

CHAPTER-1 (NUMBER 1 TO 10)

Date:02/04/20

Q1)

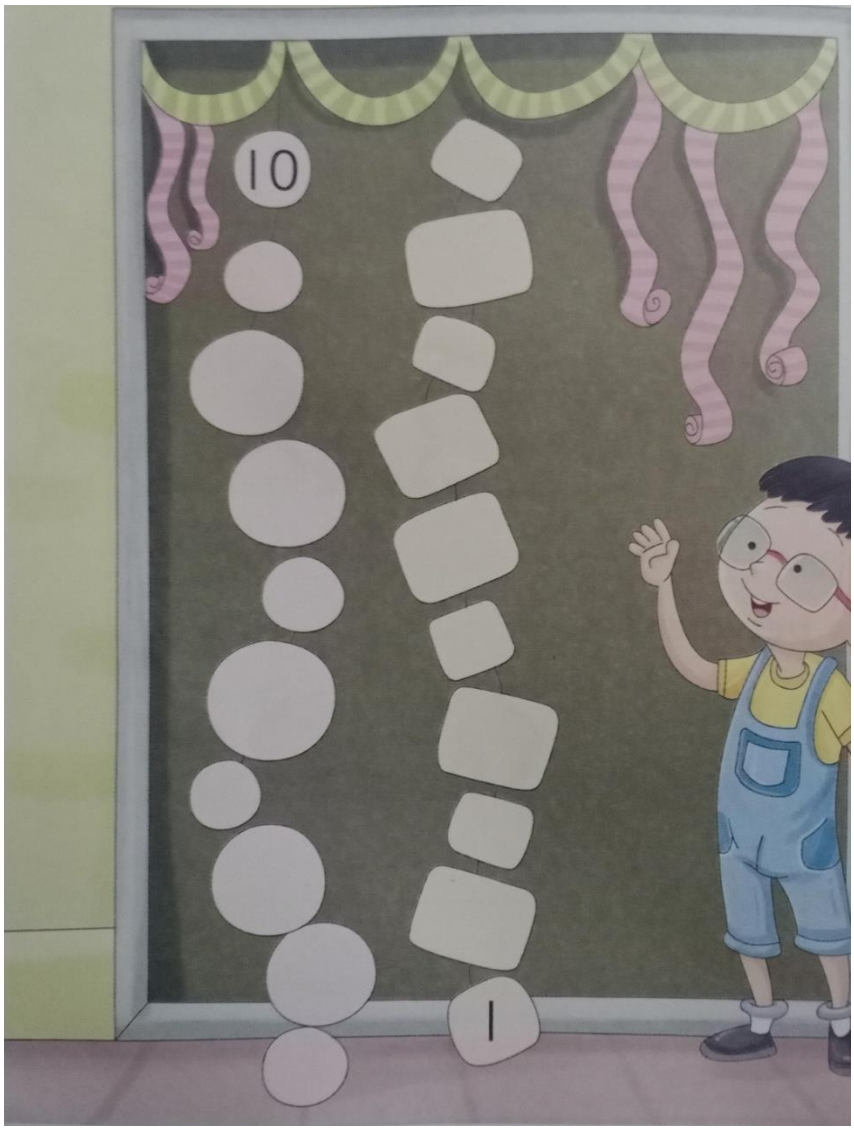

BACKWARD COUNTING FROM 1 TO 10:

HARI VIDYA BHAWAN

WORKSHEET -02

CLASS – 1

SUBJECT- ENGLISH

CH- 01 (LET'S GET READY)

DATE-2-04-2020

Q-1. Write the things starting with these letters:-

i. **F** ----------

ii. **G** ----------

iii. **H** ----------

iv. **I** ----------

v. **J** ----------

Q-2.

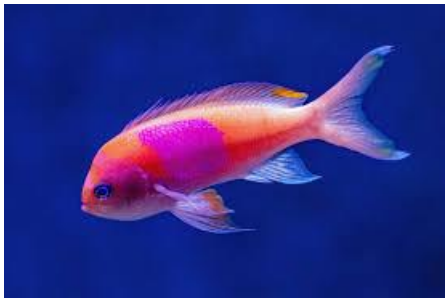

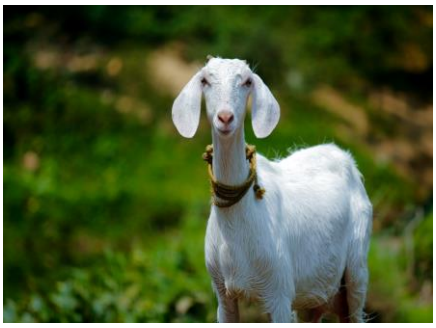

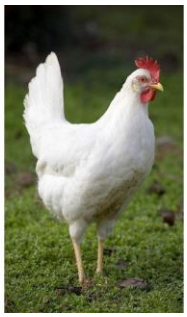

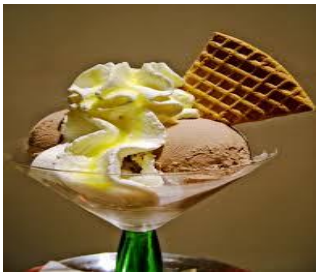

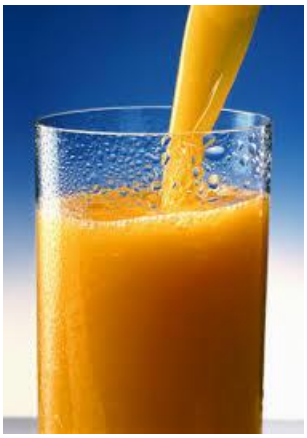

Lable the pictures,write their names:-

HARI VIDYA BHAWAN

WORKSHEET -02

CLASS-I

SUBJECT- MATHS

CH- 01 (SHAPES AND SPACE)

DATE – 2-04-2020

Q-1. Write the name of the shapes:-

a.

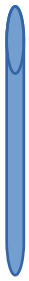

cylindrical

b.

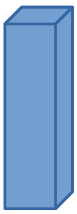

cube

c.

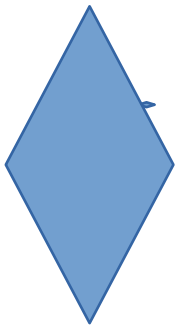

diamond

d.

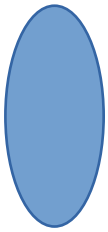

sphere

Q-2. Match the fowolling objects with names of their shapes:-

a. 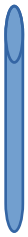

Diamond

b. 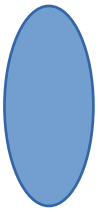

Square

c. 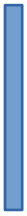

Cube

d. 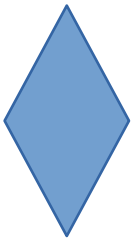

Sphere

e. 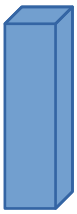

Cylindrical

HARI VIDYA BHAWAN

WORKSHEET -NO -2

CHAPTER NO-1(EMILY MAKES FRIENDS)

SUBJECT-ENGLISH

. CLASS-II

DATE:-02-04-2020

Q1) Fill in the blanks with and, but, or.

(a) The pizza is delicious,-------- too spicy.

(b) My car is old,-------- it runs well.

© Wow, that sounds exciting! Did you see a lion ------- a tiger?

(d) Tarun wants to score well --------- he does not want to study hard.

(e) I saw monkeys, snakes, ---------- all kinds of birds too.

Q2) Rearrange the letters and name them.

(i) Alsi ----------

(ii) Yha. ----------

(iii) Etpa ----------

(iv) Ekca. ----------

(v) Nitpa. ----------

(vi) Oraid. ----------

Hari vidya bhawan
Class-2
Sub-Maths
Ch-1 shapes,lines and shadows
Worksheet-2 with answers
Date-02-04-2020

Q.1 Draw the objects related to the given shapes.

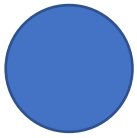

Circle

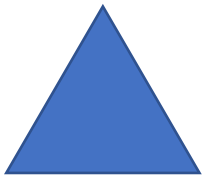

Triangle

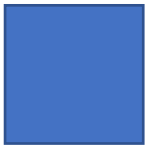

Square

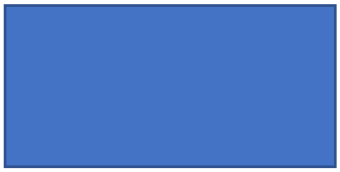

Rectangle

Q.2 Draw standing line, sleeping line and slanting line.

|, —, /

Q.3 Draw the pictures using standing line, sleeping line and slanting line.

HARI VIDYA BHAWAN

CH-1 (PLAYTIME)

ENGLISH (WORKSHEET-2)

CLASS-III

DATE- 2-4-2020

Q1. Read the passage and answer the following question:

While they were playing, Afzal's mother was baking her special cookies for them downstairs. Her secret was that she dipped the dough in sugar syrup to sweeten it. she could hear them as they marched along. She could even hear Afzal's command ("About turn") every time they reached one end of the room.

By and by, they were tired of playing 'Soldier'. They pulled down some old dresses and hats that were hanging on a peg, put them on, and pretended that they were grown-ups. Then, out of an old box, they dragged a scrapbook full of pictures, and sat down to look them over.

In the meantime, Lata had arrived. Lata was Afzal's friend. She was wrapped up in a yellow raincoat, and was wearing matching galoshes. She had brought a basket, with her two extremely lovable kittens in it.

" Afzal and his friends are in attic," said Afzal's mother.

So Lata ran up to find them. She did find them; but what do you think? All of them were fast asleep!

1. Find out the meaning of the following words:

a) Sweeten-

b) Galoshes-

c) Command-

d) Asleep-

e) Pretended-

2. Complete these sentences:

a) While they were playing, Afzal's mother was _____.

b) Lata was wearing _____.

c) When Lata went to the attic, she saw _____.

3. How do you think the children used the brooms in the game of 'Soldier'?

4. Why do you think Afzal frequently used the command 'about turn'?

5. Write five lines on your "favorite game".

HARI VIDYA BHAWAN

CHAPTER – 1 (Shapes)
MATHEMATICS (Worksheet– 3)
Class – 3rd

Date: 02-4-2020

Let's Learn:

- **Open figure:** A figure that does not start and end at the same point called an open figure.
- **Closed figure:** A figure that starts and ends at the same point is called a closed figure. It is a figure with no openings.

Q1. Look at the image and identify Open (O) and Closed (C) figure:

(a) 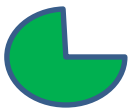 (b) 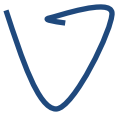 (c) 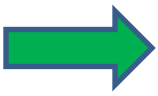 (d) 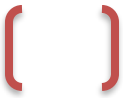

Q2.

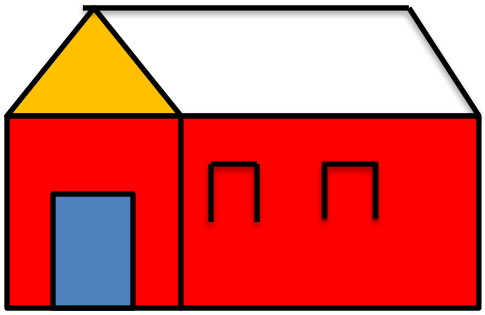

Look at the image and count open and closed figure:

Q3. True and false:

(a) A circle is a closed figure. ____
(b) A square is an open figure. ____
(c) Closed figures are made of only curved lines. ____
(d) Open figures are made of only straight lines. ____

Q4.

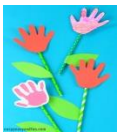

Make a handprint flower bookmark.

Note: Keep yourself clean. Stay home, stay safe.

Hari Vidya Bhawan

Subject- English (worksheet - 6)
Class- IV
Chapter - 1
Learning to share

Date : 2.04.2020

Q1. Read the passage carefully and write answer of the questions.

The girls were very hungry.For a minute no one spoke. Then suddenly Jo exclaimed, "I am so glad you came before we began!"

Soon, they reached the room where the poor family was staying. It had broken windows and there was no fire. A group of pale, hungry children crouched under one old quilt, trying to keep warm.

The woman was overjoyed to see them and called them angels. A fire soon crackled in the fireplace. The girls covered the broken windows with old hats and cloaks. Mamma gave the woman tea and gruel, and comforted her.

The girls fed the children. How the big eyes stared and the frosted lips smiled!
It was an unforgettable Christmas day for all of them.

B. Let us read between the lines.

Q1. Write the three adjectives to describe the girls. Explain your choice of adjectives.
Q2. "She smiled with her eyes full". What does this line mean?
Q3. Why were the girls quiet for a minute when Mamma asked them to give away their breakfast?
Q4. Why does the poor lady call Mamma and her girls, angels?
Q5. What did they do for the poor family?

Creative writing

- Write five lines on topic 'Save trees'.

HARI VIDYA BHAWAN
CLASS-4th
SUBJECT – MATHEMATICS
Ch-1 LARGE NUMBERS (EX-1.1)
WORKSHEET No.2

Date: 02-04-2020

Q1) Mark the periods in the given number by placing commas at the right places. Then, write the period, place, place value and face value of the bold digits (yellow in colour) in the table. One is done for you.

	Number	Period	Place	Place value	Face value
(a)	67,3**2**4	Ones	Tens	20	2
(b)	738**2**90				
(c)	83**7**320				
(d)	**2**09390				
(e)	3830**7**				

Q2) Solve these:-

a) The word form of the number 48,297 is _____

b) The expanded form of 75,460 is _____

c) The expanded form and the word form of the number 3,82,922 is _____ and _____

d) The standard form and the word form of the number whose expanded form is 2,00,000 + 30,000 + 900 + 30 + 9 is _____ and _____

Q3) Choose the correct option:-

a) How many lakhs are there in 6,77,813? _____

I) 67 ii) 677 iii) 6

b) How many tens are there in 1945? _____

i) 5 ii) 194 iii) 19

Q4)

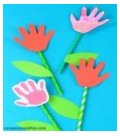

Make a handprint flower bookmark.

Note: Keep yourself clean. Stay home, stay safe.

Hari Vidya Bhawan

Subject- English (worksheet - 6)
Class- V
Chapter - 1
Louisa's Story

Date : 2.04.2020

Q1. Read the passage carefully and write answers of the questions.

The girls love acting more than anything! One of their favourite plays was 'Jack and the Beanstalk'. They had a ladder that went the floor to the loft. On the ladder, they tied a **squash vine** all the way up to the loft, to look like the wonderful beanstalk. One of the girls dressed up like Jack. When it came to the part in the story where the giant tried to follow Jack , the little girl cut down the Beanstalk.The giant was made out of huge pillows.

Another story that they loved to perform was 'Cinderella'. They made a pumpkin carriage out of the **wheelbarrow**. Louisa liked writing stories best.

One day, a **publisher** asked Louisa, who had grown into a woman, to write a book for girls. She wrote about her dear mother and her wise father. She also wrote about the jolly times and the plays, and also about the sad and hard times.

When the book was written, she called it Little Women. The book made Louisa famous.She became a well known writer. That's the story of Louisa May Alcott, the famous American author, who **made a living** out of her hobby.

Q1. Read the questions and choose the correct option.

(a) What did the girls use to make the pumpkin carriage for Cinderella?

- Pumpkin
- A wheelbarrow

(b) What did Louisa like doing best?

- Singing
- Writing

Q2. What preparations did the girls make for the play 'Jack and the Beanstalk'?
Q3. What did Louisa write about in Little Women?
Q4. Write meaning of these words.

- Squash vine
- Wheelbarrow
- Publisher
- Made a living

Creative writing

- Write five lines on topic 'Save trees'.

HARI VIDYA BHAWAN

CHAPTER – 1 (Large Numbers)
MATHEMATICS (Worksheet– 3)
Class – 5th

Date: 02-04-2020

Q1. Write the place value and face value of the digit in **BOLD** in the given number:

(a) 3,56,2**5**1 (b) 6,70,**3**99 (c) 8,**4**2,170

Q2. How many lakhs are there in three crores?

Q3. How many thousand are there in five lakhs?

Q4. How many ten lakhs are there in eleven crores?

Q5. How many ten thousands are there in fifty lakhs?

Q6. Make a paper flower bookmark.

Note: Keep yourself clean. Stay home, stay safe.